

Name _____




Problems

B

< 5

Even numbers $\{0, 2, 4, 6, 8, 10, \dots\}$



Draw and label a dot for 2.


Draw and label a dot for 3.

Draw and label a dot for 7.

Draw and label a dot for 10.

Find the number 83 and circle it.

+ 2



Write these numbers on the Minicomputer.

						=	6
							<hr/>

						=	34
							<hr/>

						=	96
							<hr/>

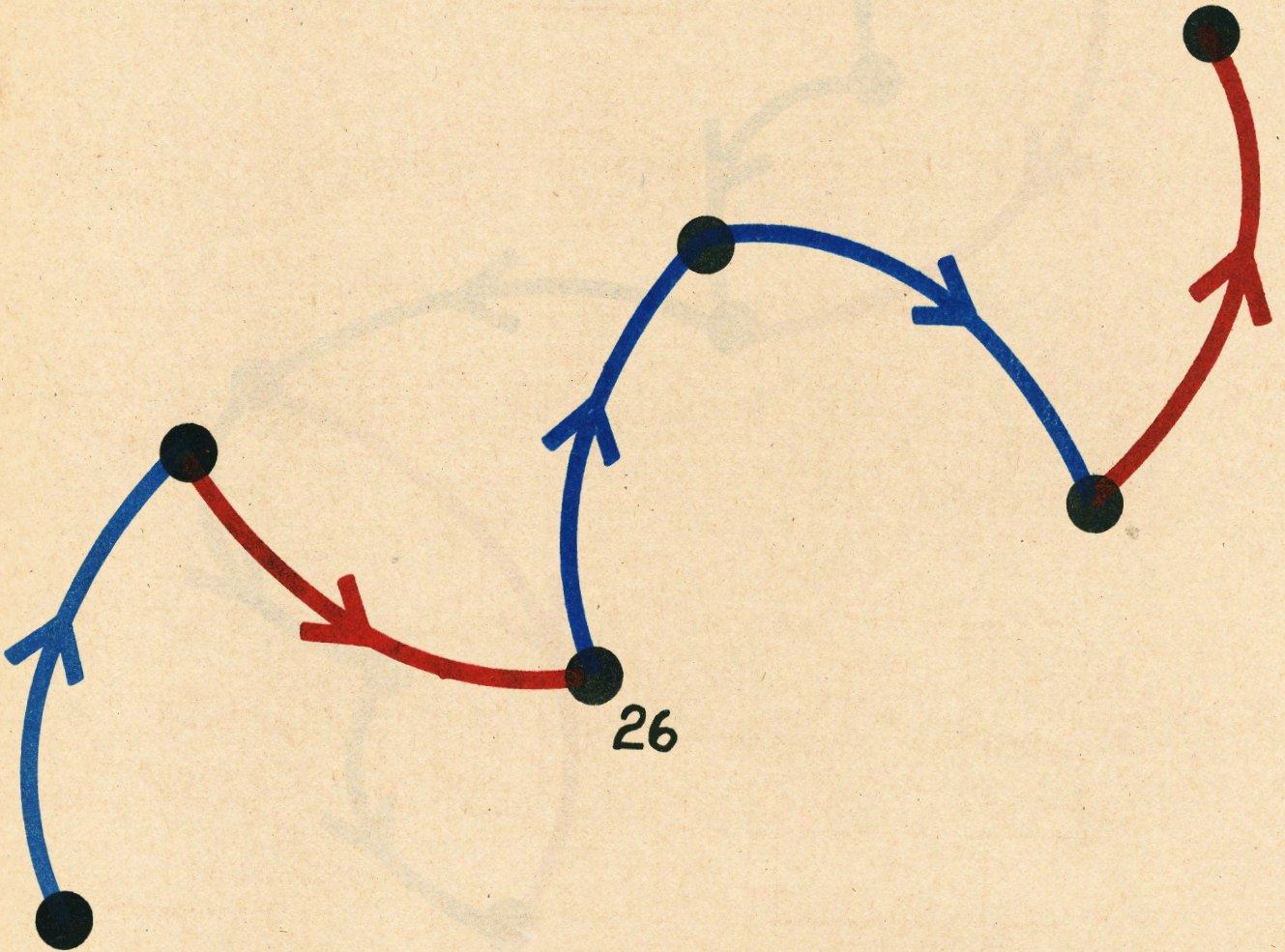
						=	271
							<hr/>

						=	805
							<hr/>


Label the dots.

+10

+1



Label the dots.




What could the red arrows be for? _____

Label the dots.

+1

2x



Complete

$$\begin{array}{r} 12 \\ + 25 \\ \hline \end{array}$$

$$\begin{array}{r} 27 \\ + 34 \\ \hline \end{array}$$

$$\begin{array}{r} 85 \\ - 31 \\ \hline \end{array}$$

$$2 \times 6 = \underline{\quad}$$

$$\frac{1}{2} \times 6 = \underline{\quad}$$

$$2 \times 37 = \underline{\quad}$$

$$\frac{1}{2} \times 48 = \underline{\quad}$$

What number is written on the Minicomputer ?

