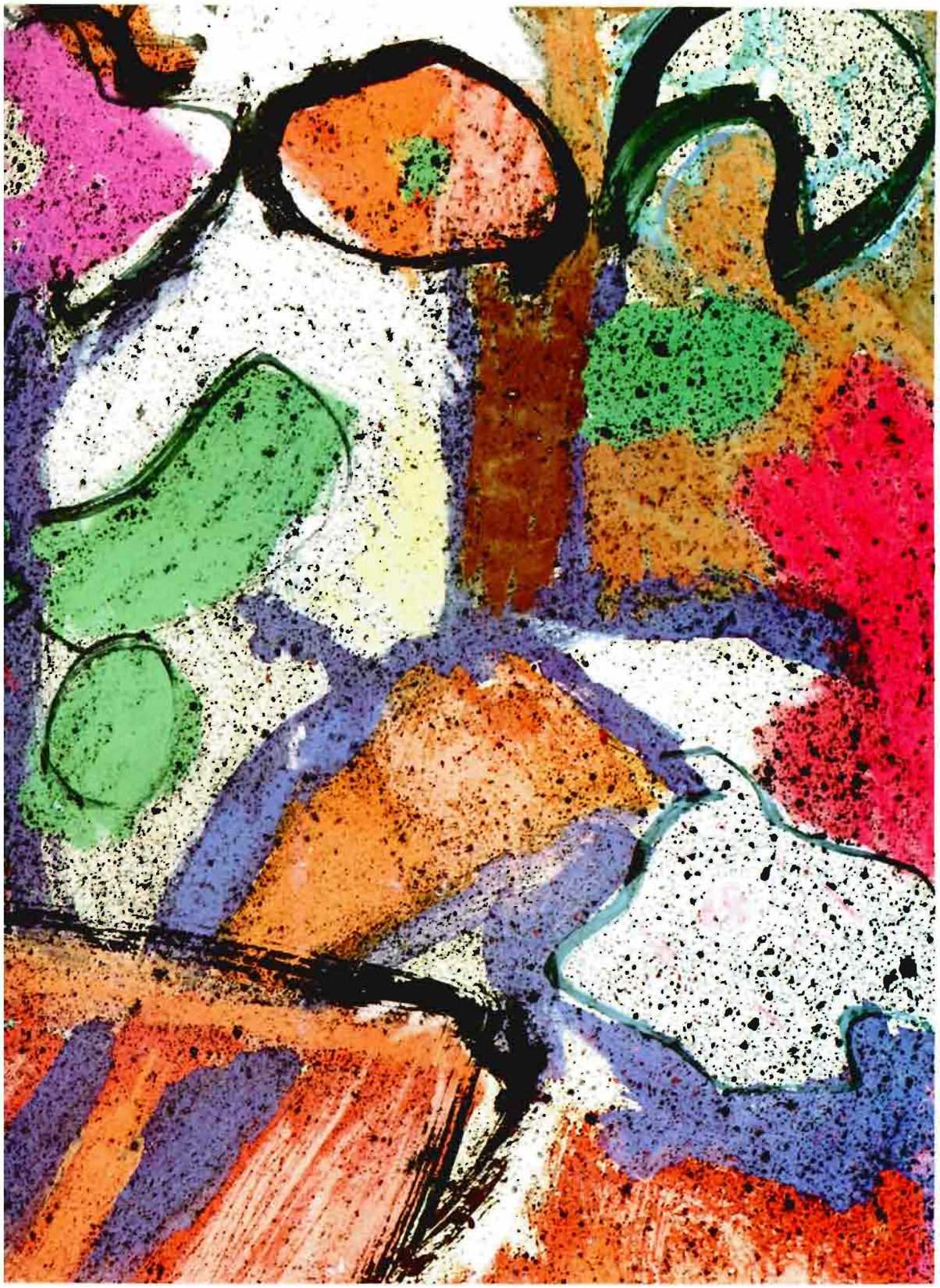

CDA math

ROBERT W. WIRTZ

patterns & problems

(Jumping around in mathematics)

a

ZERO cero CERO zero zero zero

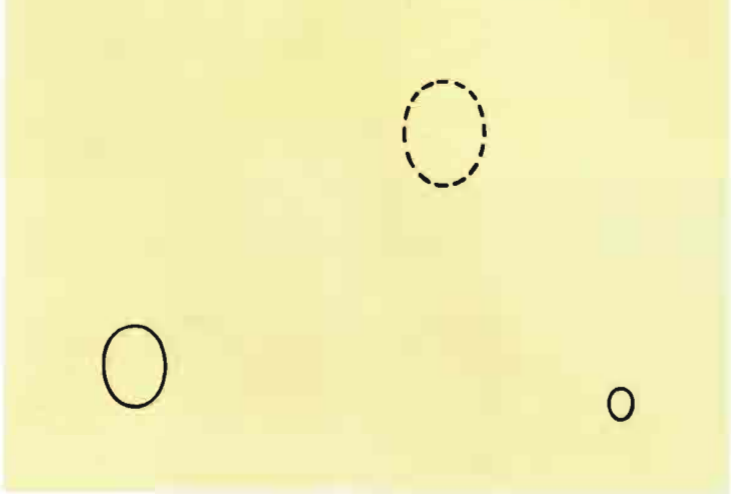

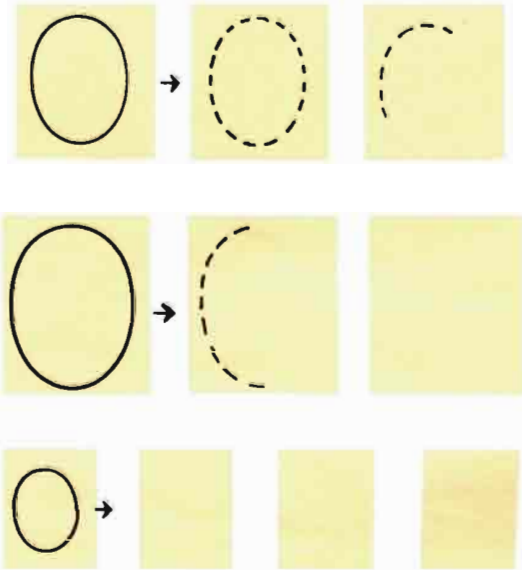

Please fill in this space with zeros.

Favor de llenar este espacio con ceros.

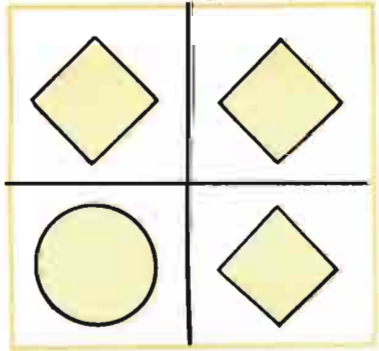

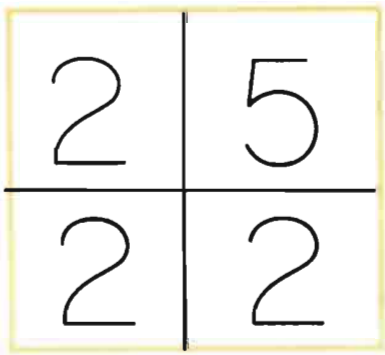

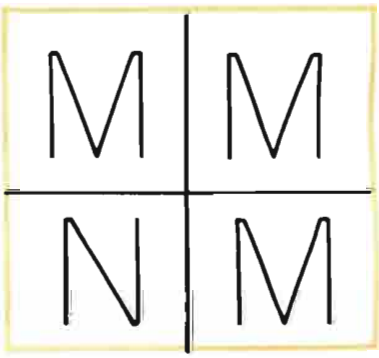

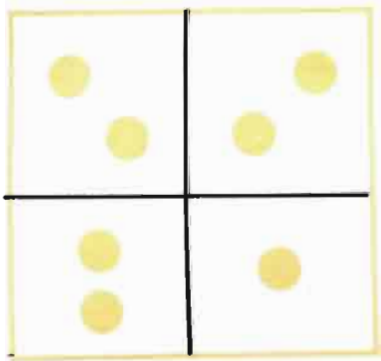

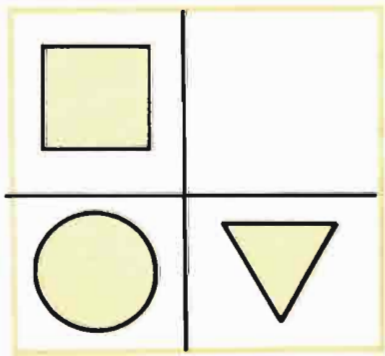

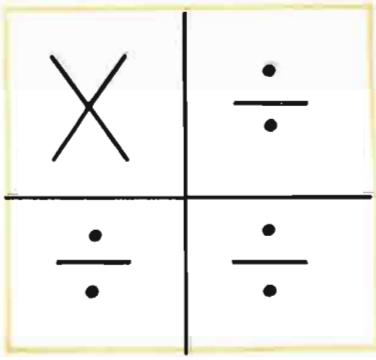

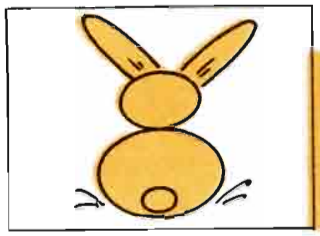

Which one isn't like the others?

¿Cuál no es igual que los otros?

ONE uno 1 UNO I ONE uno one one

1

1

0 →

5 →

6 →

Please circle the number of things in each picture.

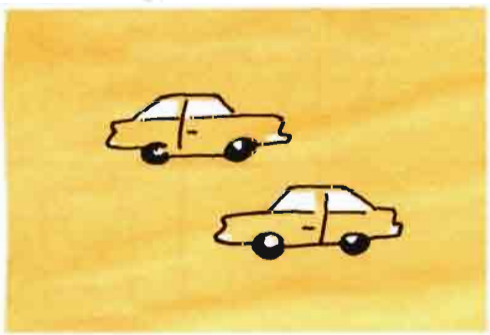

Favor de poner un círculo en el número de cosas en cada dibujo.

1
2
3
4

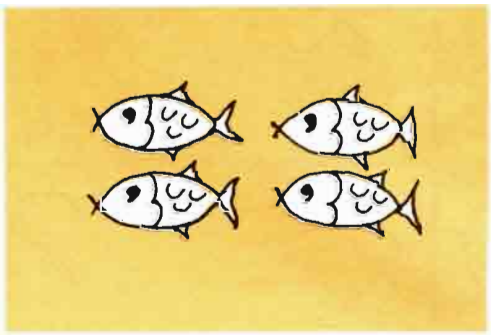

2
3
4
5

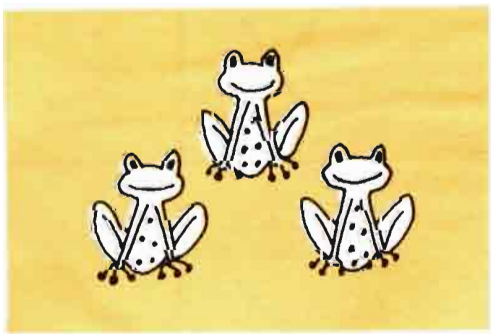

3
4
5
6

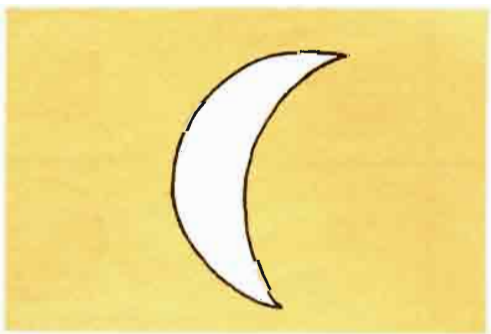

0
1
2
3

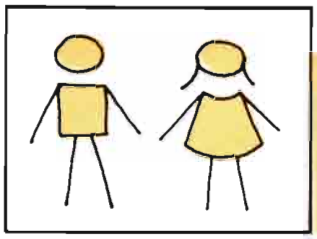

TWO dos 2 II dos TWO two two

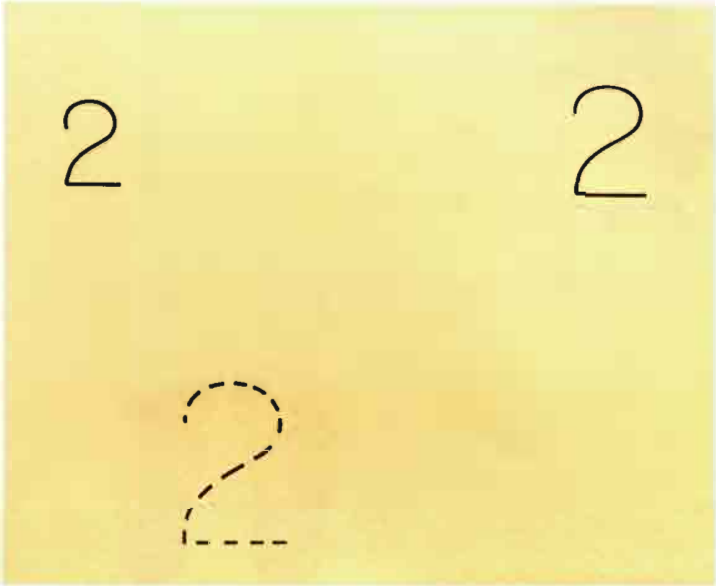

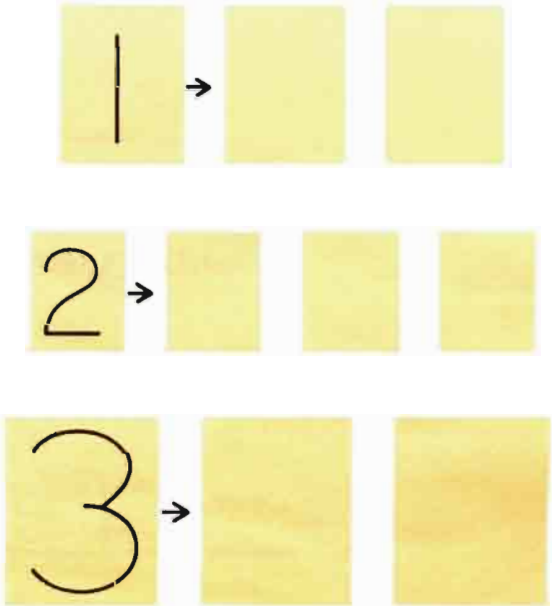

Which one isn't like the others?

¿Cuál no es igual que los otros?

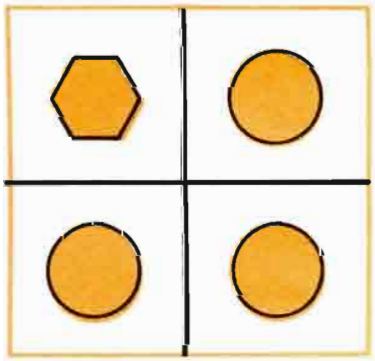

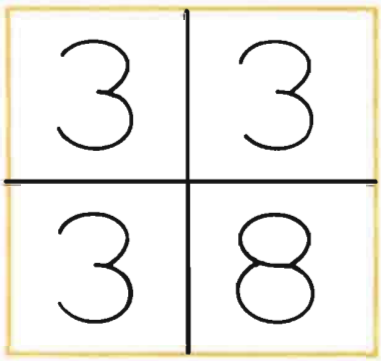

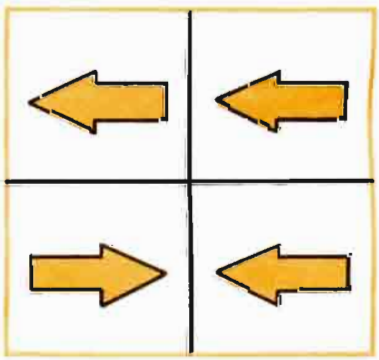

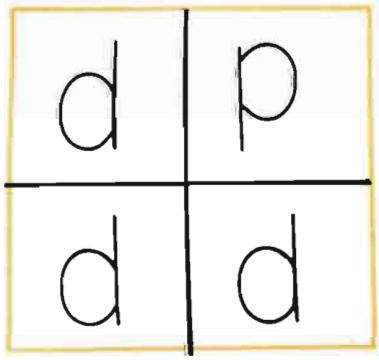

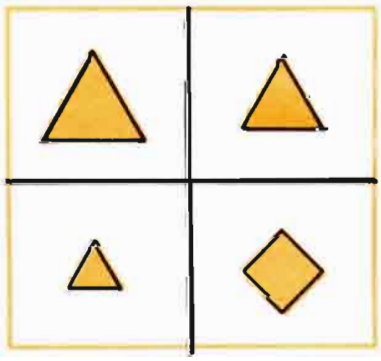

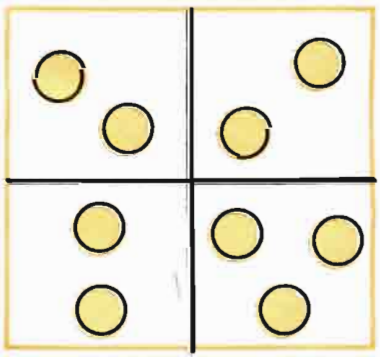

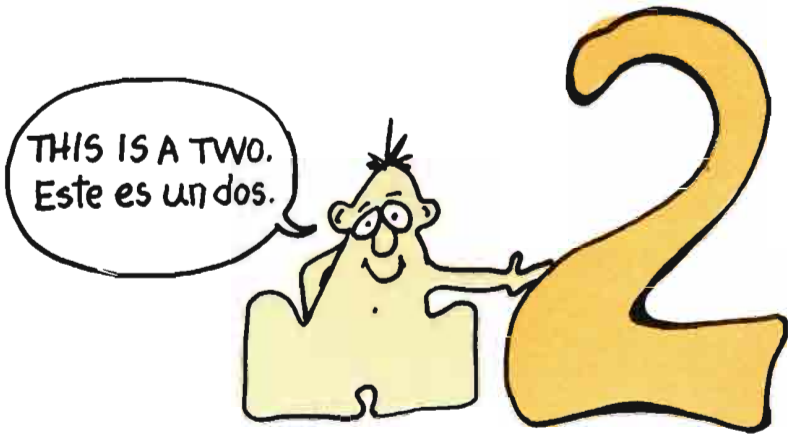

WHAT COMES TWO AT A TIME ?

¿ Qué vienen dos al mismo tiempo?

2 feet 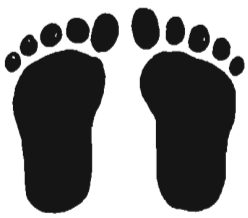

2 eyes 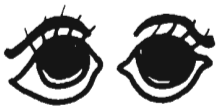

2 _____

2 _____

2 _____

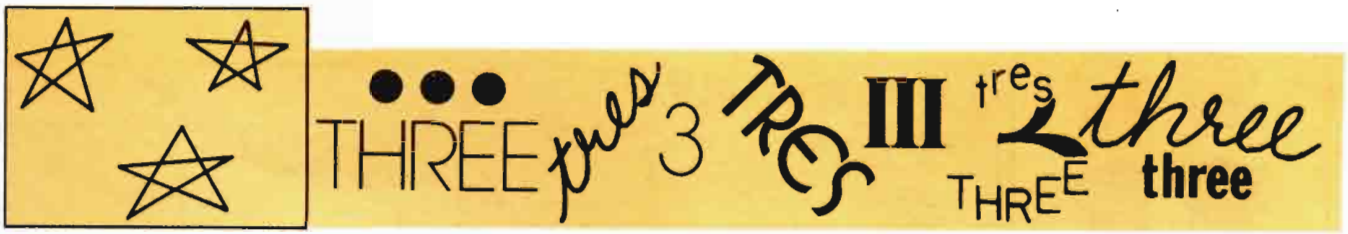

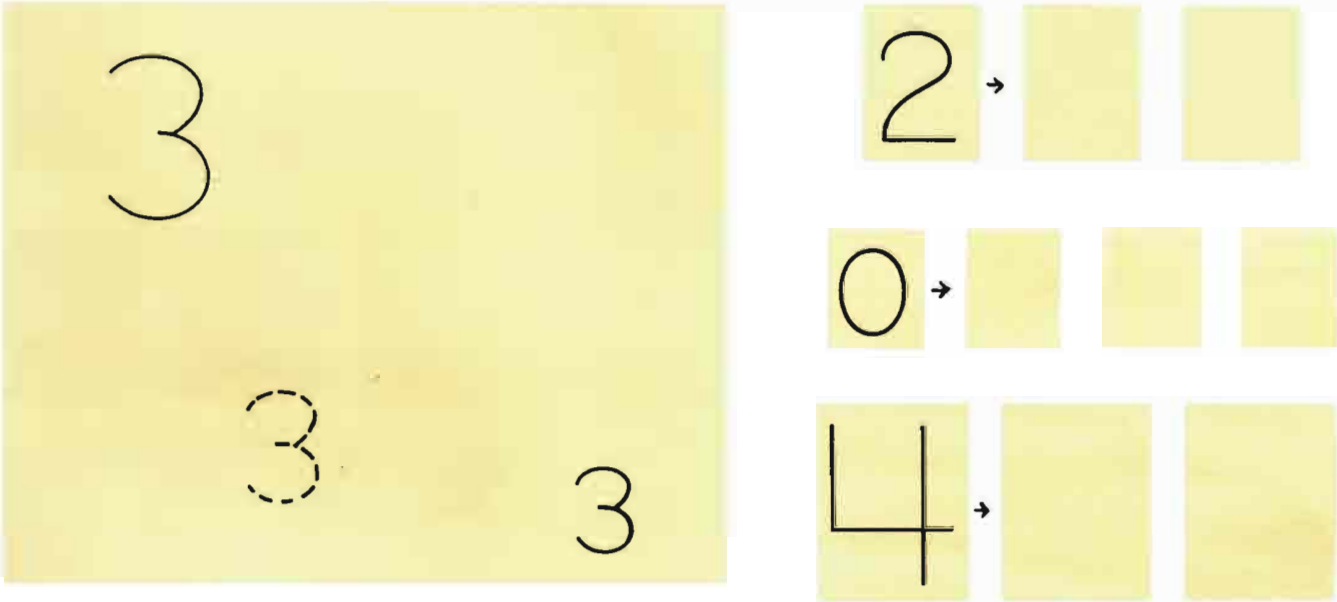

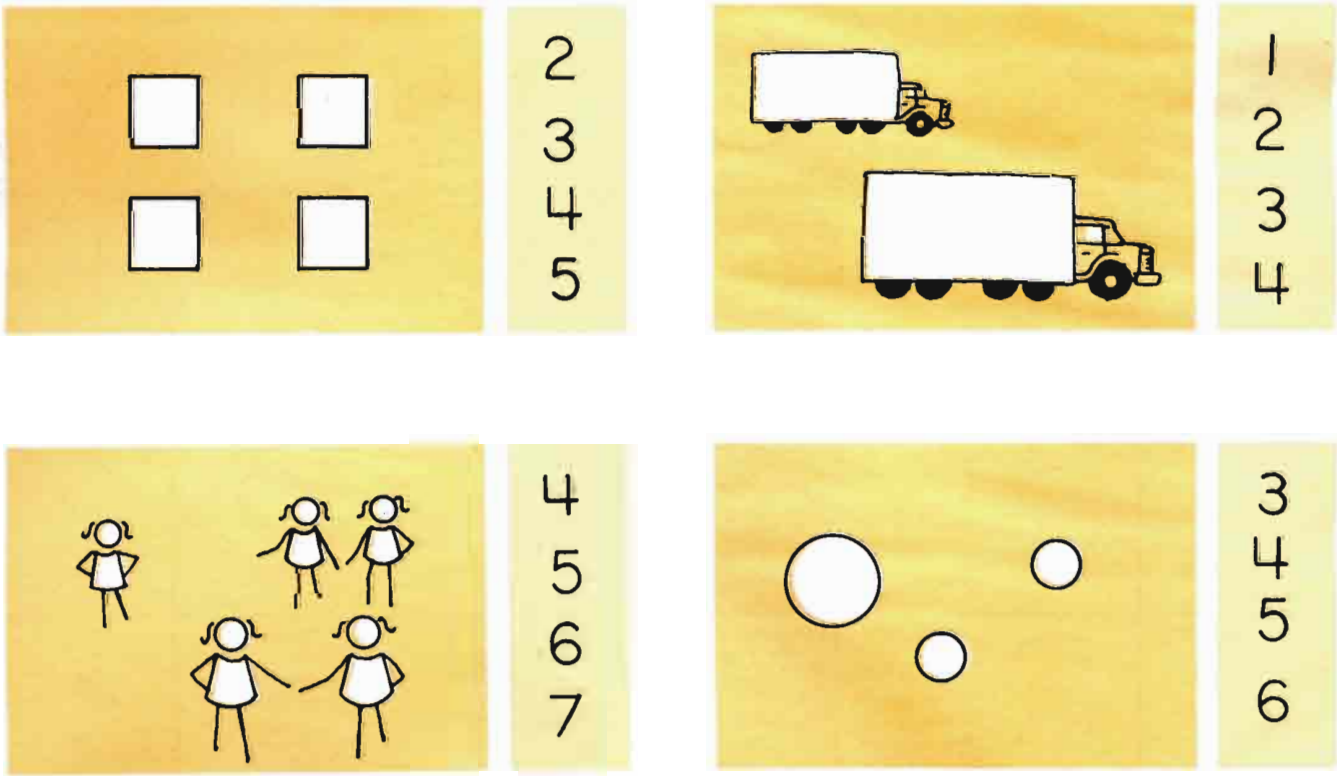

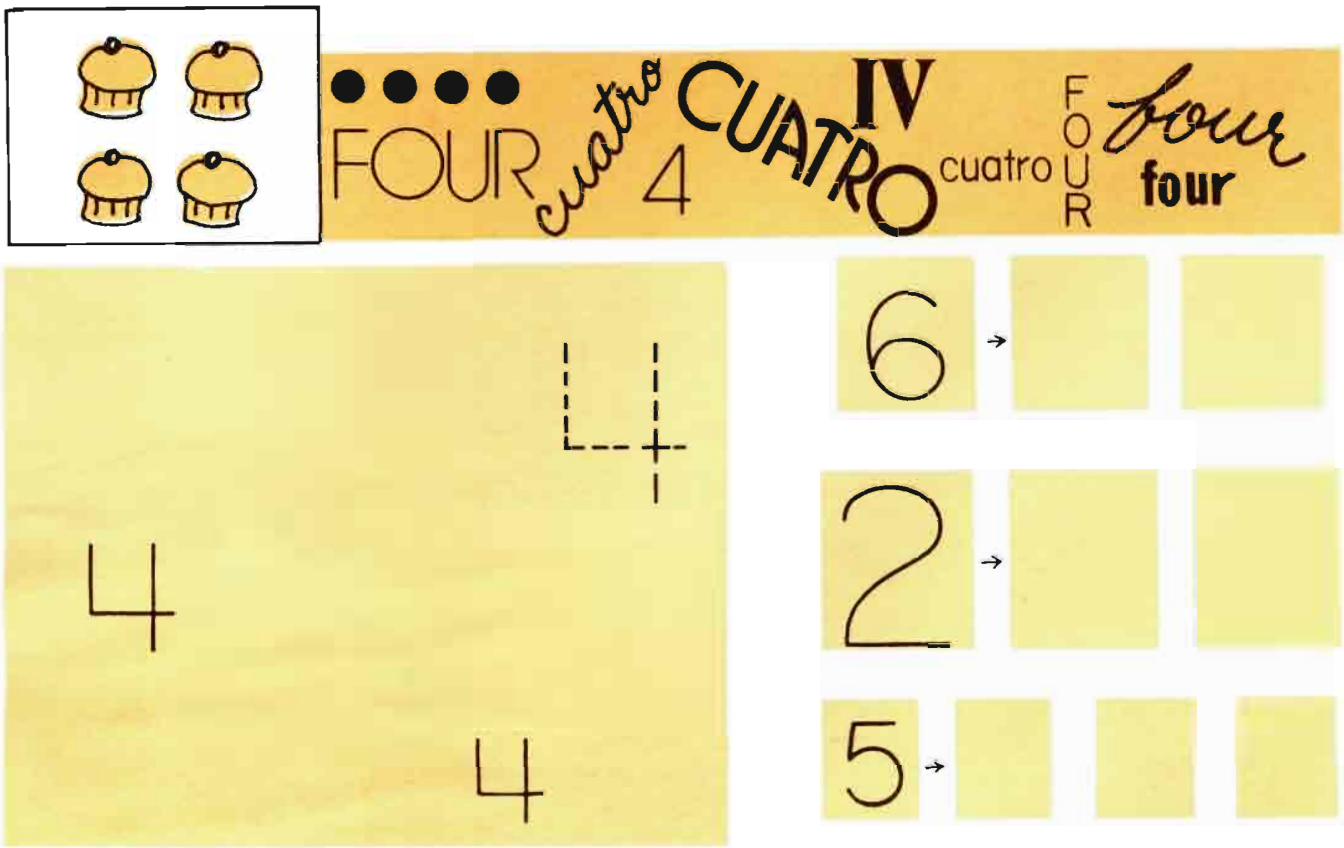

Please circle the number of things in each picture.

Favor de poner un círculo en el número de cosas en cada dibujo.

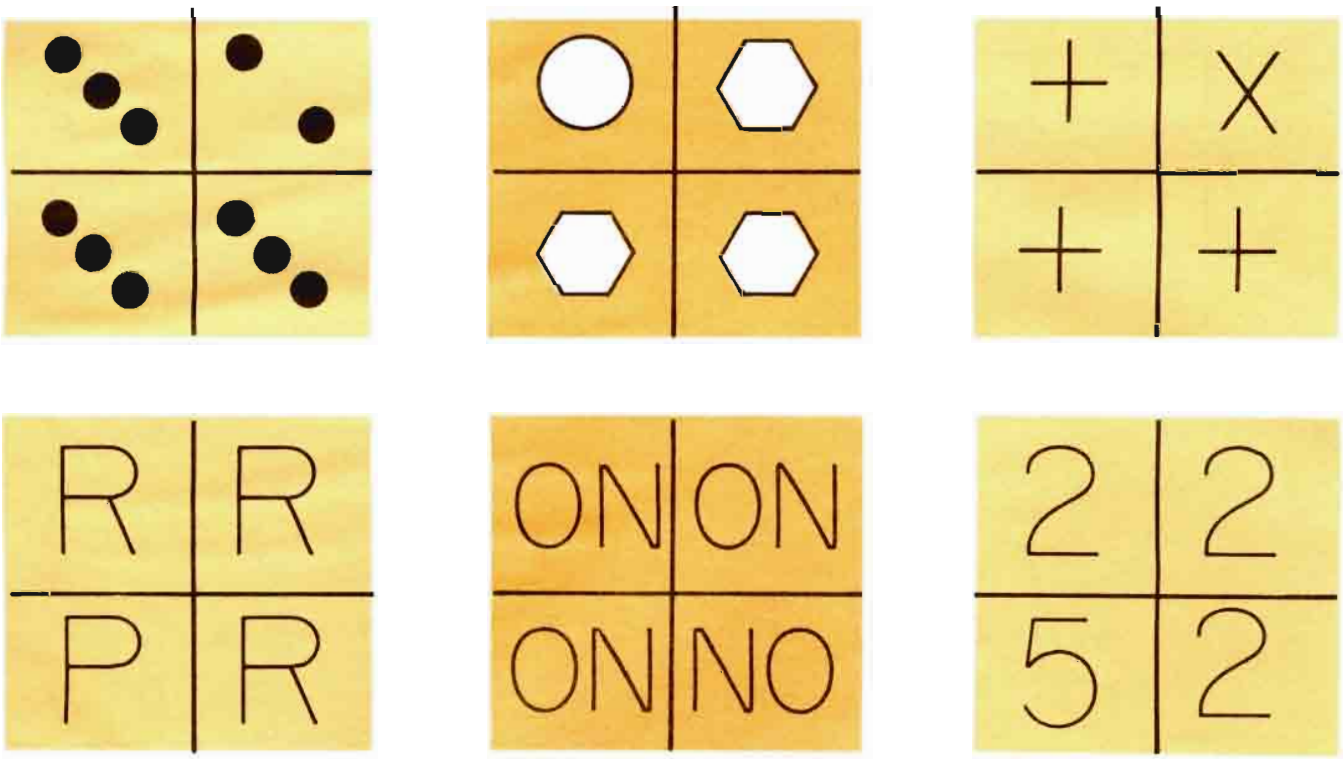

Which one isn't like the others?

¿Cuál no es igual que los otros?

MAKE SOMETHING FROM A NUMBER

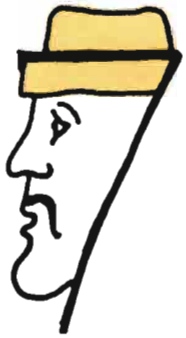

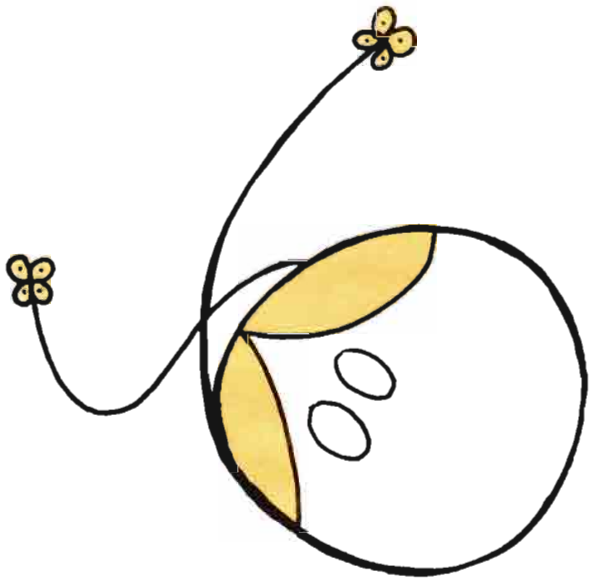

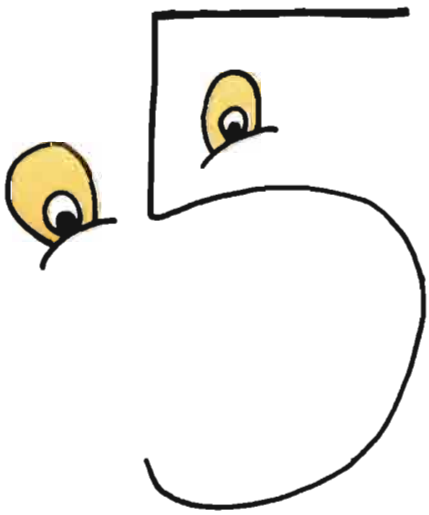

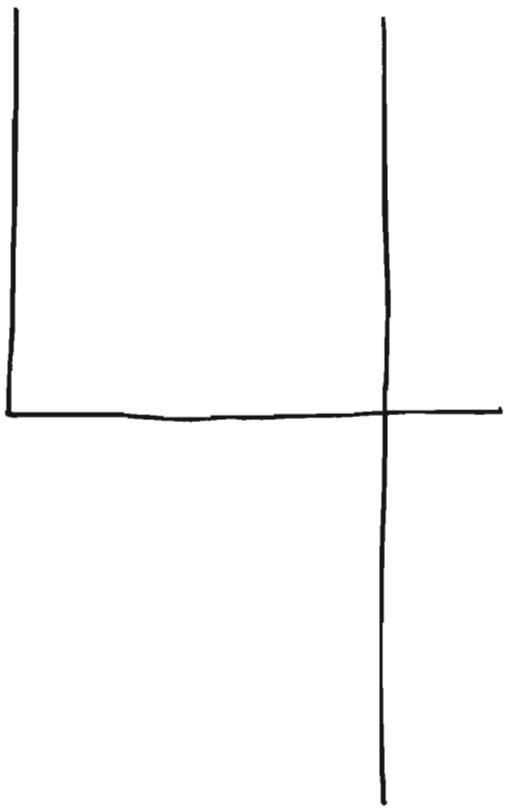

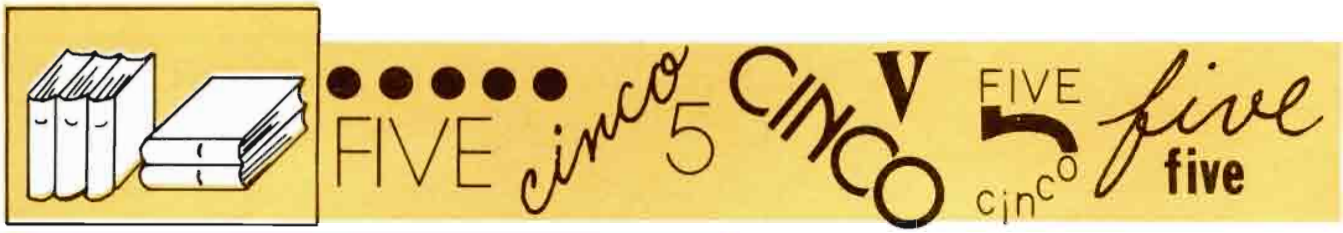

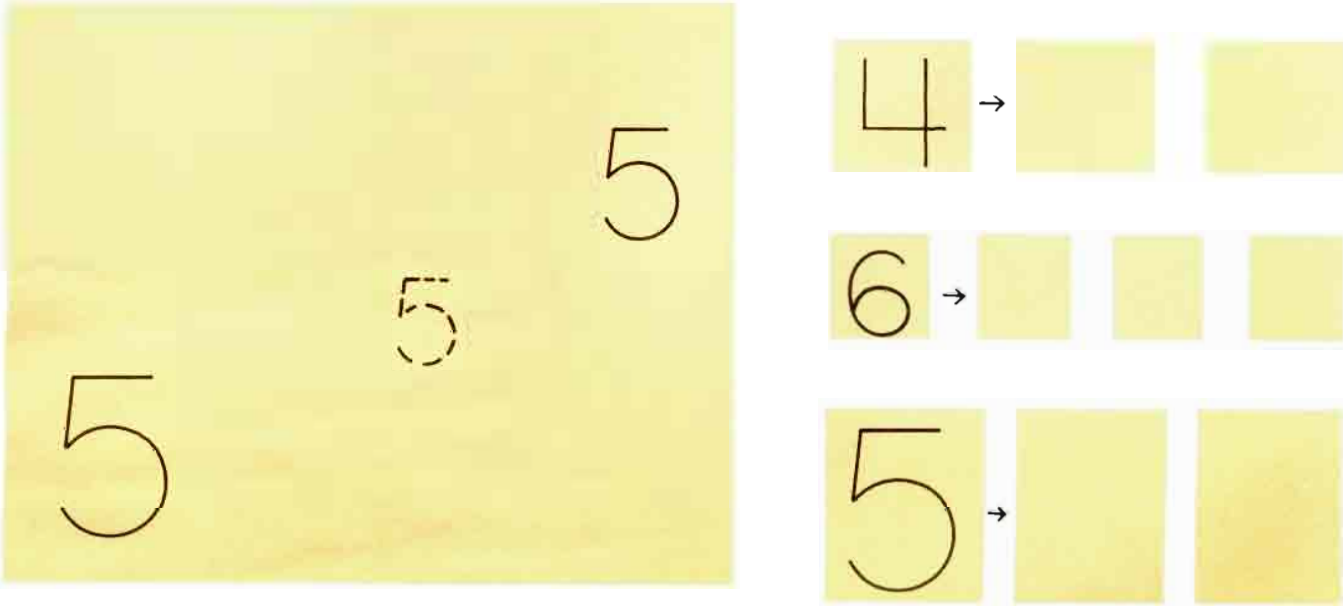

Haga algo de un número

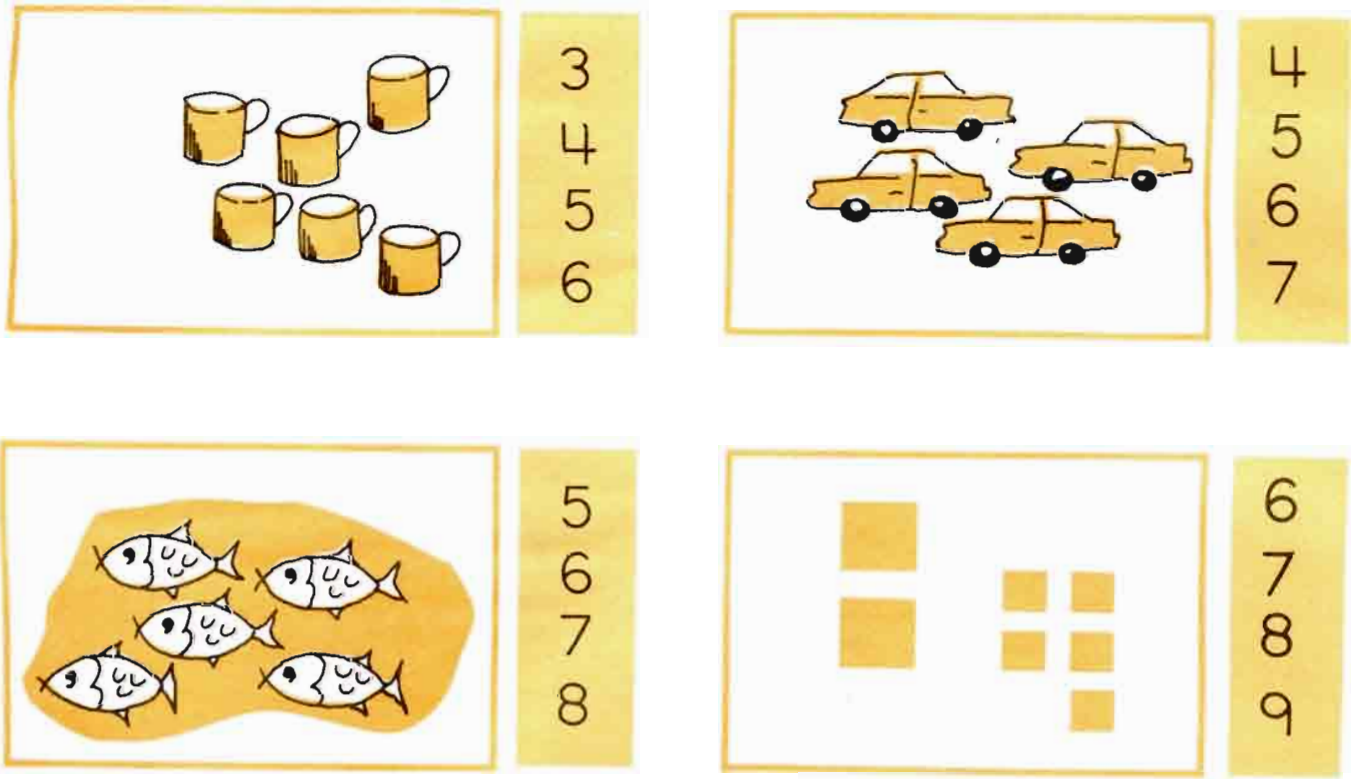

Please circle the number of things in each picture.

Favor de poner un círculo en el número de cosas en cada dibujo.

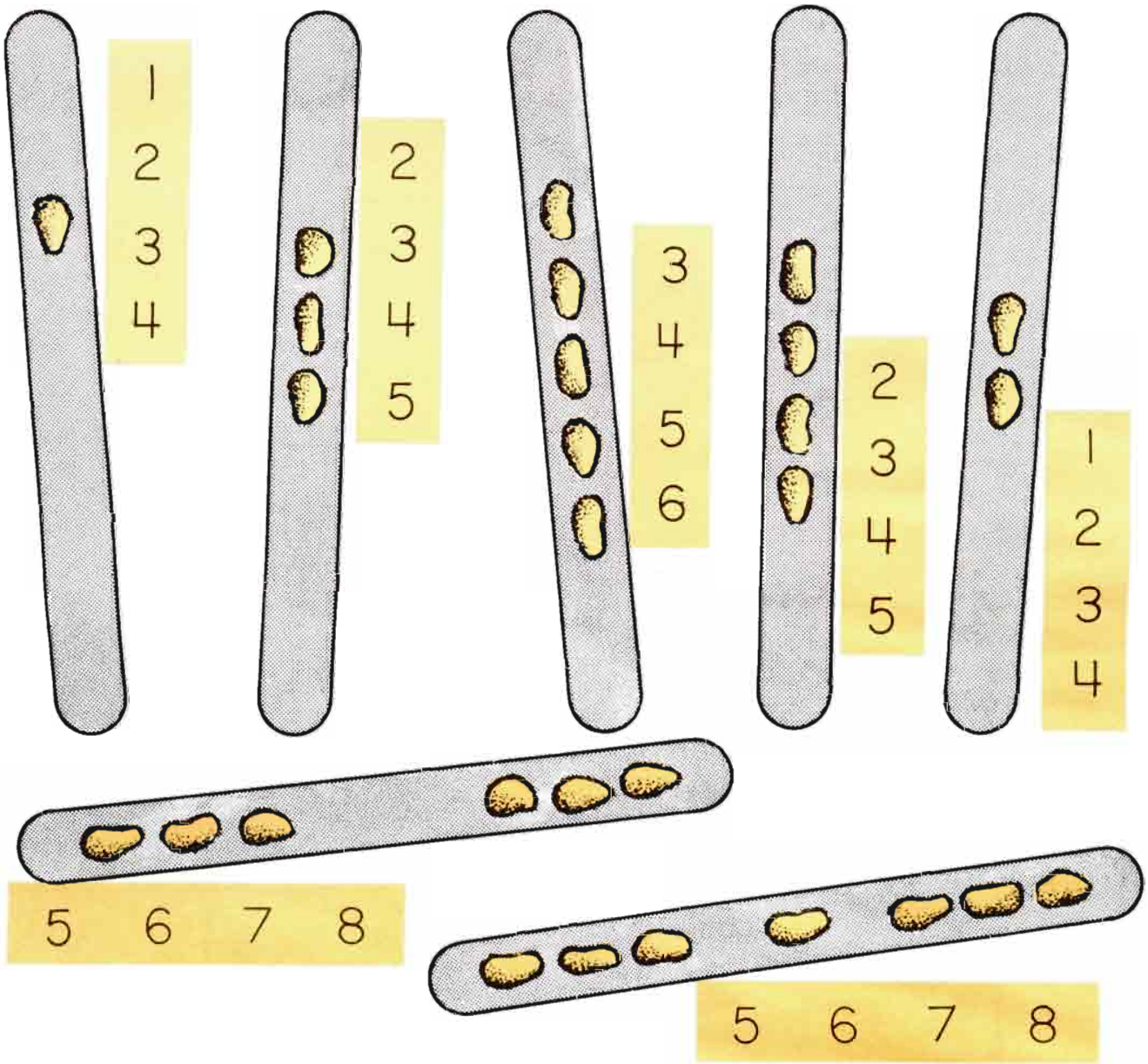

How many beans on each stick?

¿Cuántos frijoles hay en cada palo?

Which one isn't like the others?

¿Cuál no es igual que los otros?

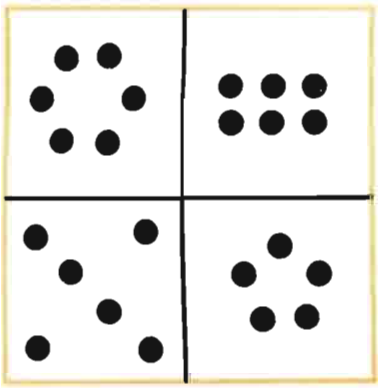

nut	cut
run	but

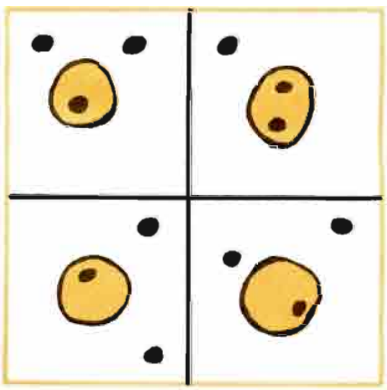

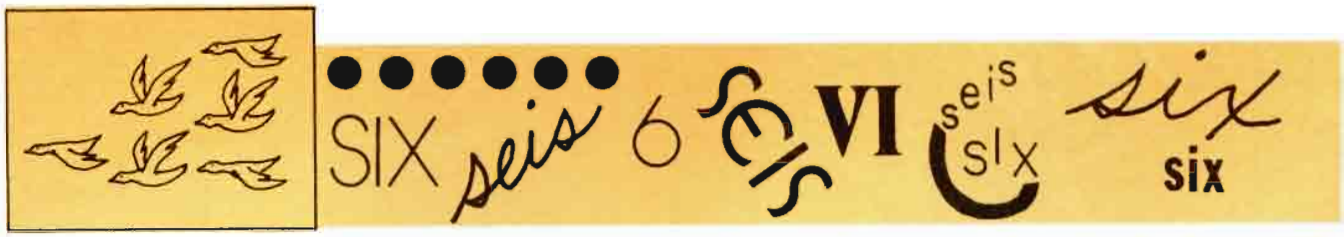

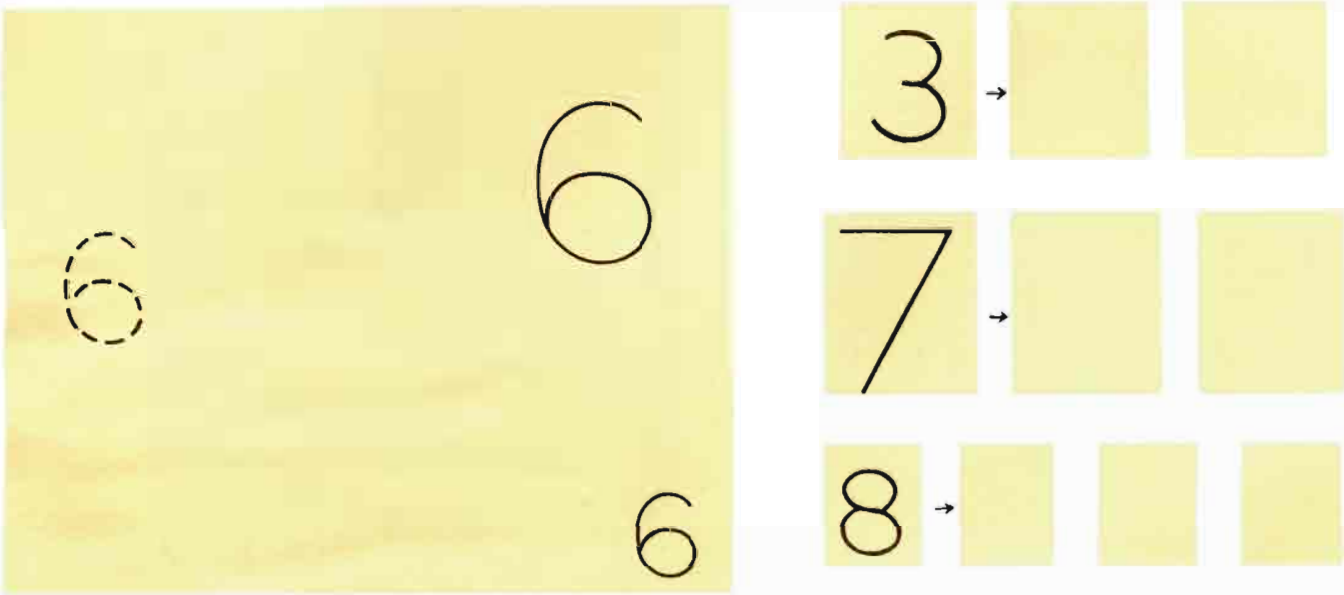

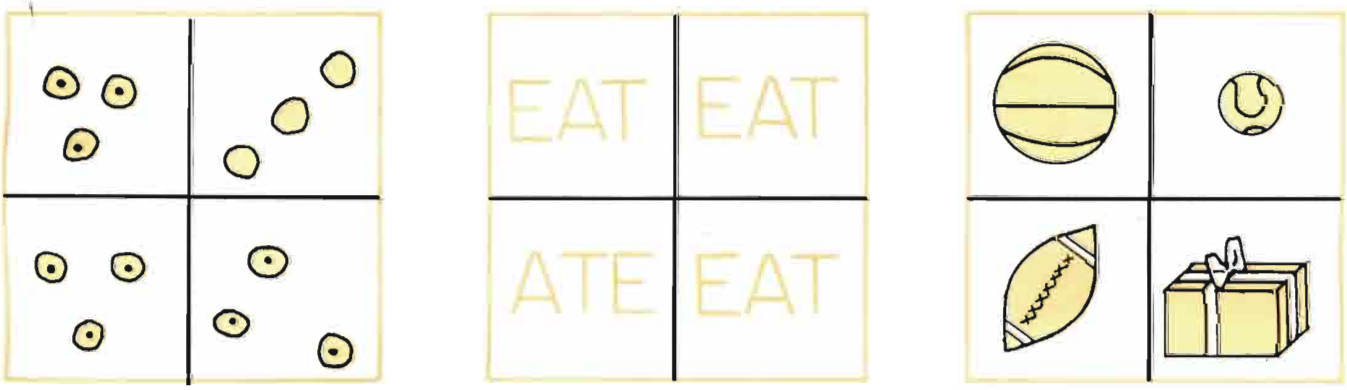

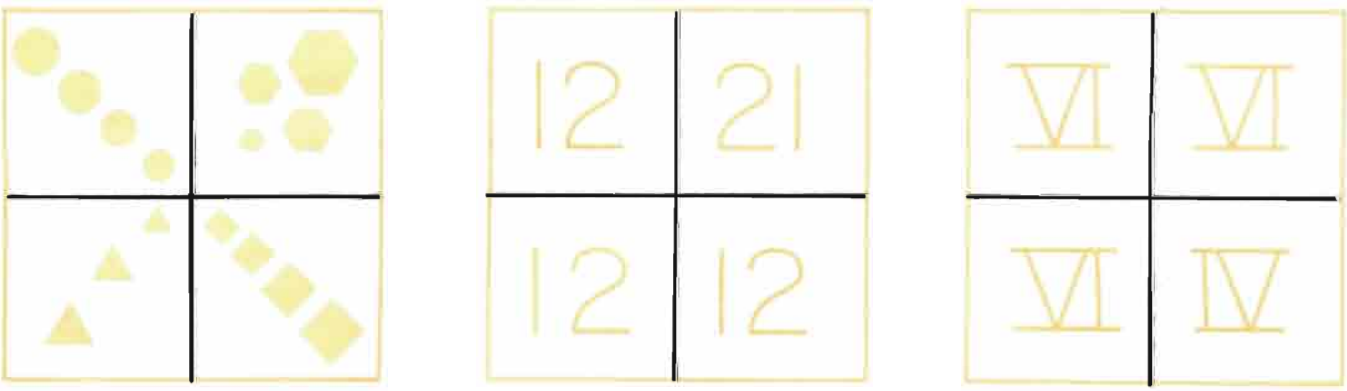

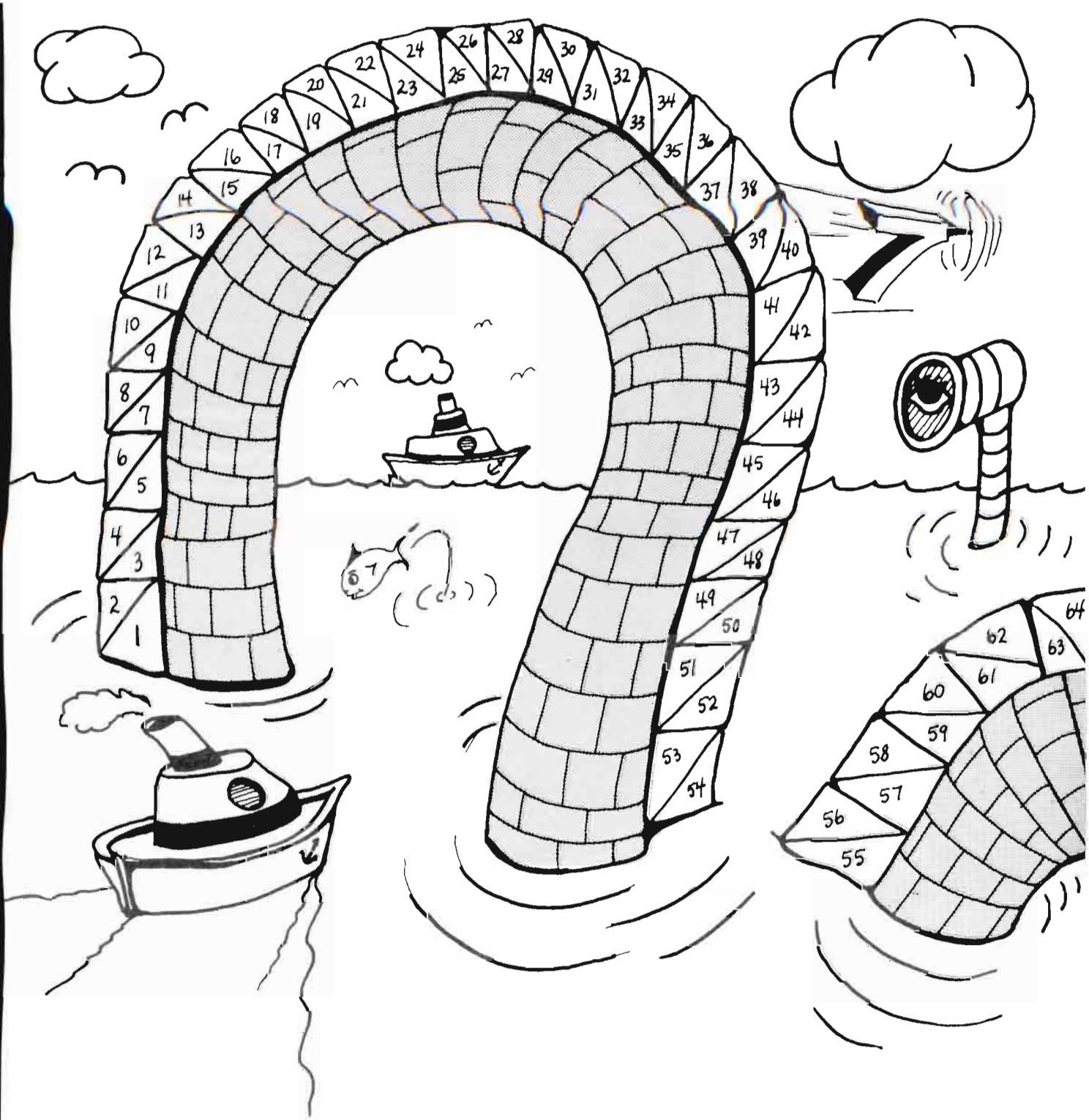

Which one isn't like the others?

¿Cuál no es igual que los otros?

Cover Art
The Kindergarten class of Pat Spencer at La Mesa School

Art Staff
TOM GUNDELFINGER
A. BAKIRAHO

Editor and General Manager
ROBERT BECK

Art and Production Manager
LIESELOTTE ESSER

© 1974, CURRICULUM DEVELOPMENT ASSOCIATES, INC.

787 Foam Street
Monterey, CA 93940

Suite 414, 1211 Conn. Ave., NW
Washington, DC 20036

BCDE-B-321098

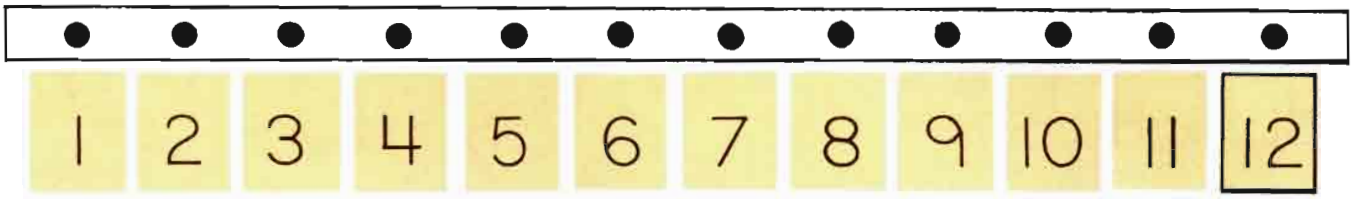

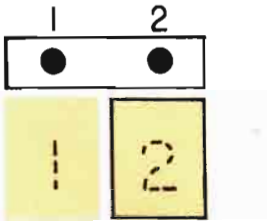

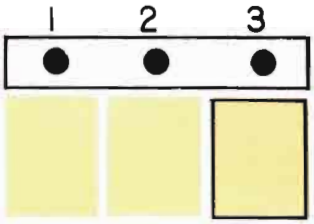

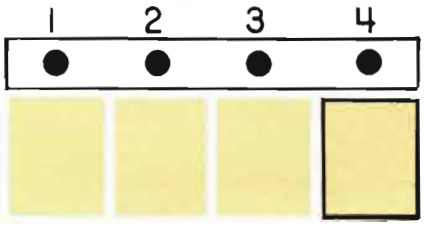

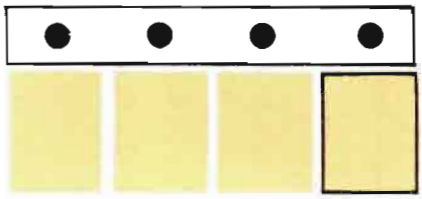

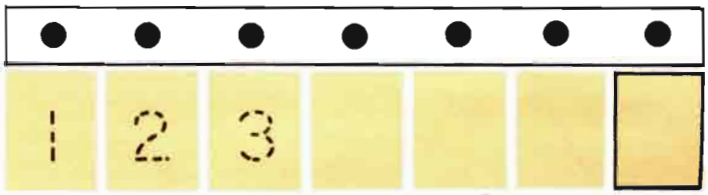

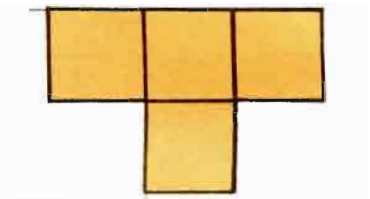

3 4 5 6

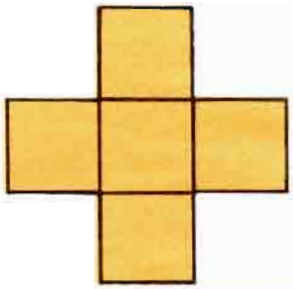

3 4 5 6

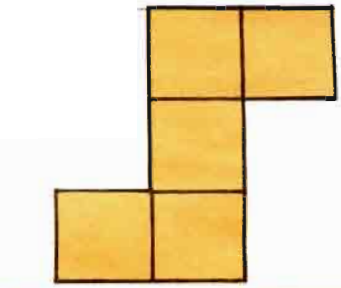

3 4 5 6

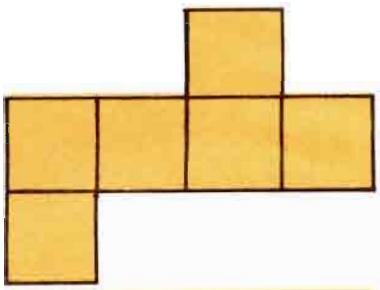

4 5 6 7

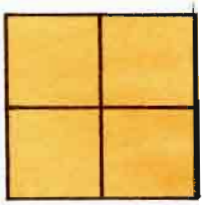

4 5 6 7

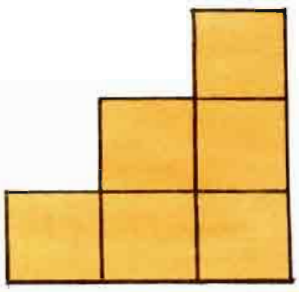

4 5 6 7

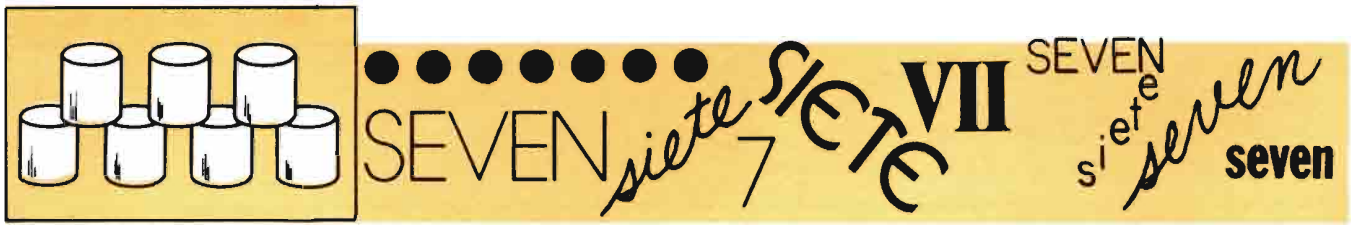

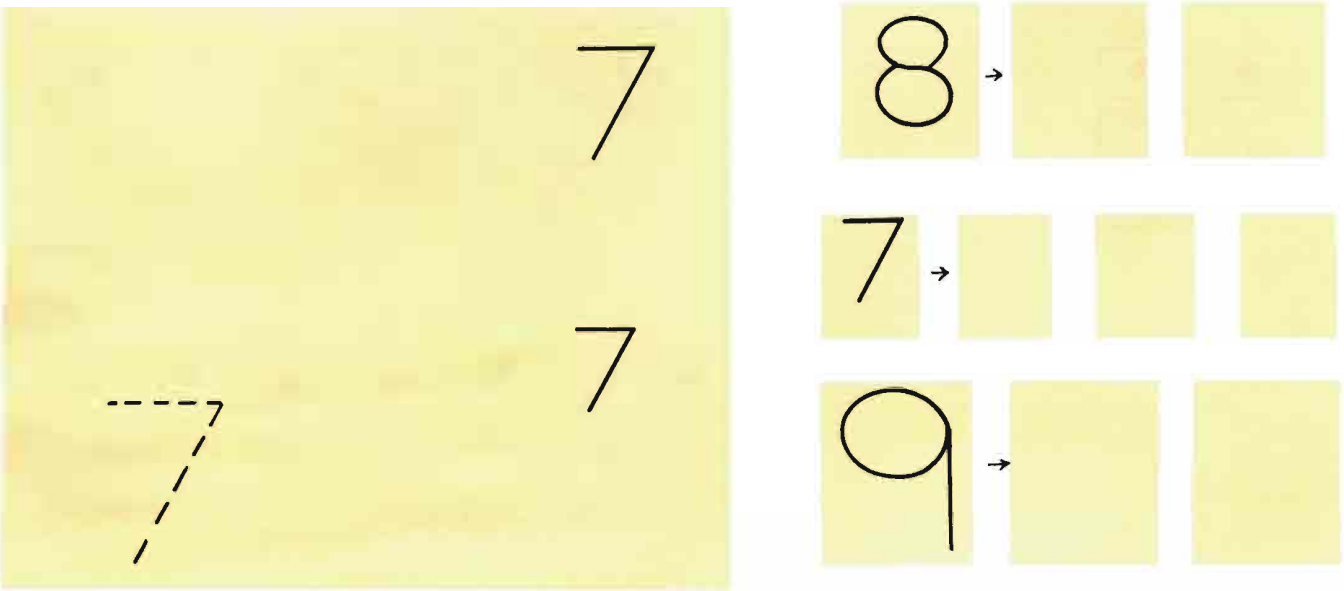

Please circle the number of things in each picture.

Favor de poner un círculo en el número de cosas en cada dibujo.

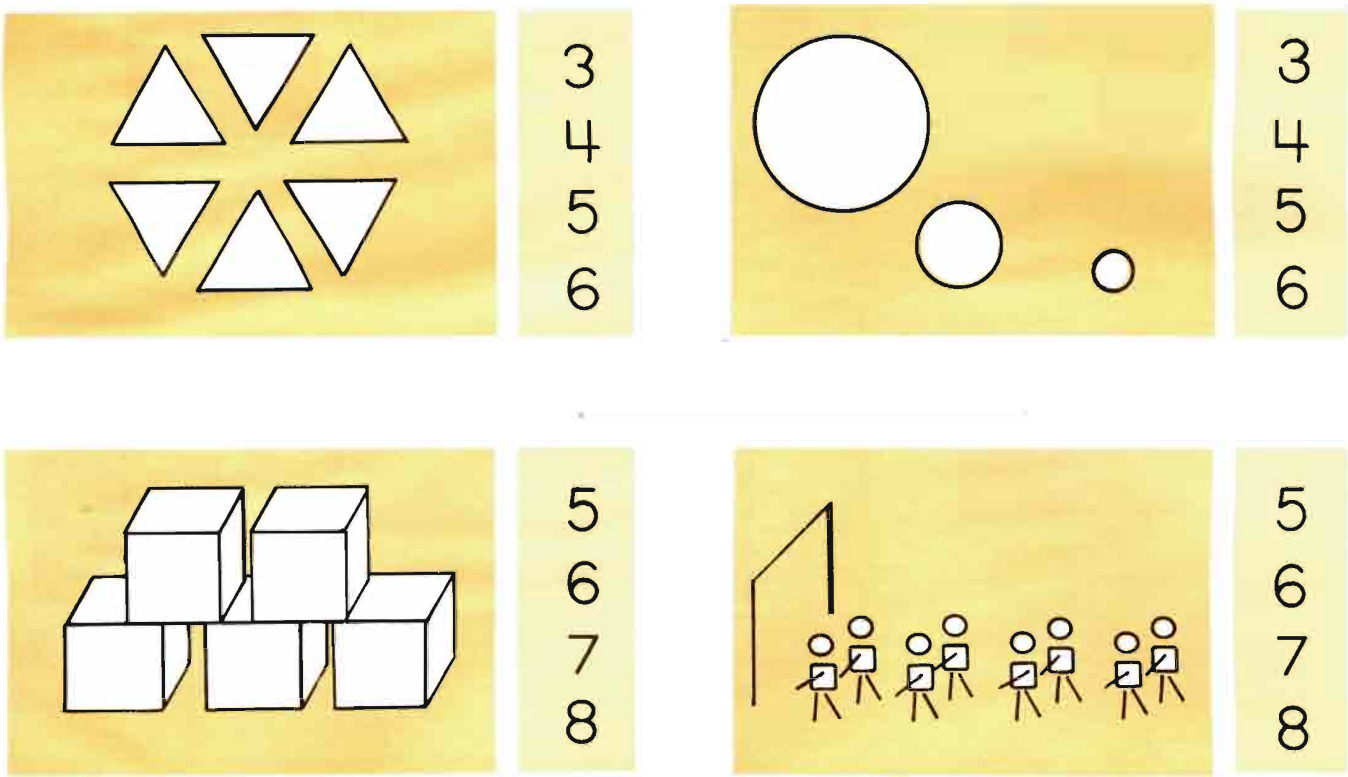

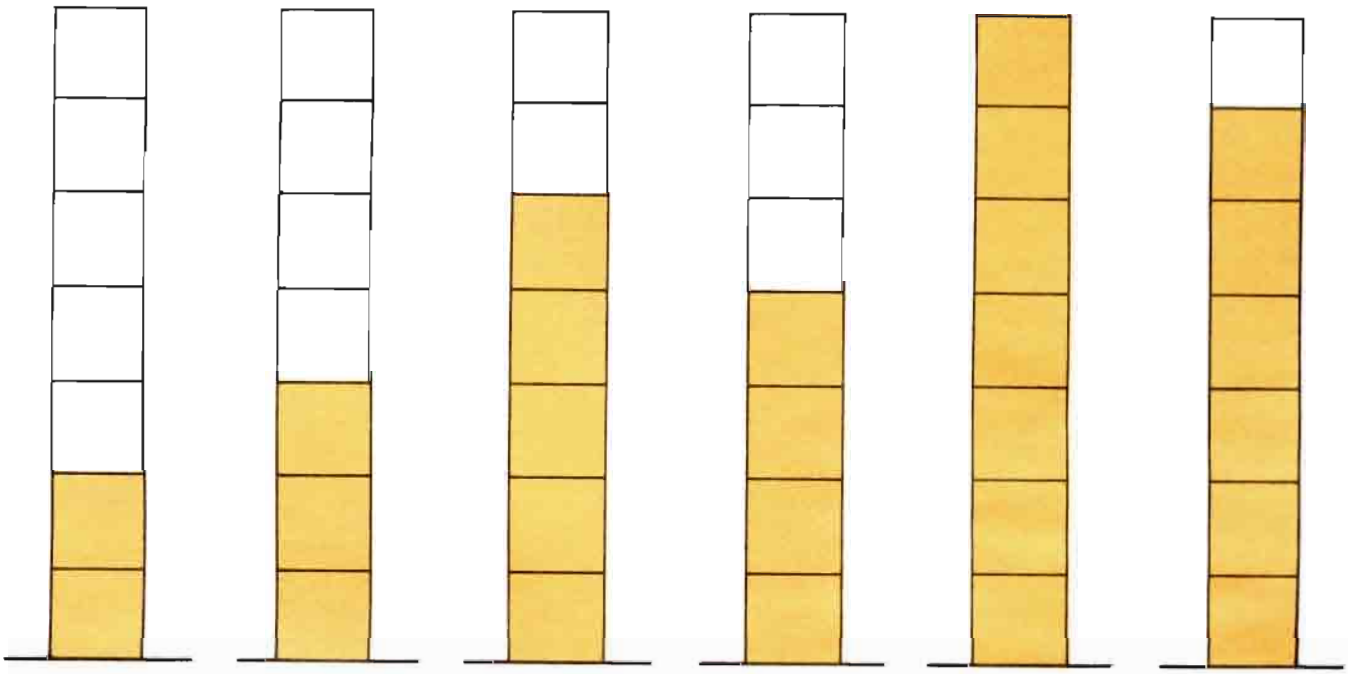

How many blocks are colored?

Cuántos bloques están pintados de color?

1 2 3 | 2 3 4 | 3 4 5 | 4 5 6 | 5 6 7 | 6 7 8

Please color the number of blocks given.

Favor de pintar de color el número de bloques dados.

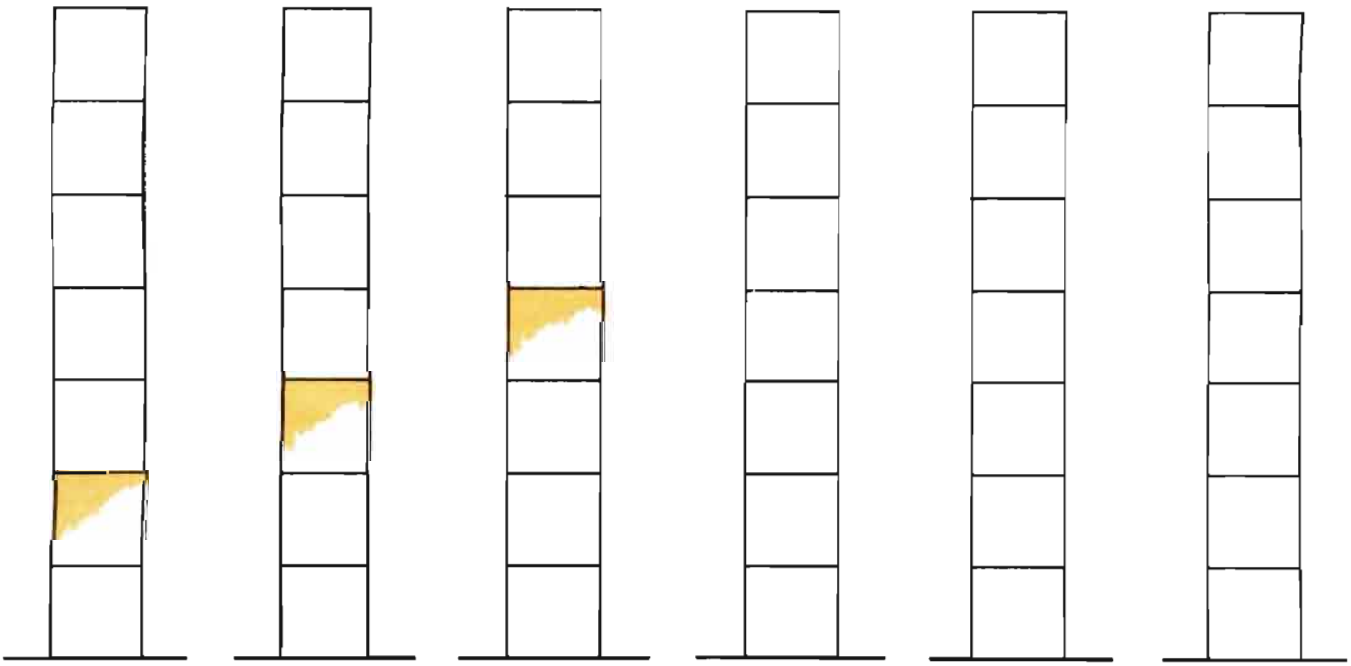

2 | 3 | 4 | 5 | 6 | 7

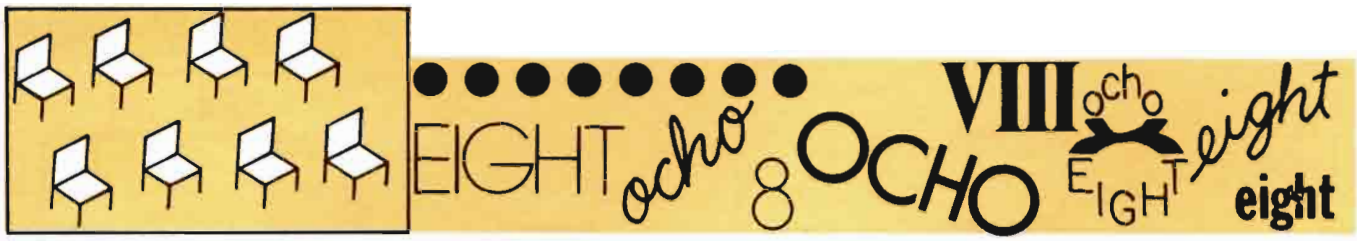

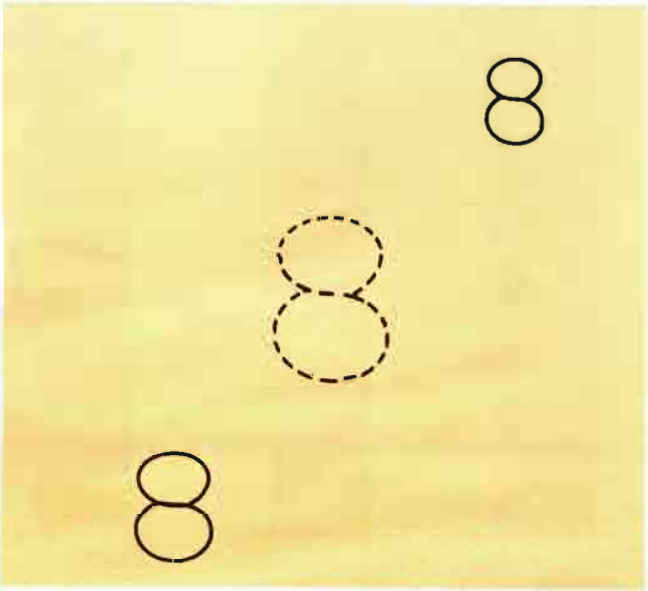

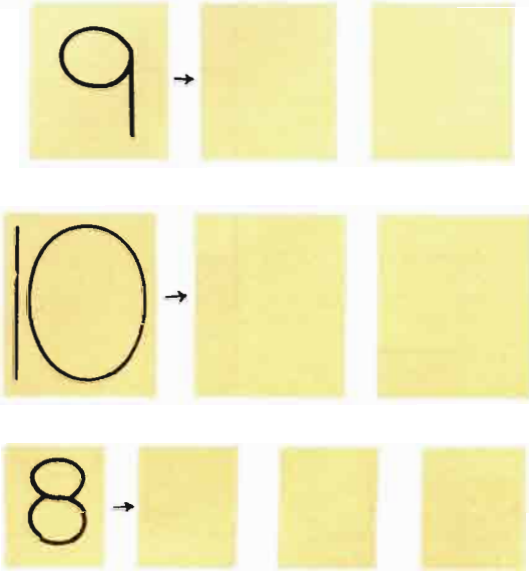

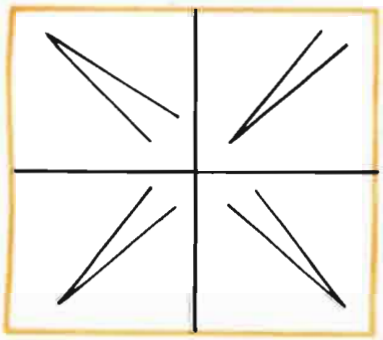

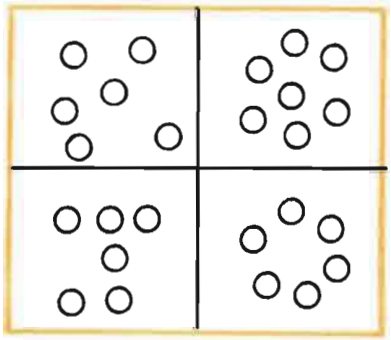

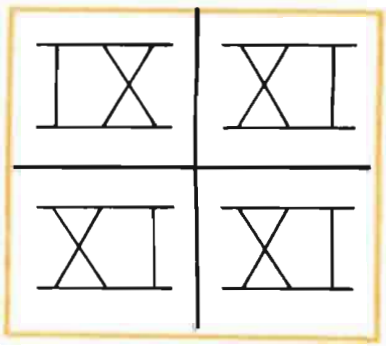

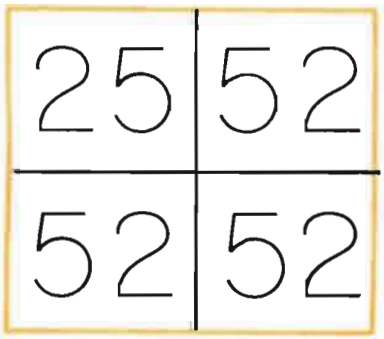

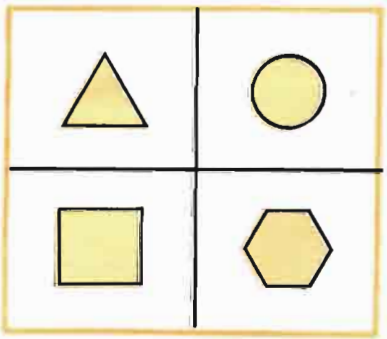

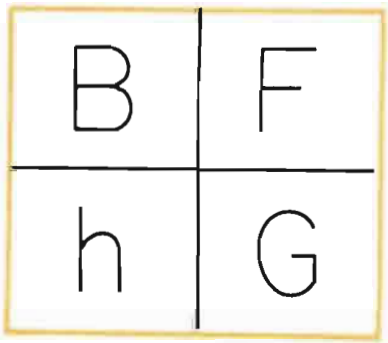

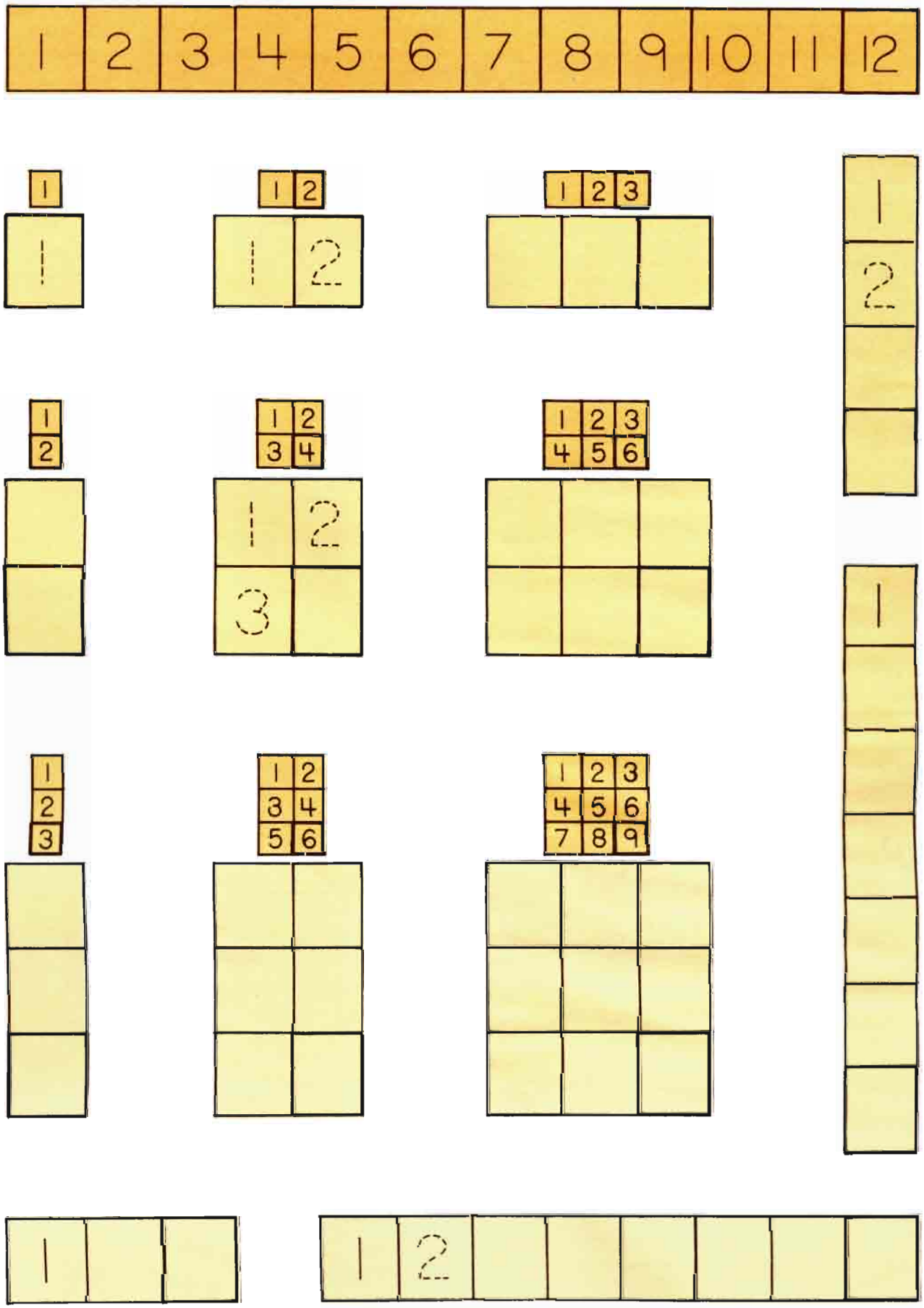

Which one isn't like the others?

¿Cuál no es igual que los otros?

1 2 3 4 5 6 7 8 9 10 11 12
1
1
1 2
1 2
1 2 3
1 2
3
1 2 3
4 5 6
1
2
1 2
3 4
1 2 3
4 5 6
7 8 9
1
2
1
1 2

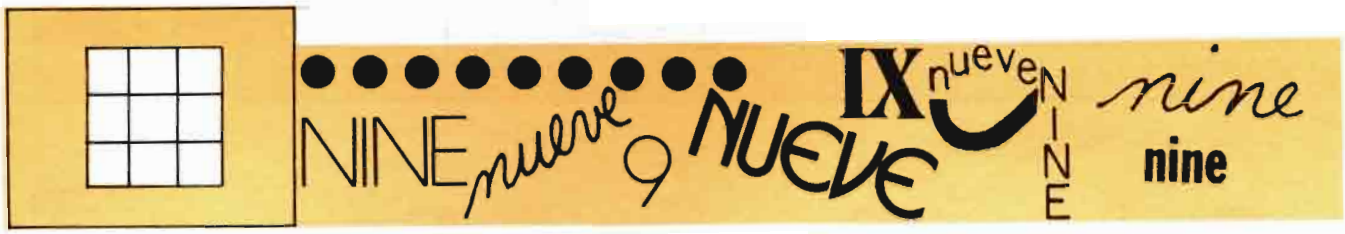

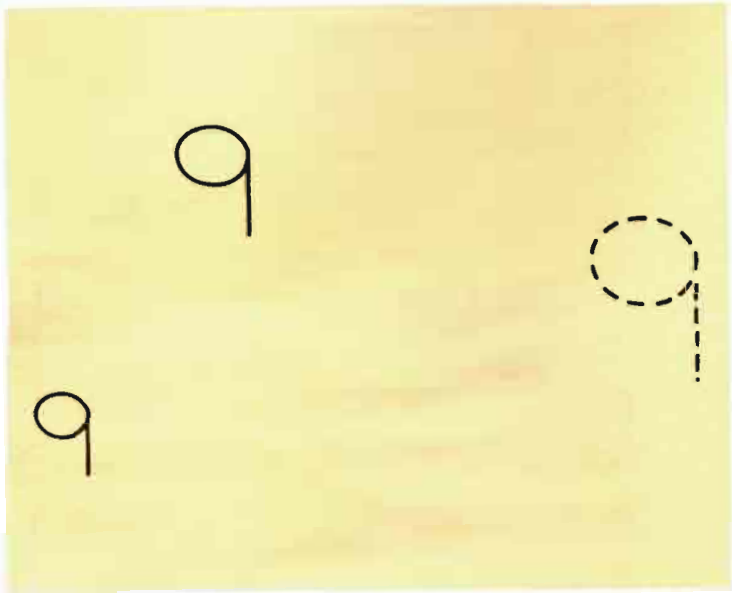

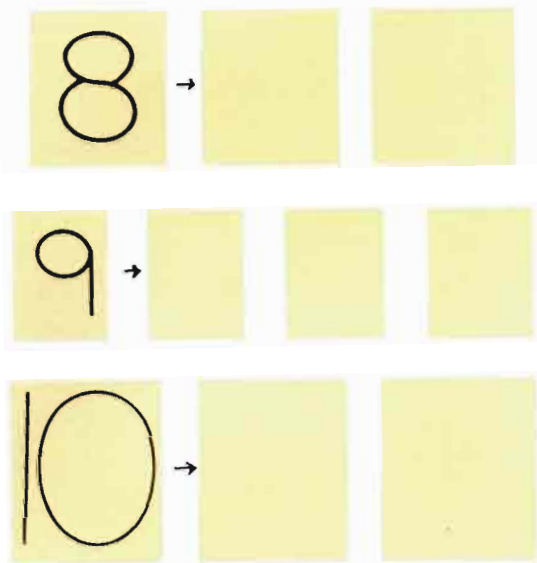

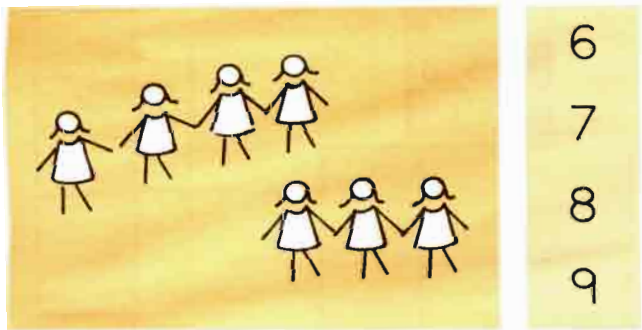

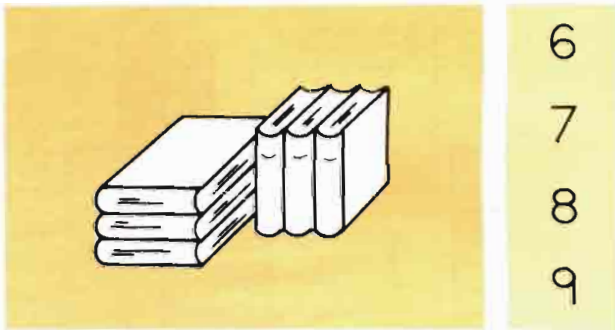

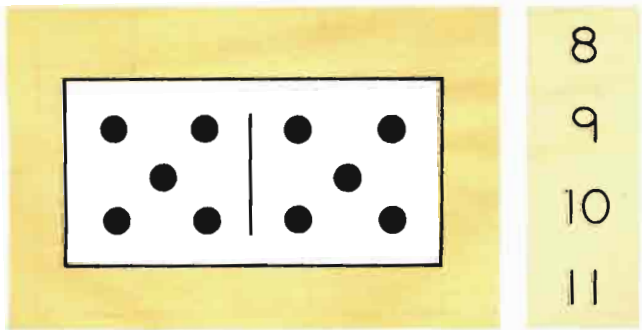

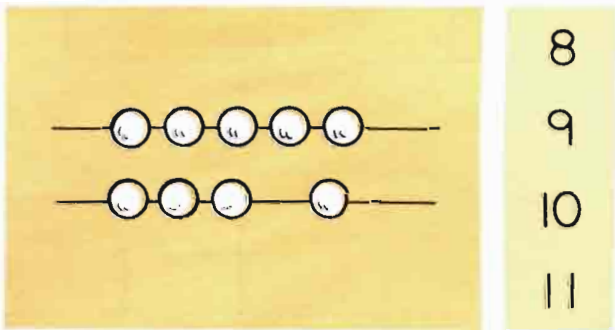

Please circle the number of things in each picture.

Favor de poner un círculo en el número de cosas en cada dibujo.

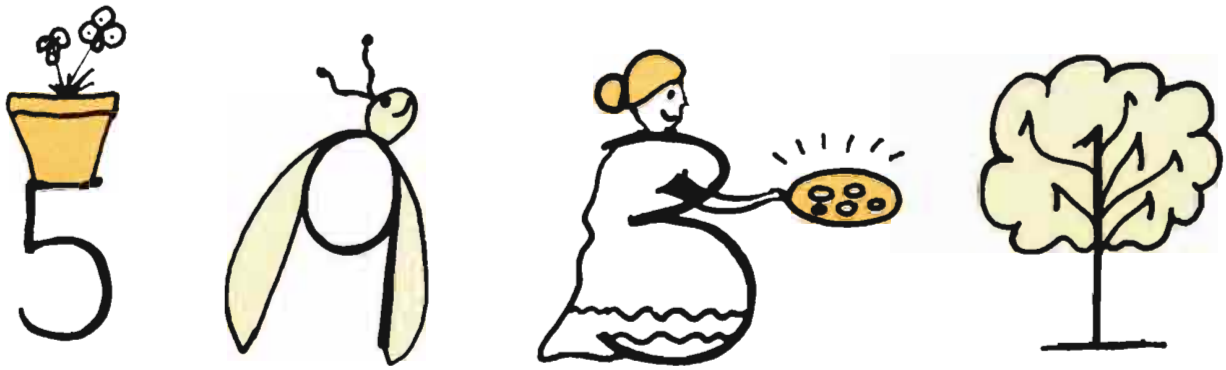

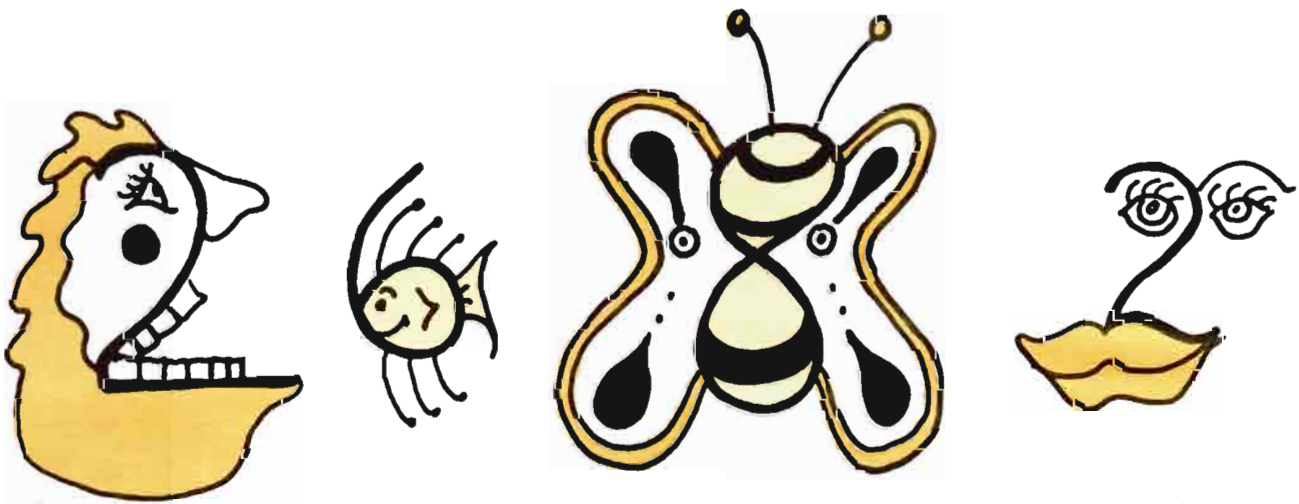

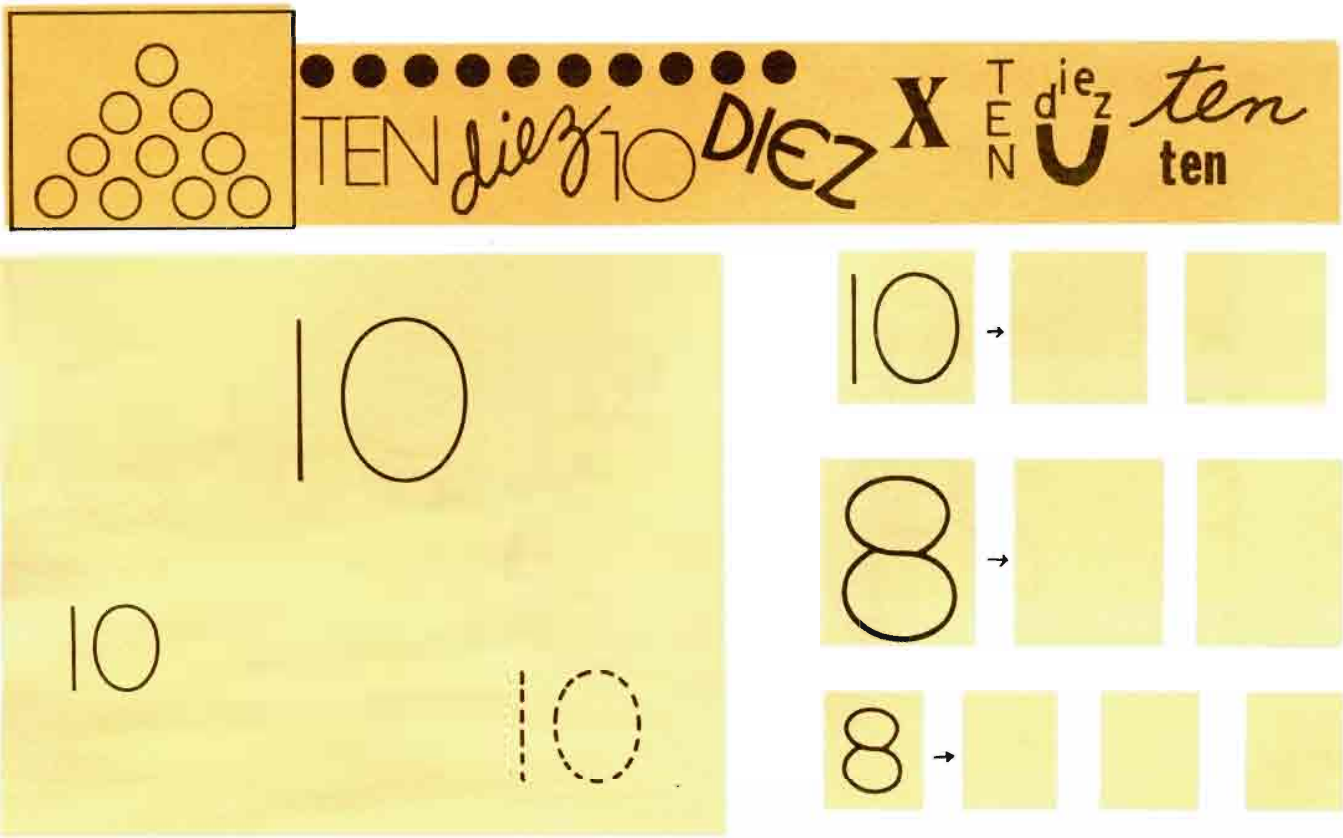

FIND THE NUMBER IN EACH PICTURE

Encuentre el número en cada retrato

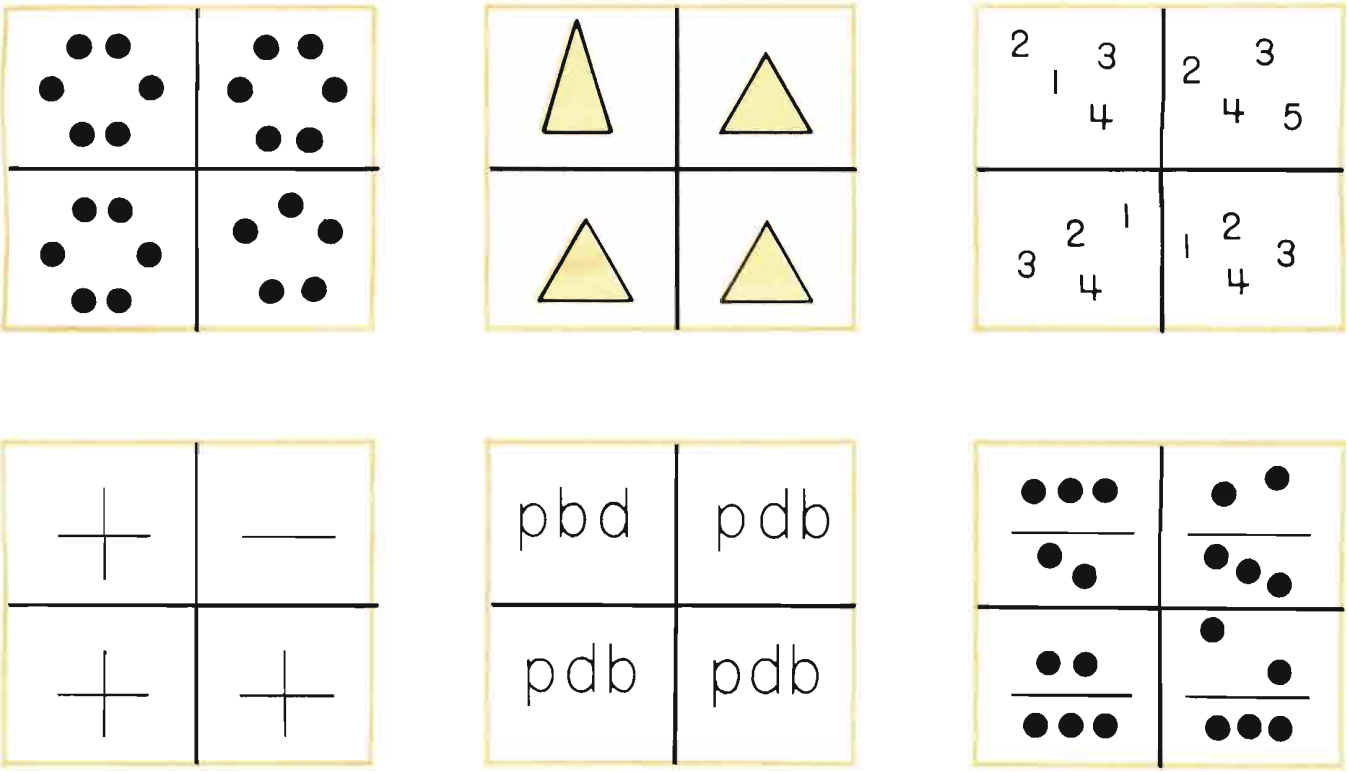

Which one isn't like the others?

¿Cuál no es igual que los otros?

1 2 3 4 5 6 7 8 9 10 11 12

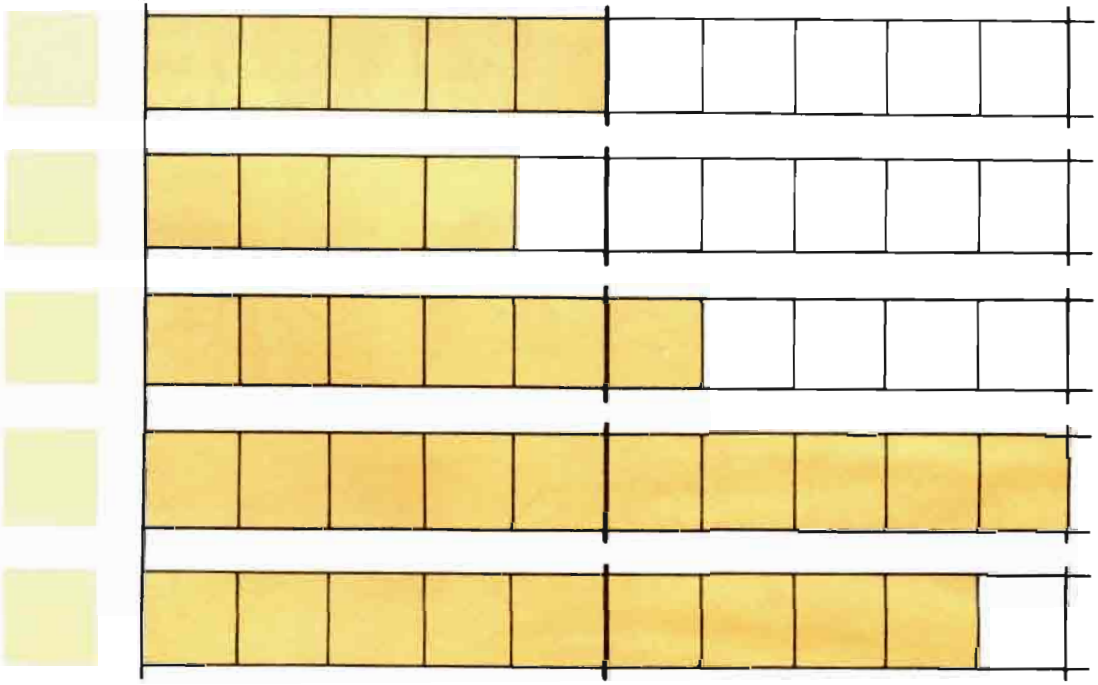

How many blocks are colored?

¿Cuántos bloques están pintados de color?

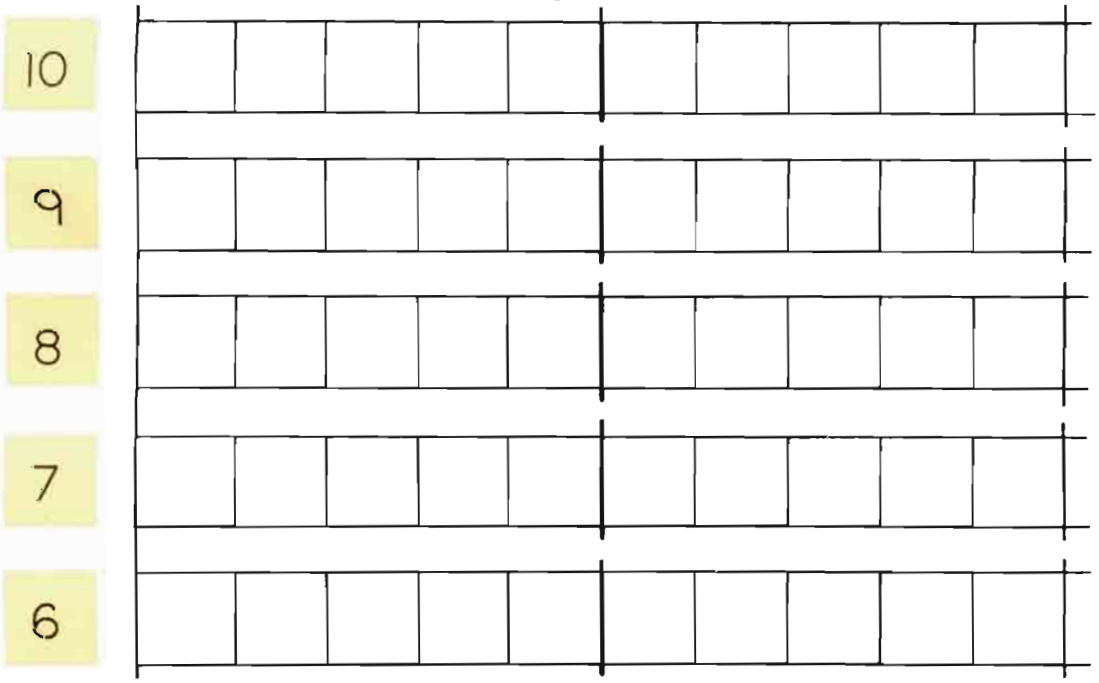

Please color the number of blocks given.

Favor de pintar de color el número de bloques dados.

I HAVE
yo tengo

CIRCLE HOW MANY
ponga un círculo en los que usted tenga

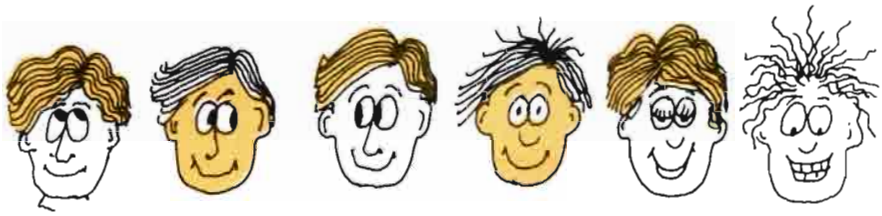

BROTHERS
hermanos

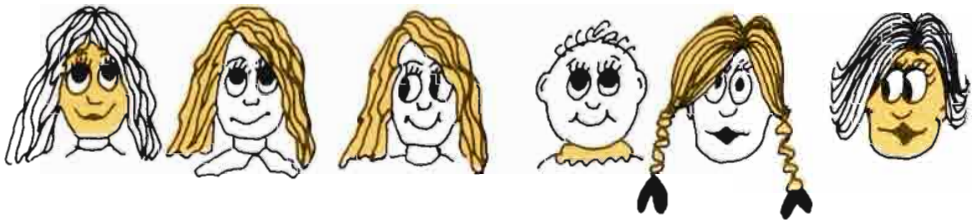

SISTERS
hermanas

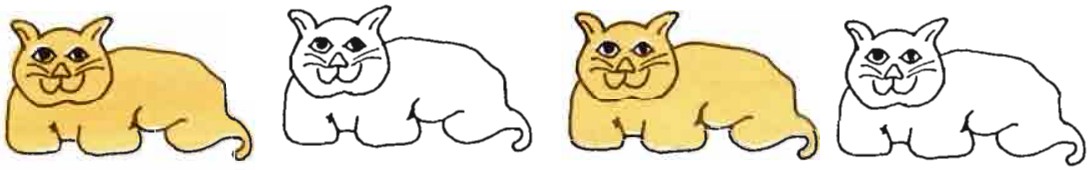

CATS
gatos

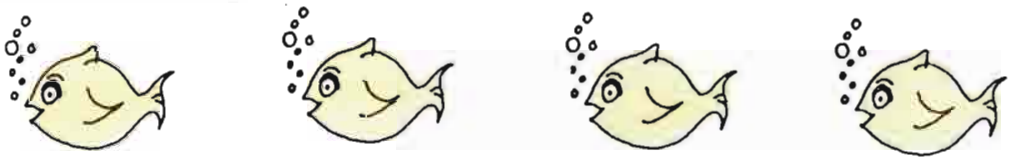

FISH
pescados

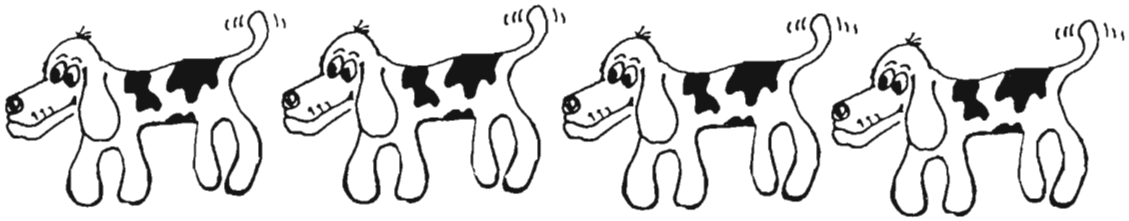

DOGS
perros

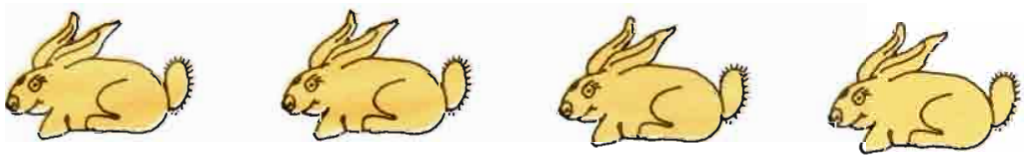

RABBITS
conejos

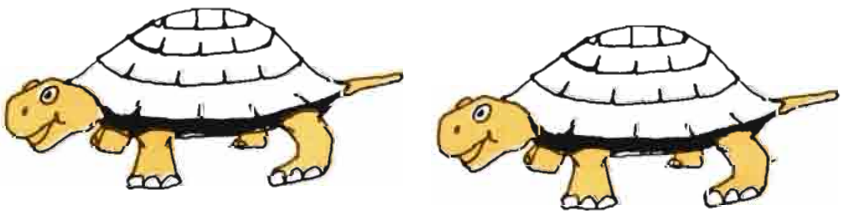

TURTLES
tortugas

1 2 3 4 5 6 7 8 9 10 11 12 13 14

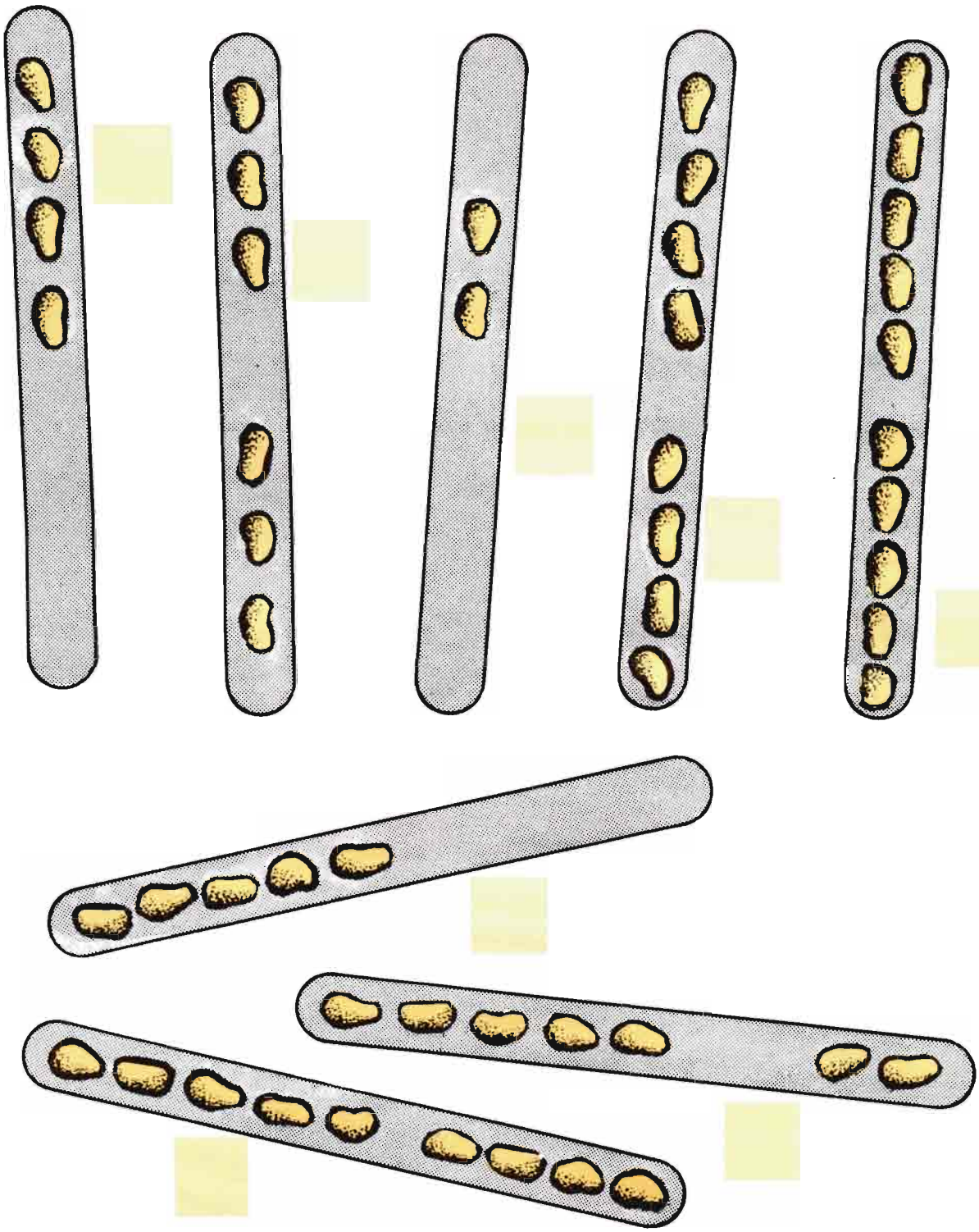

How many beans on each stick?

¿Cuántos frijoles hay en cada palo?

Please use counters.

Favor de usar los objetos que tenga para contar.

2 + 0 =

2 + 1 =

2 + 2 =

2 + 3 =

Please make up two examples of your own.
Favor de hacer dos ejemplos suyos.

+ =

+ =

1 + 1 =

2 + 2 =

3 + 3 =

4 + 4 =

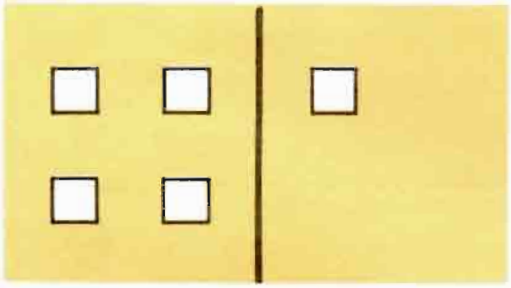

Please make up two examples of your own.
Favor de hacer dos ejemplos suyos.

+ =

+ =

+ =

plus equals

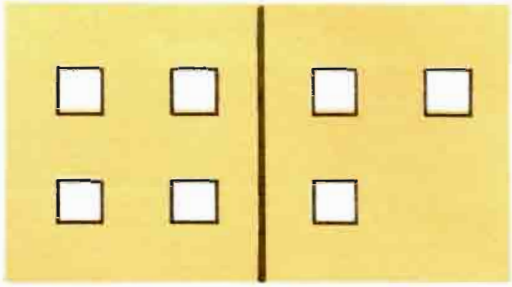

+ =

más son

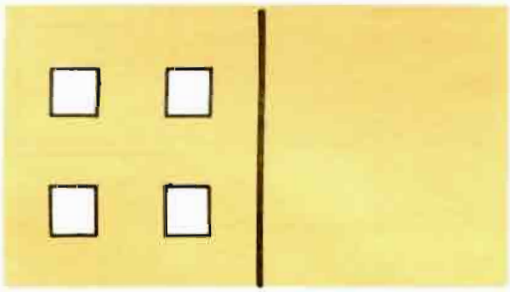

+ =

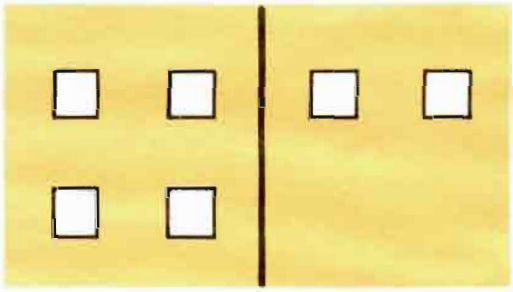

+ =

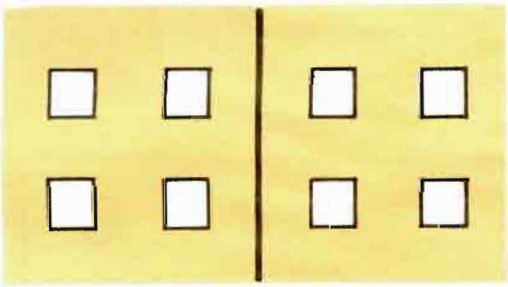

+ =

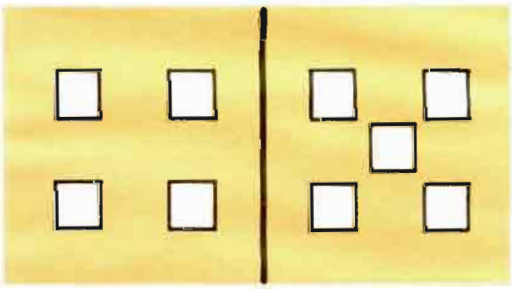

+ =

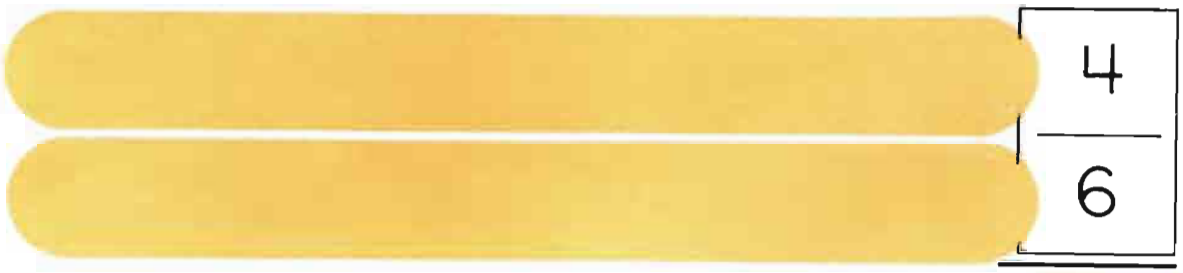

Find the 2 sticks indicated.

Halle los dos palitos indicados.

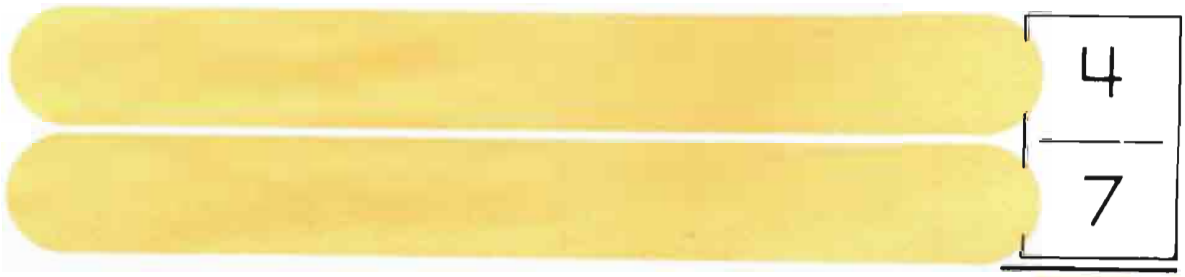

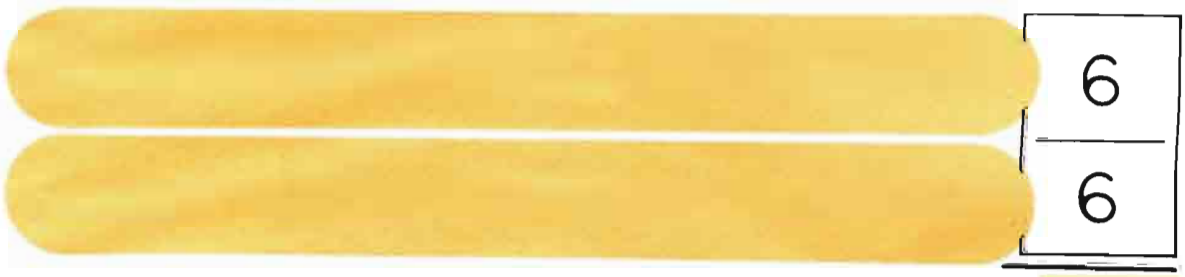

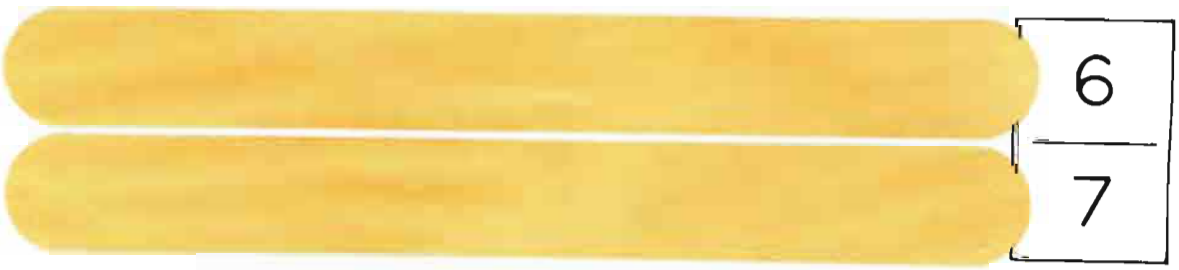

Show the total number of beans. →

Enseñe el número total de frijoles.

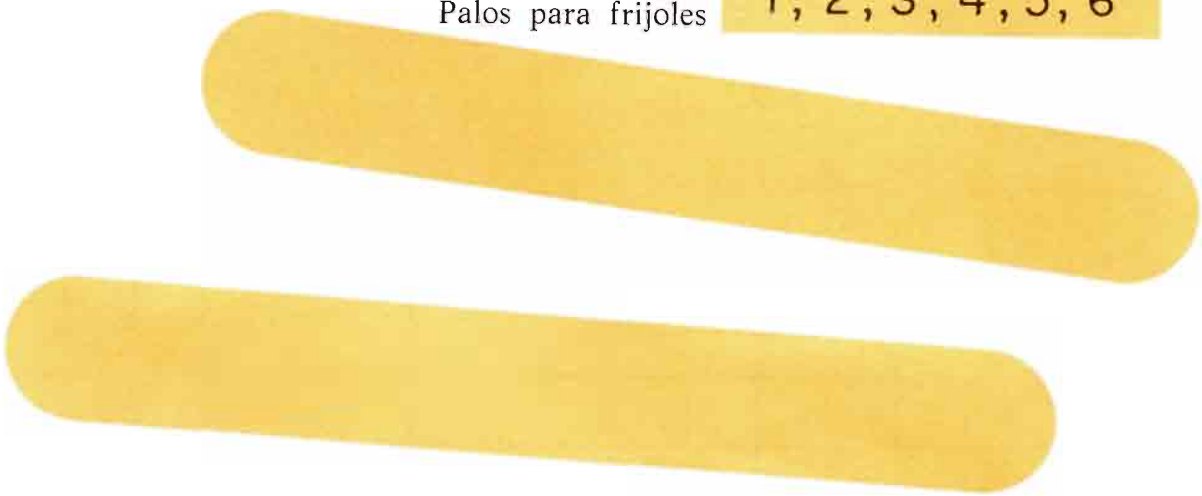

Bean sticks
Palos para frijoles

1, 2, 3, 4, 5, 6

	2	6	3	5	1
	+ 5	+ 1	+ 4	+ 2	+ 6
Total					

1, 2, 3, 4, 5, 6, 7, 8, 9

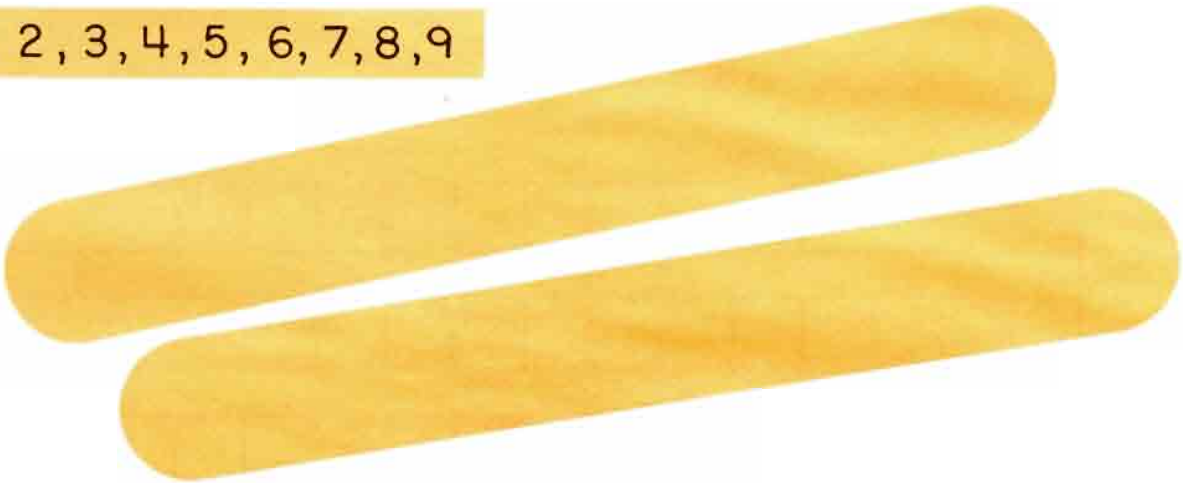

	1	2	3	4	5
	+ 9	+ 8	+ 7	+ 6	+ 5
Total					

3 4 5 6 7 8 9 10 11 12 13 14 15 16

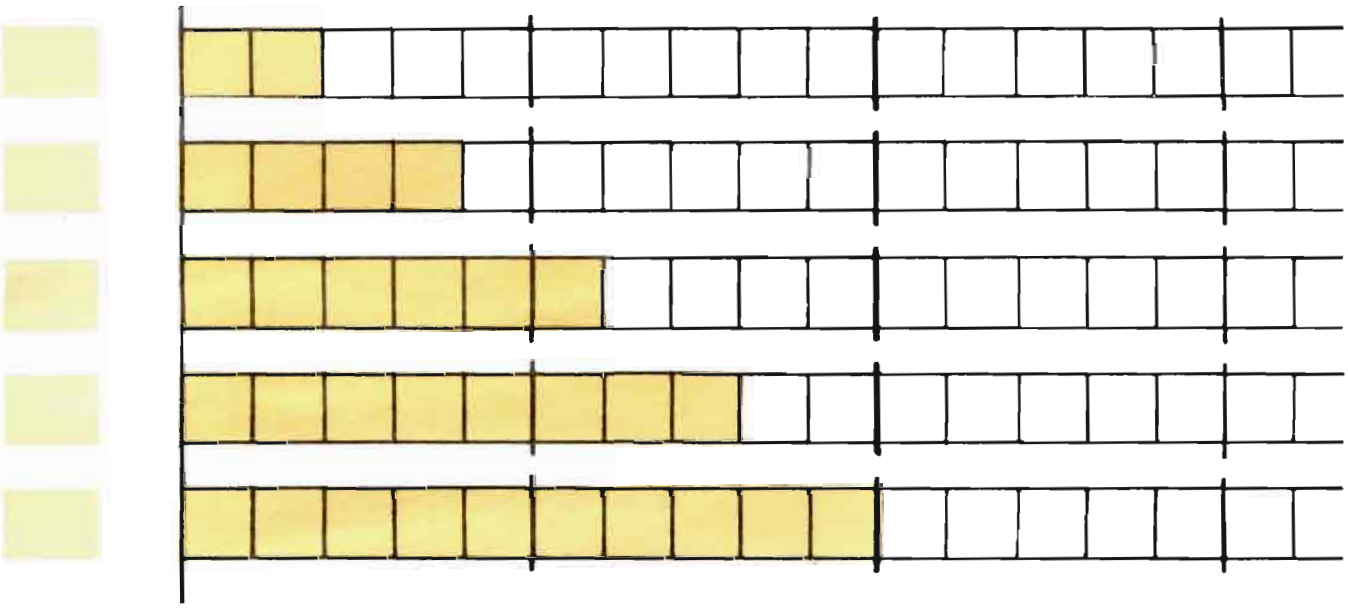

How many blocks are colored?

¿Cuántos bloques están pintados de color?

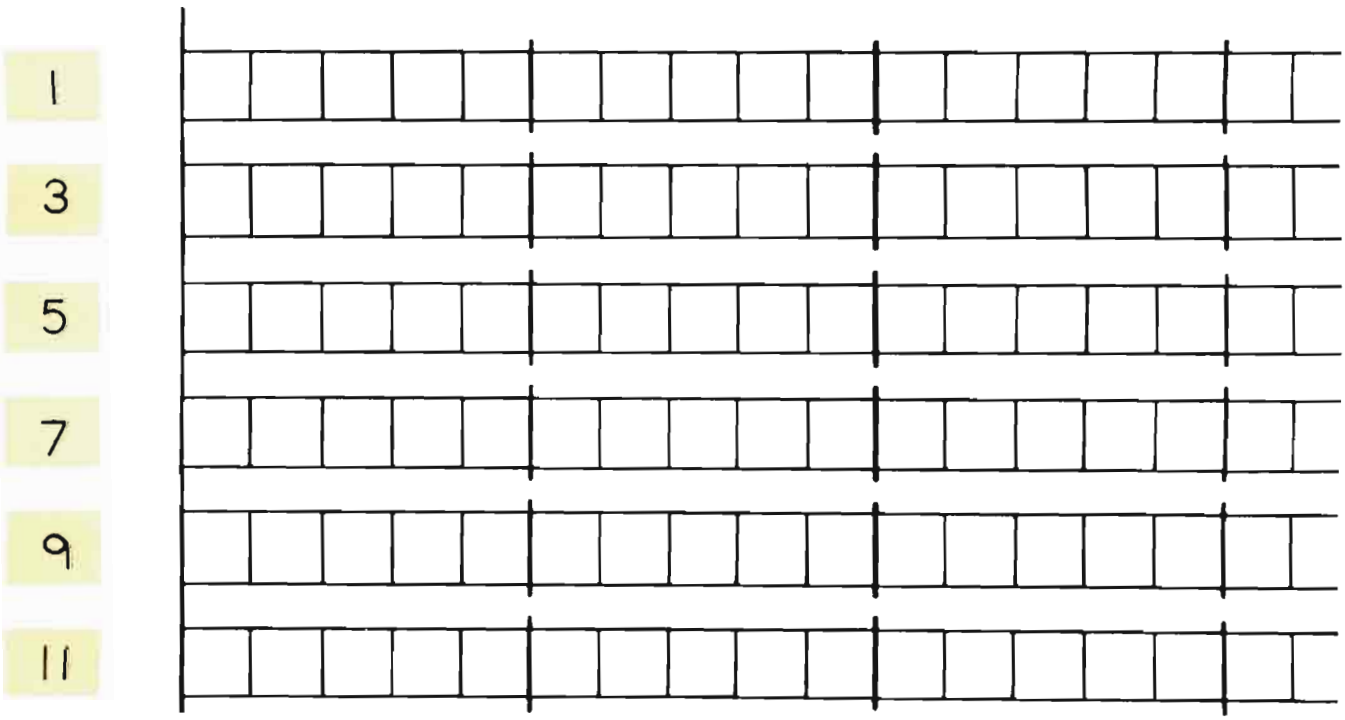

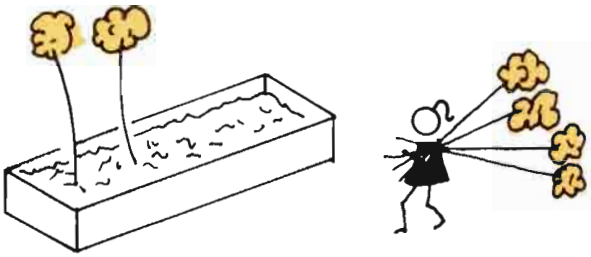

Please color the number of blocks given.

Favor de pintar de color el número de bloques dados.

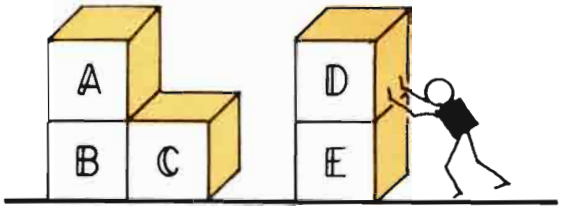

$2 + 4 =$

plus equals

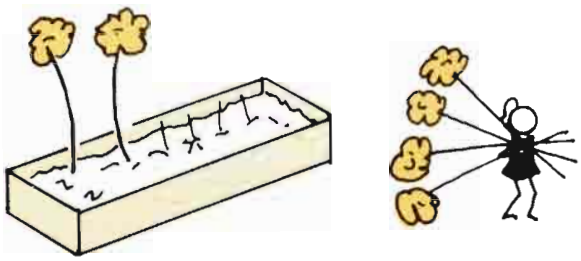

$3 + 2 =$

más son

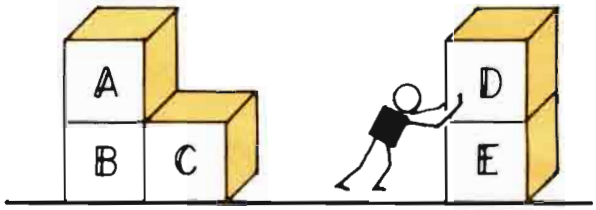

$6 - 4 =$

minus equals

$5 - 2 =$

menos son

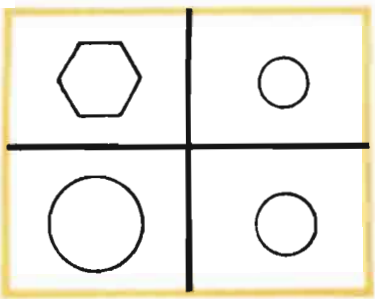

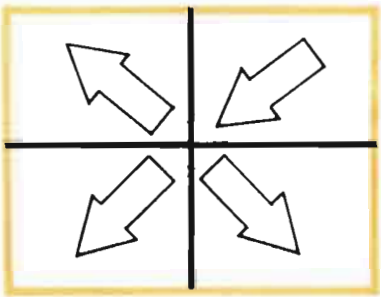

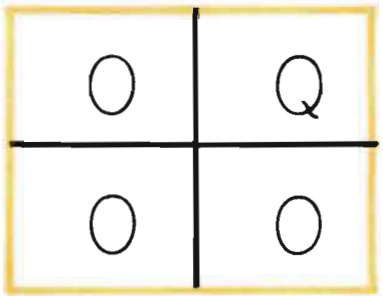

Which one isn't like the others?

¿Cuál no es igual a los otros?

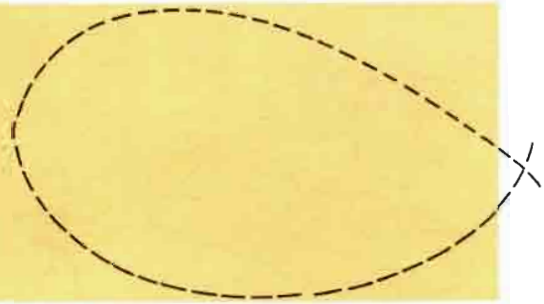

Please use counters.

Favor de usar objetos para contar.

5 − 1 =

5 − 0 =

5 − 3 =

5 − 5 =

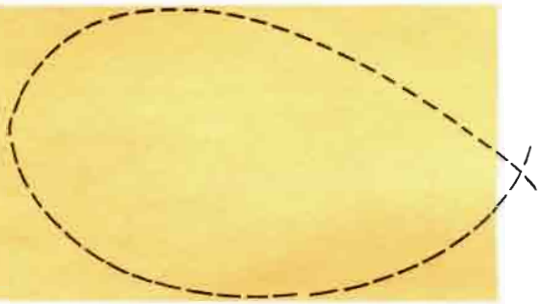

Please make up two examples of your own.

Favor de hacer ejemplos suyos.

5 − =

5 − =

6 − 1 =

6 − 3 =

6 − 2 =

6 − 4 =

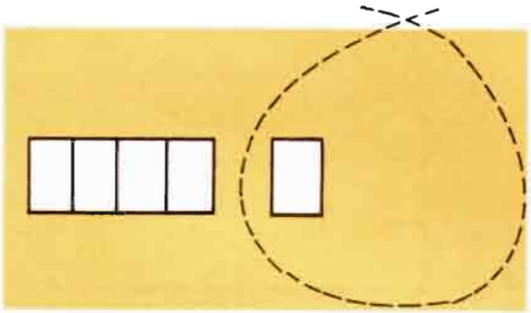

Please make up two examples of your own.

Favor de hacer ejemplos suyos.

6 − =

6 − =

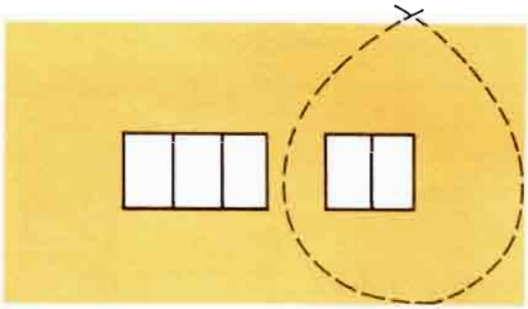

_ =

minus equals

_ =

menos son

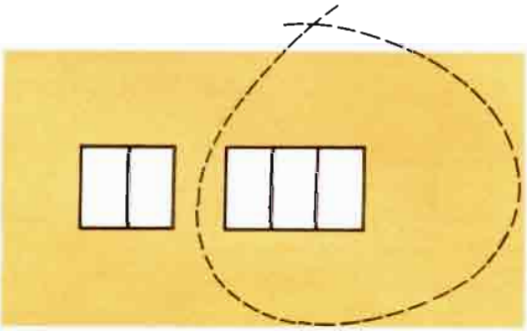

_ =

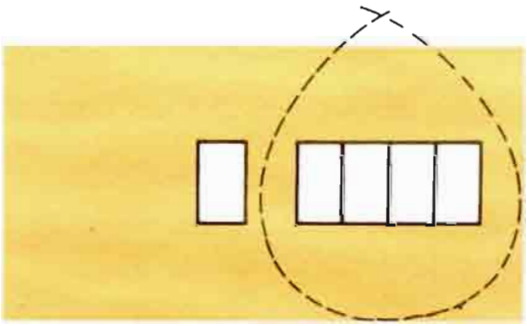

_ =

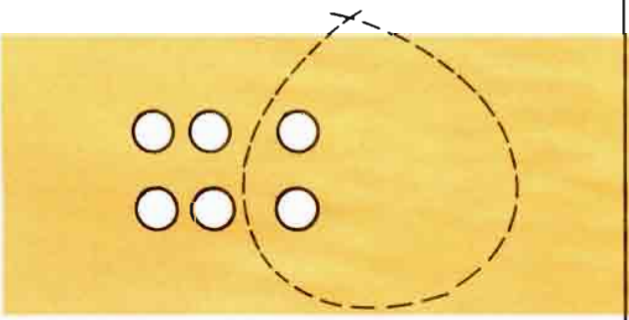

_ =

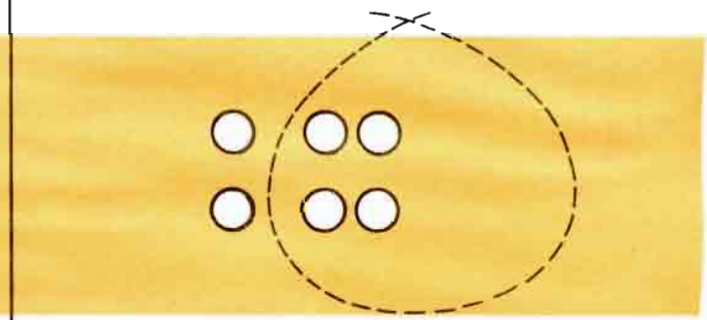

_ =

Windows and Panes

If a counter is placed on one pane, then a counter must be placed on each pane in that window. Only one counter on any one pane.

Ventanas y Vidrios

Si el objeto para contar es puesto en un vidrio, después el objeto para contar debe ponerse en cada vidrio en esa ventana.
No más de un objeto para contar en cada uno de los vidrios.

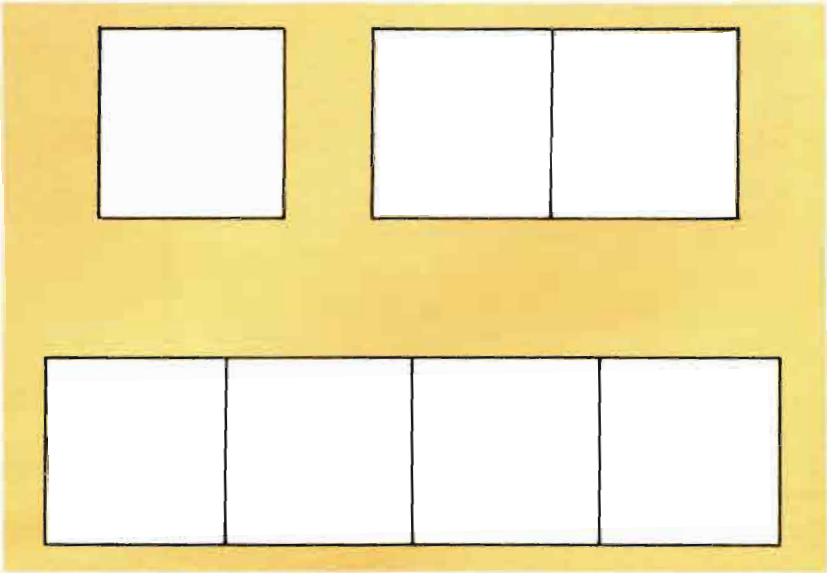

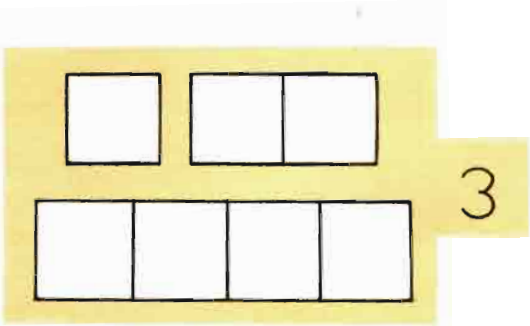

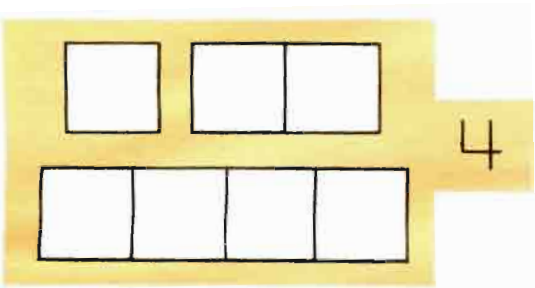

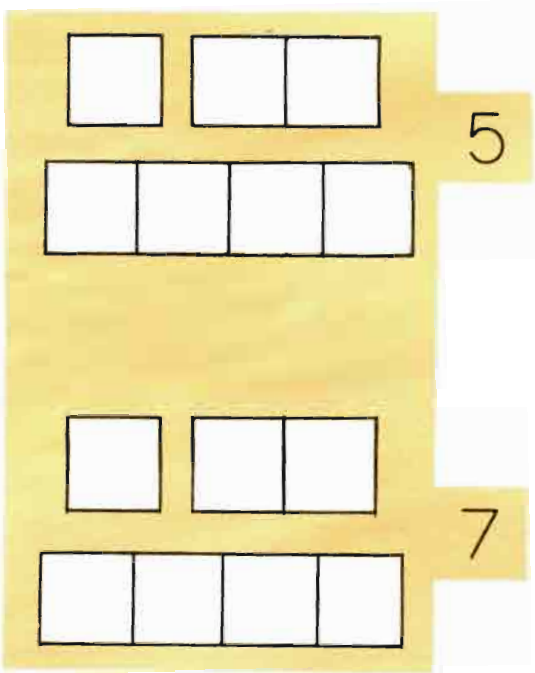

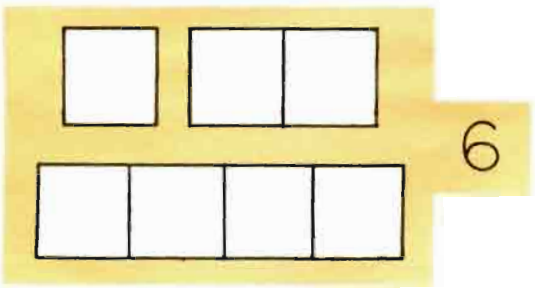

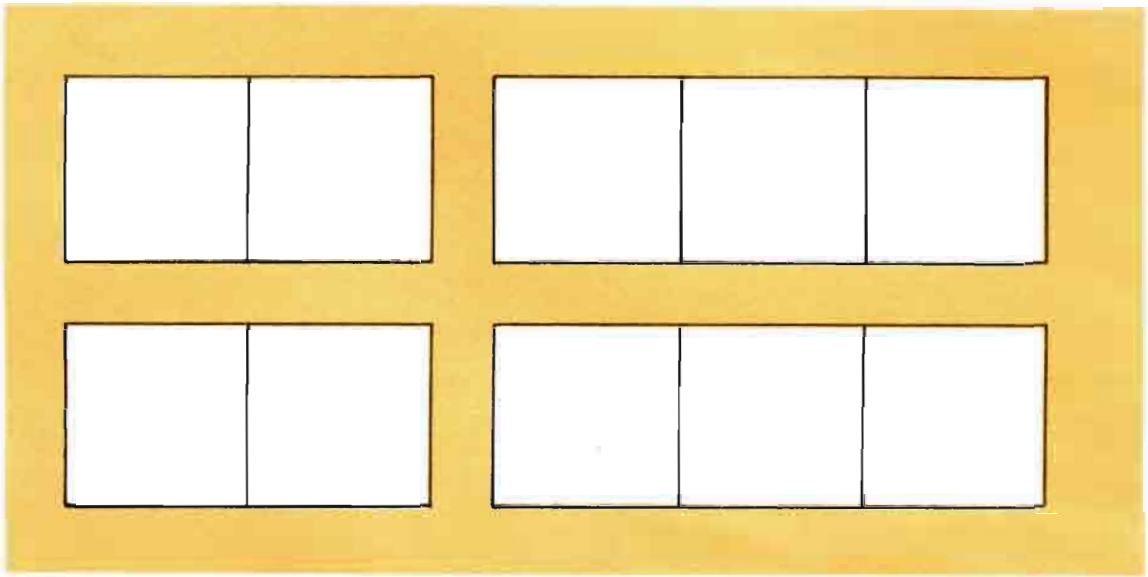

Please color in windows to show each combination.

Favor de pintar de color las ventanas para demostrar la combinación.

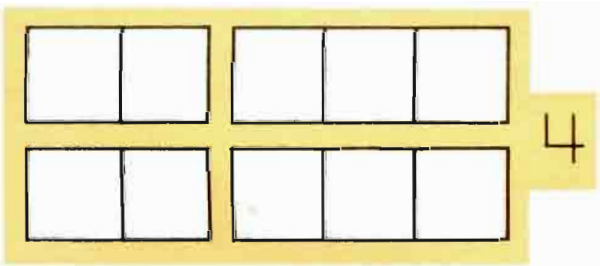

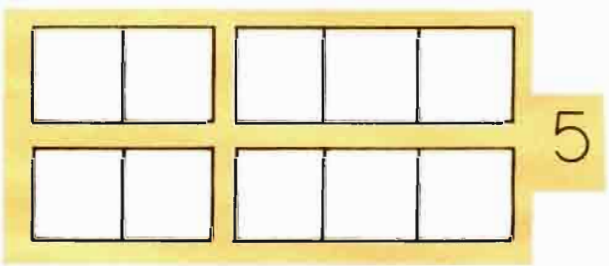

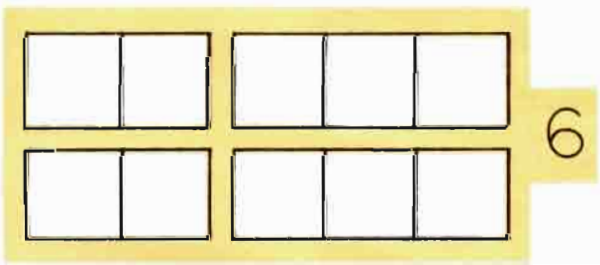

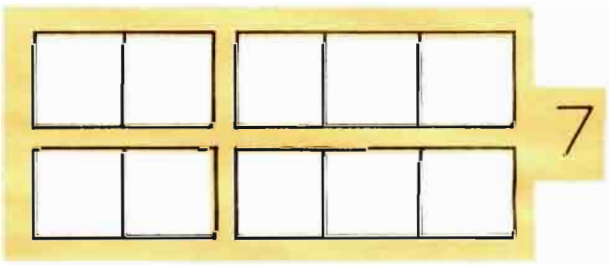

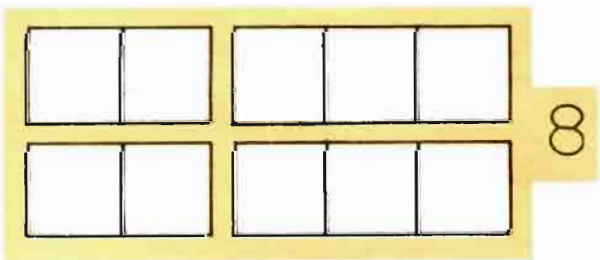

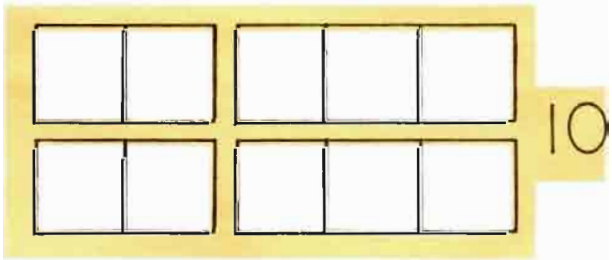

Please color in windows to show each combination.

Favor de pintar de color las ventanas para demostrar la combinación.

You may use counters to act out the examples.

Puede usar objetos para contar, como en los ejemplos.

1			
+ 6	+	+	+
	7	7	7

Please make up examples of your own.

Favor de hacer ejemplos suyos.

+	+	+	+

7			
− 6	−	−	−
	1	1	1

Please make up examples of your own.

Favor de hacer ejemplos suyos.

−	−	−	−

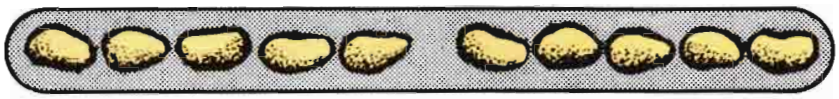

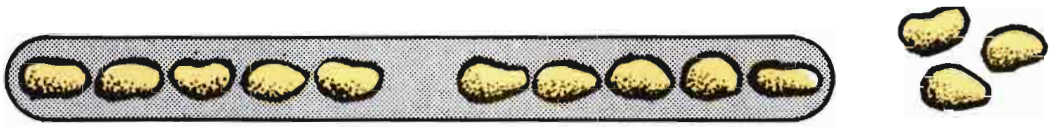

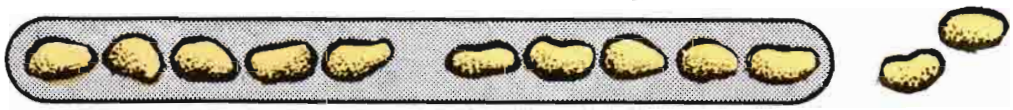

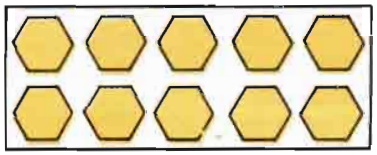

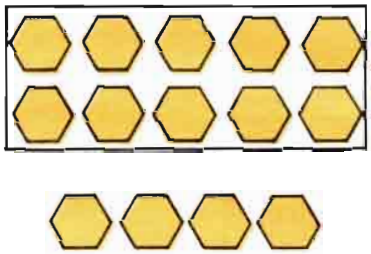

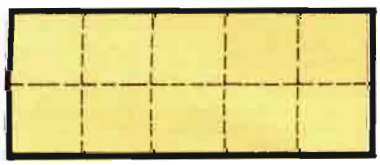

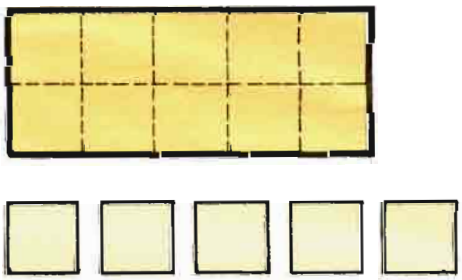

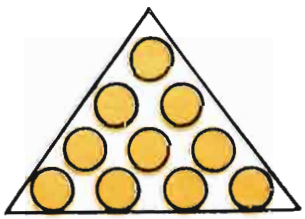

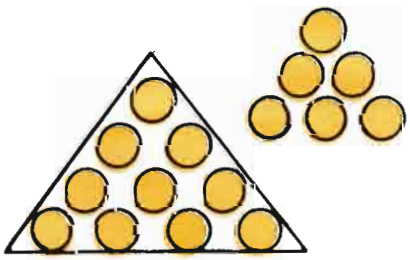

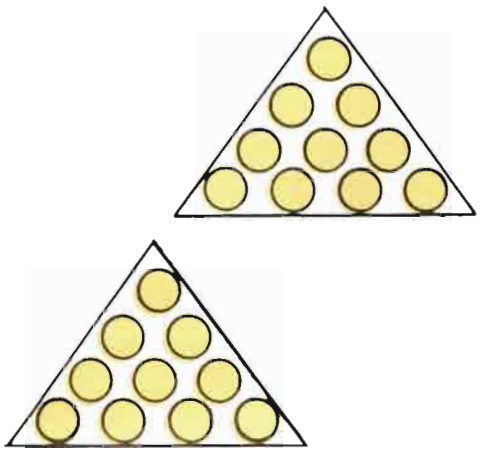

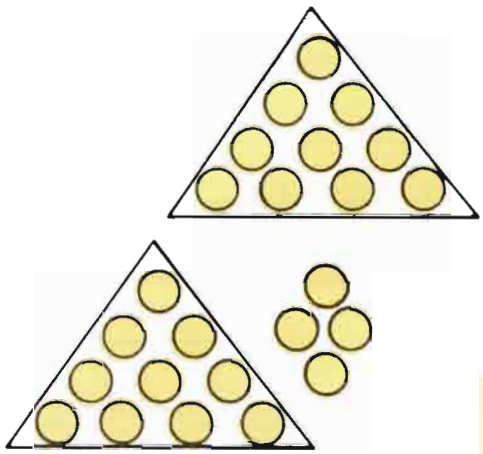

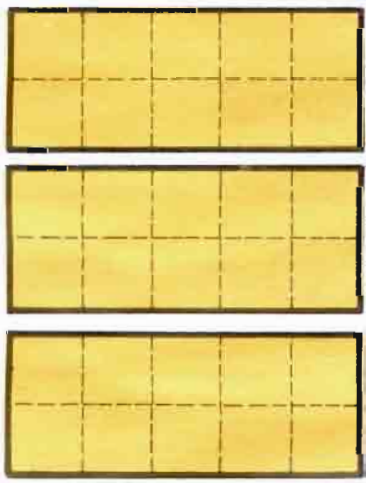

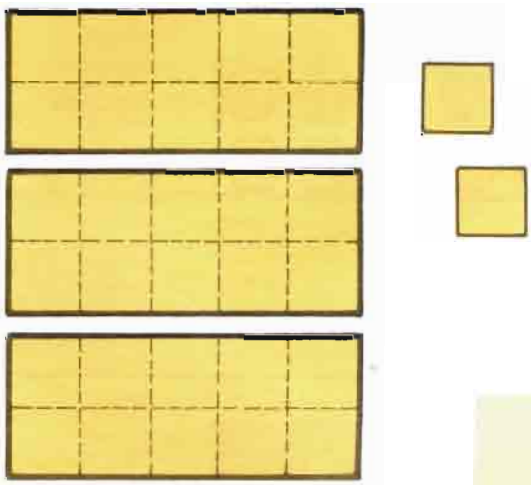

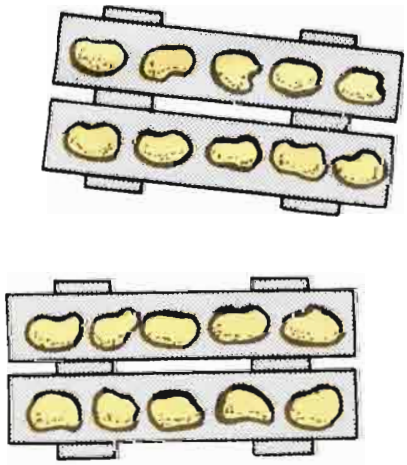

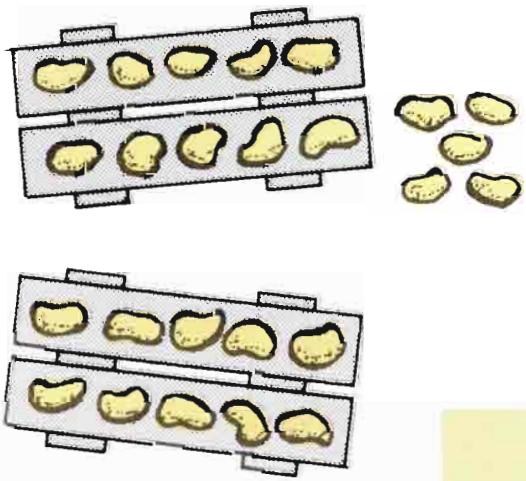

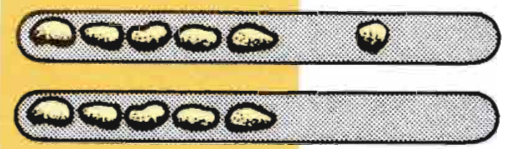

How many? ¿Cuántos?

____

\+ ____

Total ____

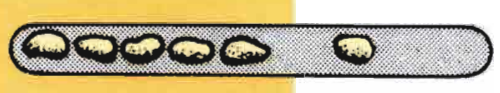

____

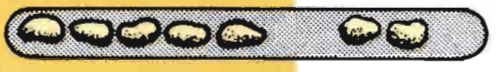

\+ ____

____

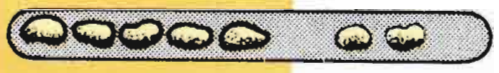

____

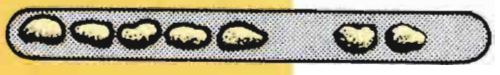

\+ ____

____

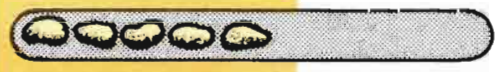

____

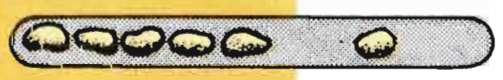

\+ ____

____

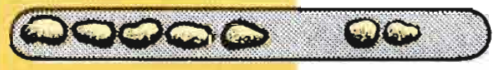

____

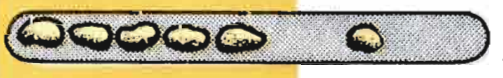

\+ ____

____

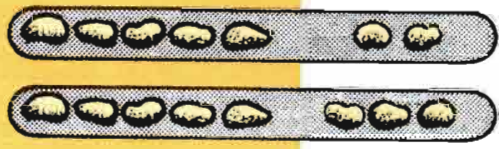

____

\+ ____

Total ____

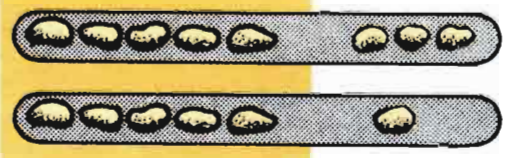

____

\+ ____

____

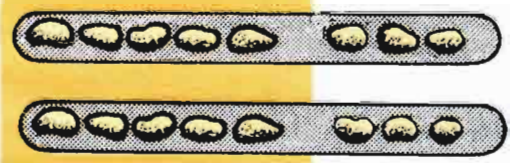

____

\+ ____

____

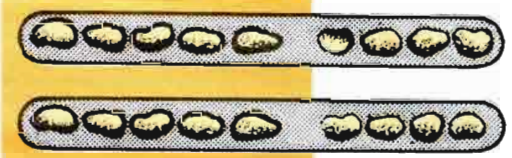

____

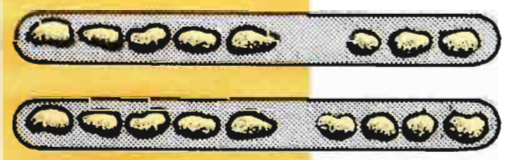

\+ ____

____

____

\+ ____

____

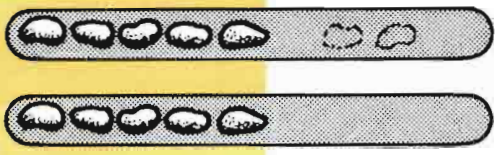

Please add the missing beans.

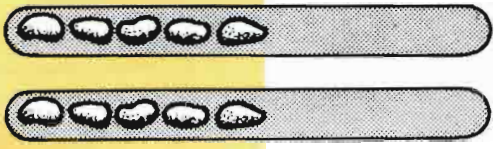

7
+5

Total _____

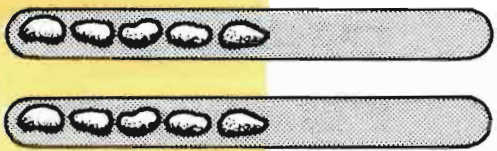

6
+6

_____

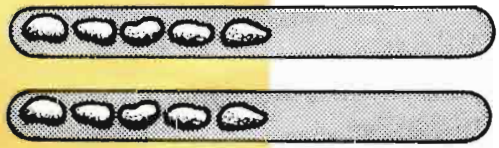

5
+7

_____

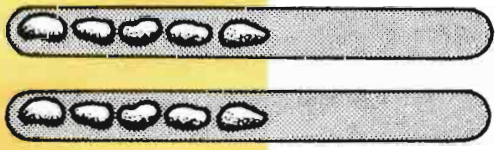

7
+6

_____

7
+7

_____

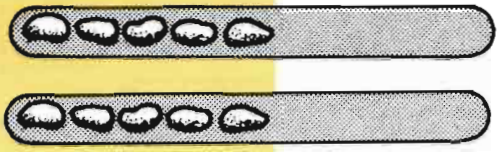

Favor de agregar los frijoles que faltan.

8
+8

Total _____

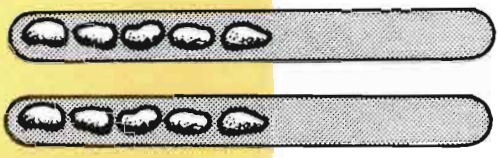

7
+9

_____

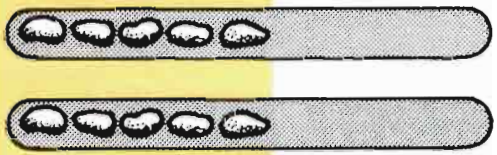

7
+8

_____

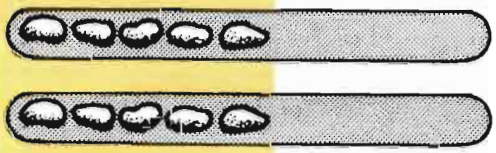

9
+7

_____

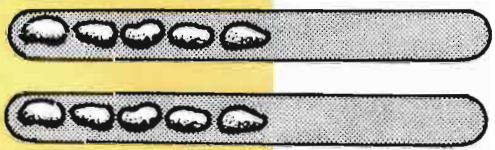

9
+9

_____

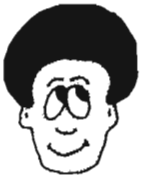

EN NUESTRA CLASE HAY . . .
In our class there are . . .

	15	
	14	
	13	
	12	
	11	
	10	
	9	
	8	
	7	
	6	
	5	
	4	
	3	
	2	
	1	
NIÑOS boys		NIÑAS girls

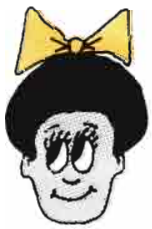

¿ HAY MAS NIÑAS O MAS NIÑOS ? _____
Are there more girls or more boys ?

All together and "IN and OUT"

Todos juntos y "DENTRO y AFUERA"

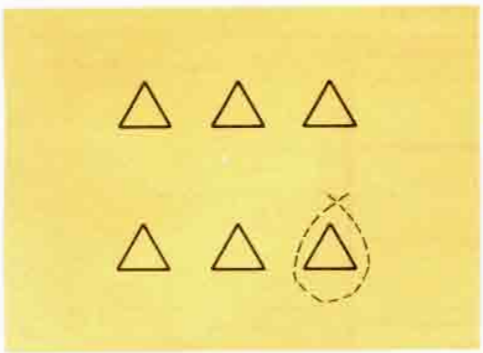

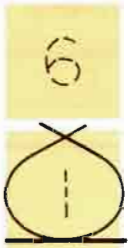

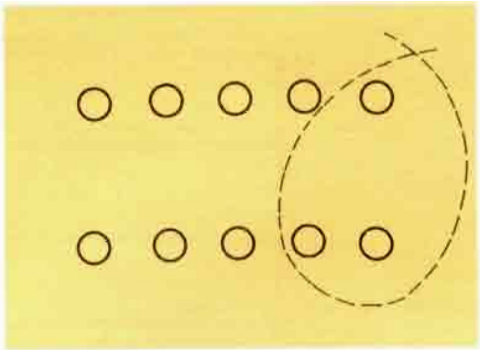

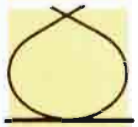

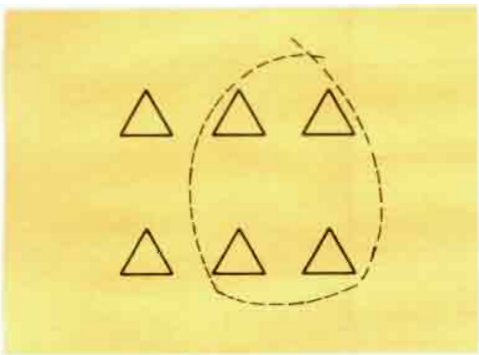

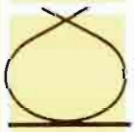

All

In

Out

Todos

Dentro

Afuera

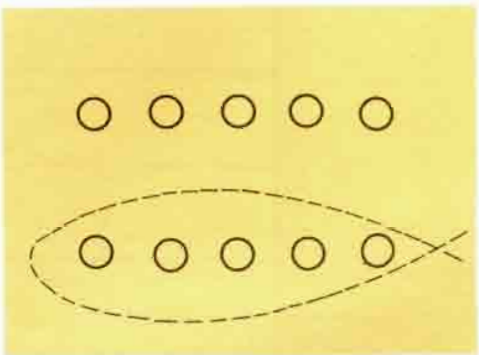

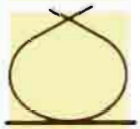

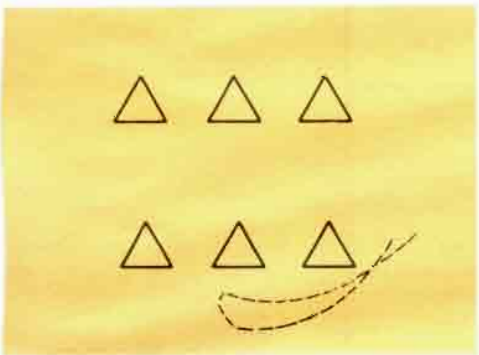

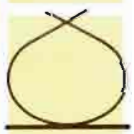

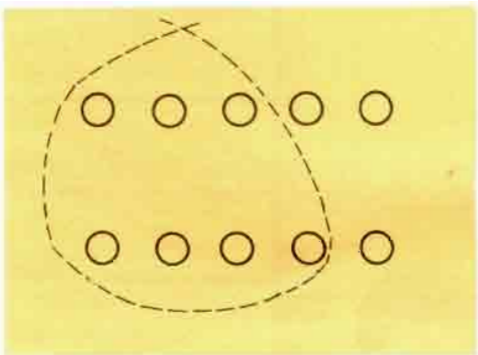

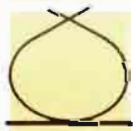

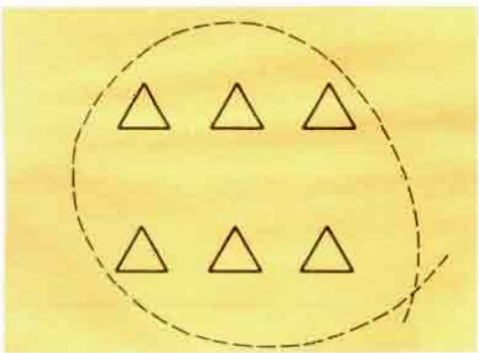

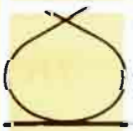

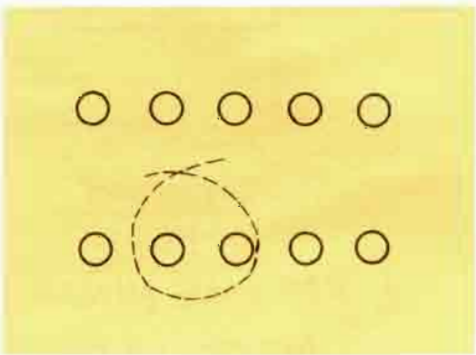

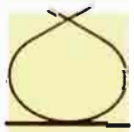

All together and "IN and OUT"

Todos juntos y "DENTRO y AFUERA"

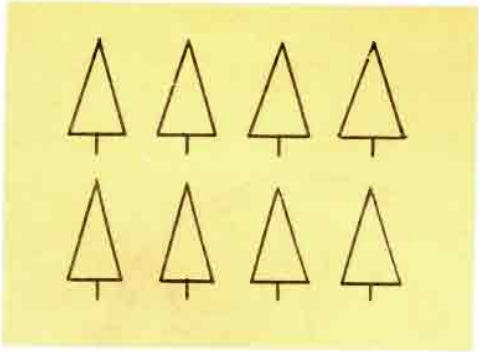

ALL

2

IN

OUT

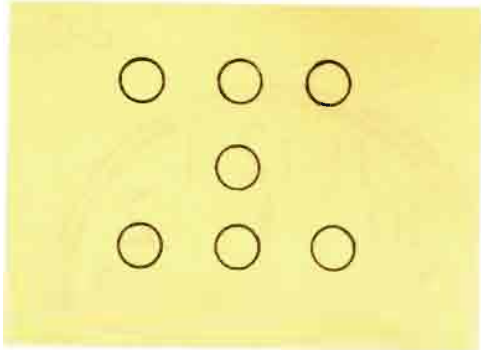

4

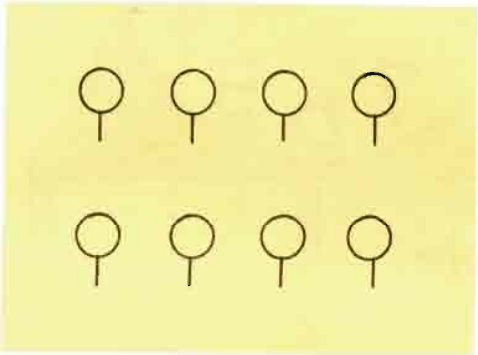

4

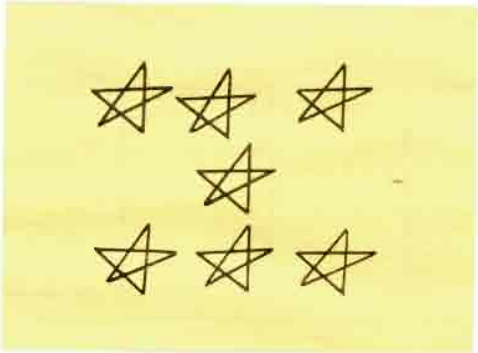

1

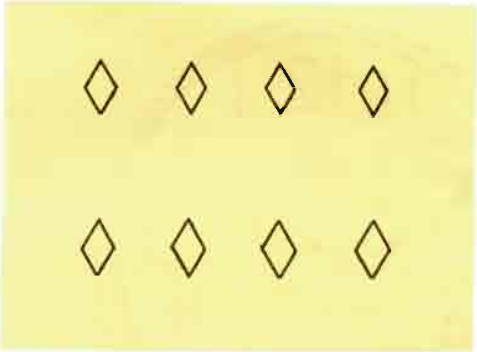

5

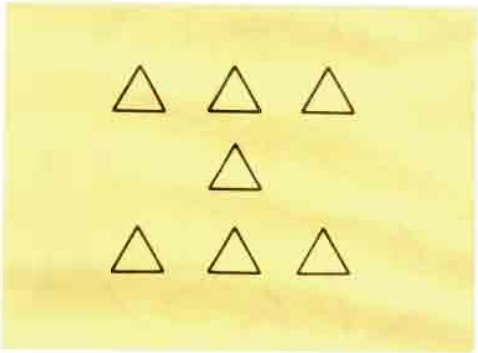

3

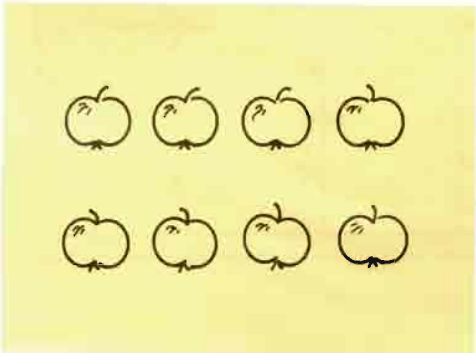

8

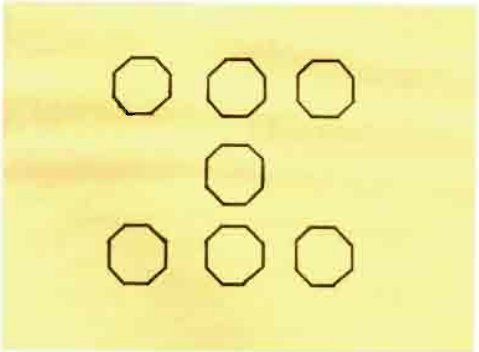

6

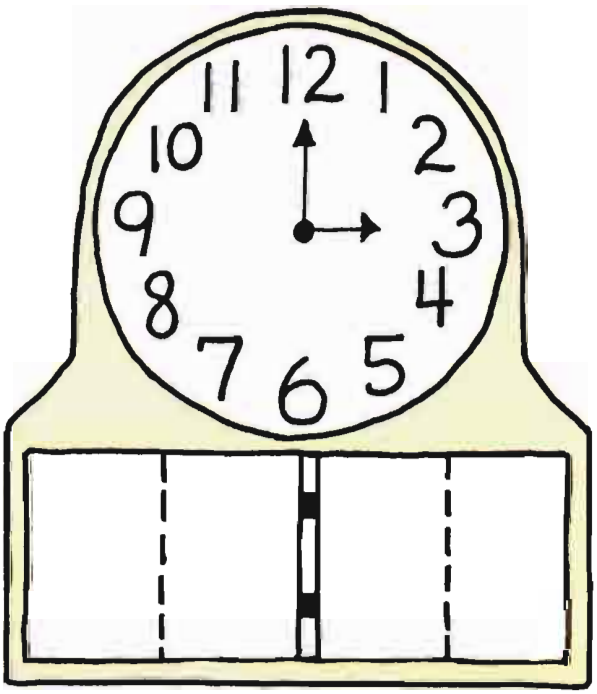

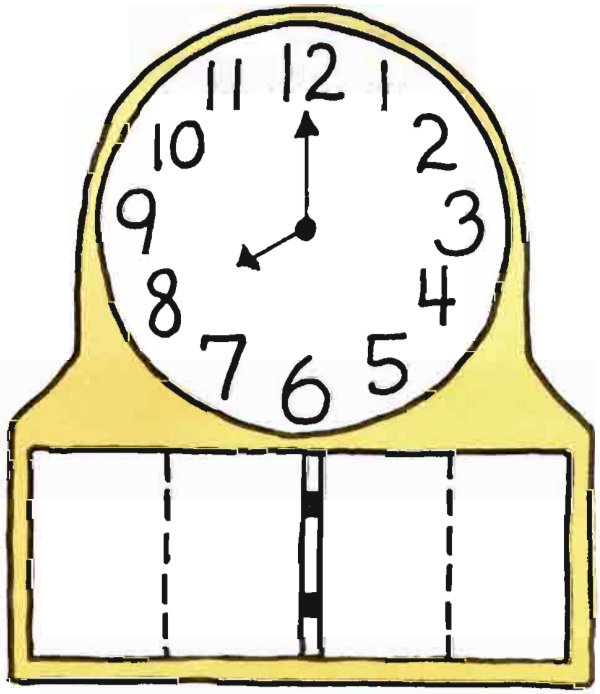

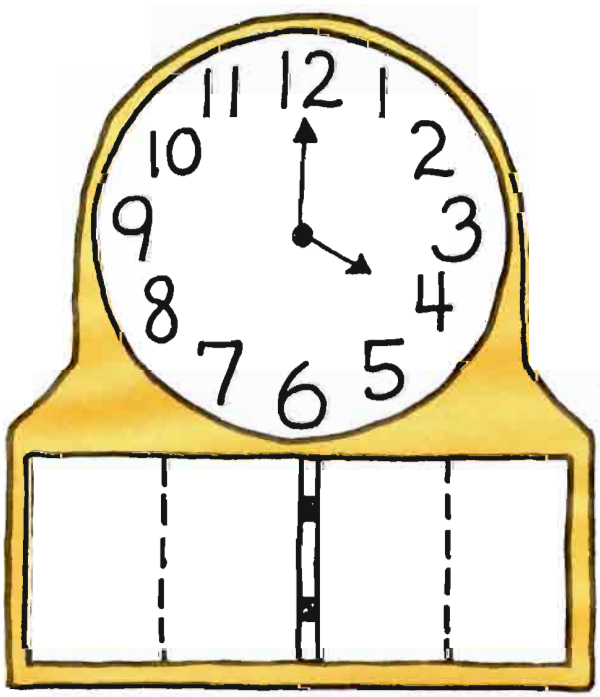

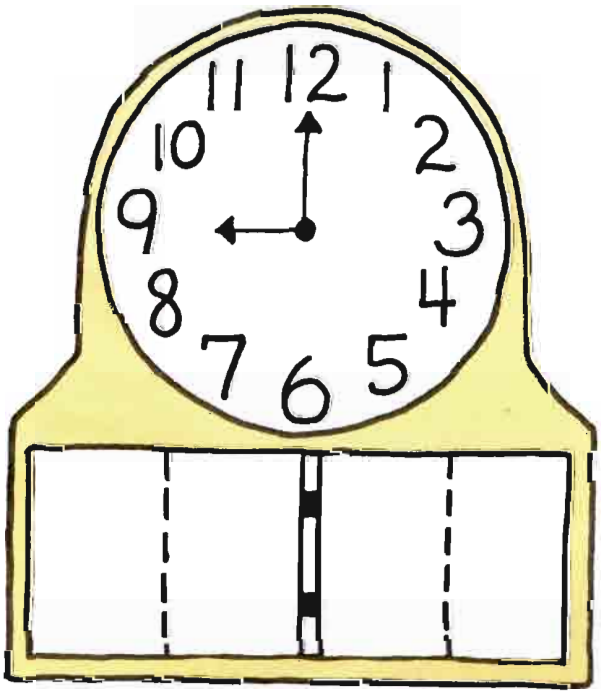

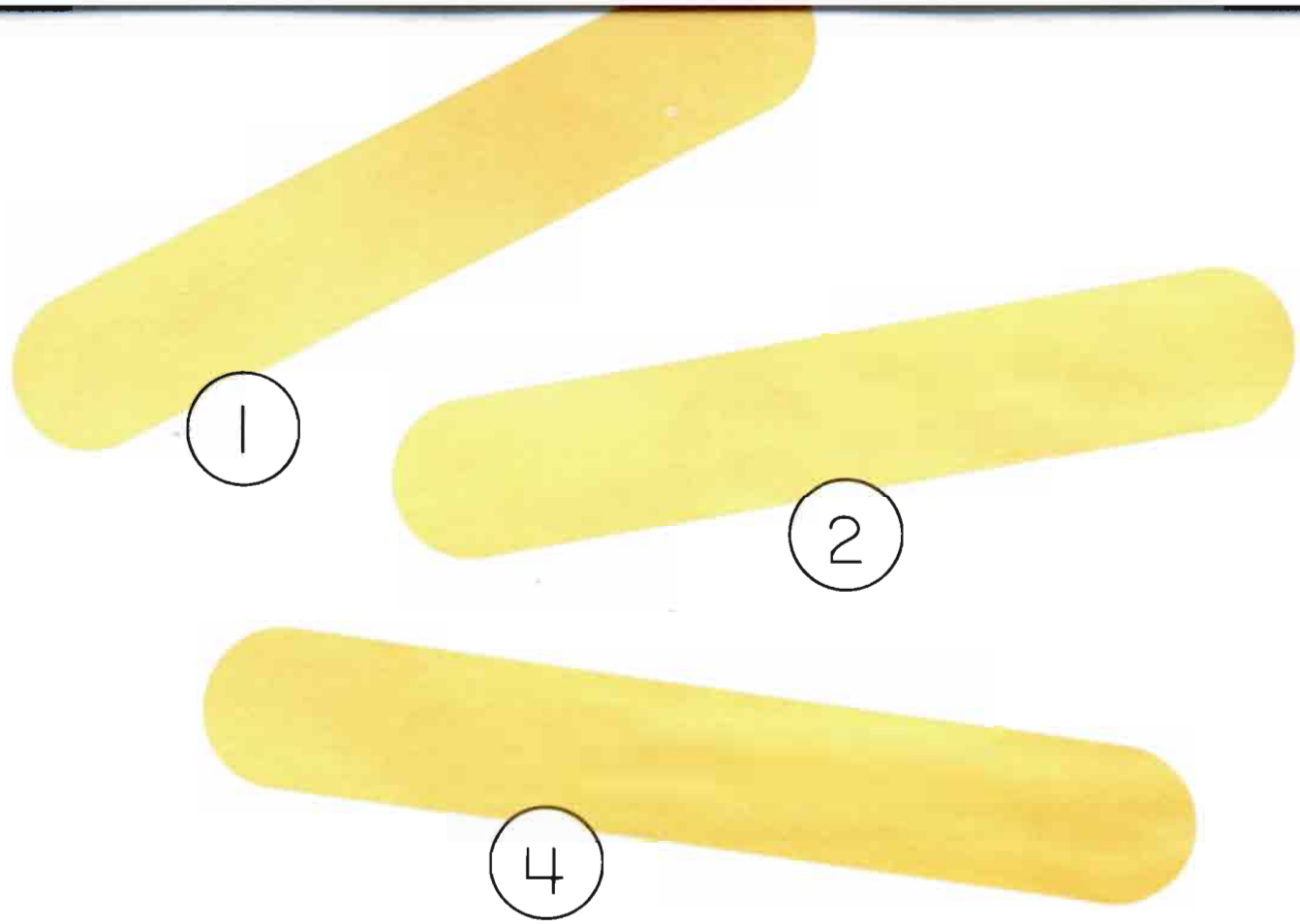

WHAT TIME IS IT ?

¿Qué hora es?

1
2
4

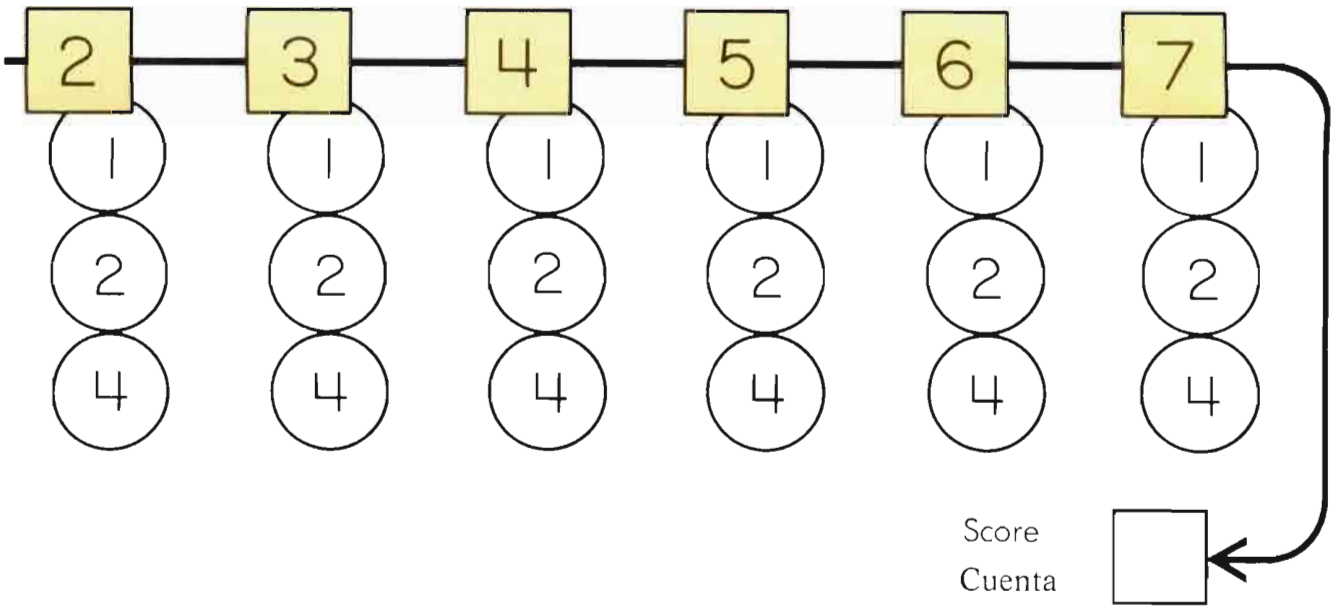
2
3
4
5
6
7
1
2
4
Score
Cuenta

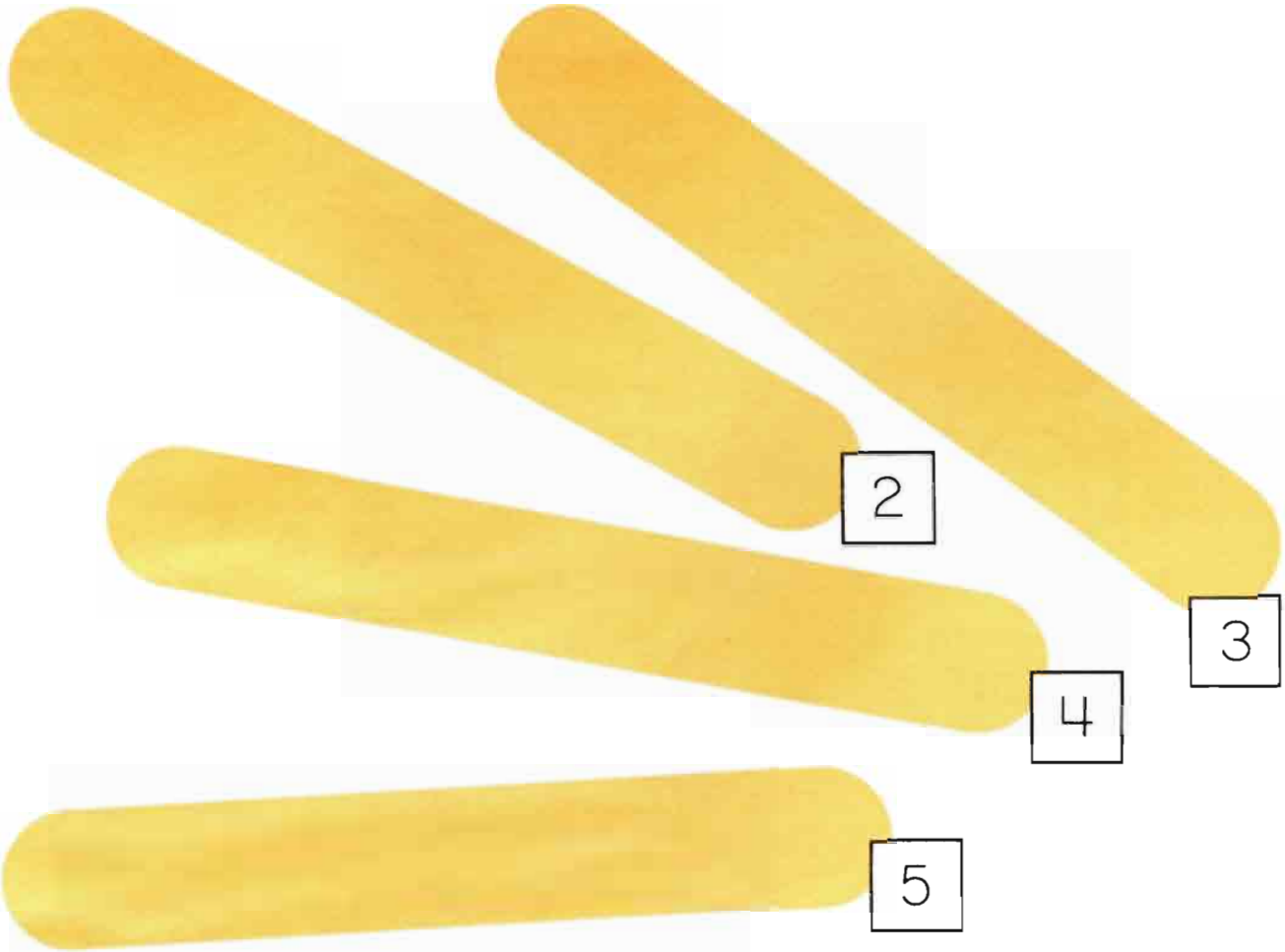

7

2	3
4	5

8

2	3
4	5

9

2	3
4	5

10

2	3
4	5

11

2	3
4	5

12

2	3
4	5

13

2	3
4	5

14

2	3
4	5

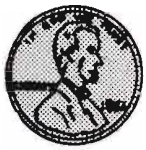

¢

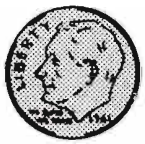

¢

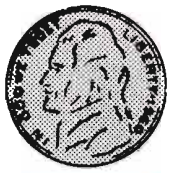

¢

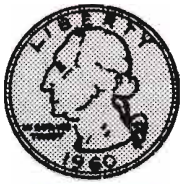

¢

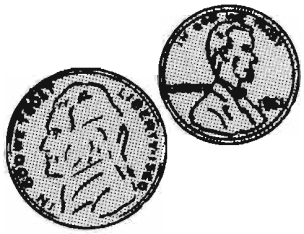

¢

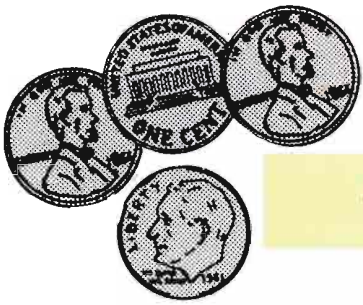

¢

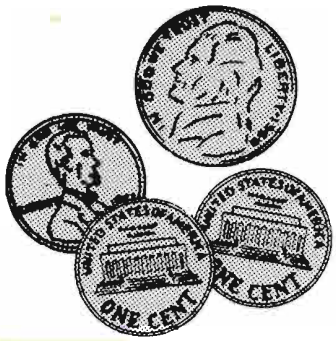

¢

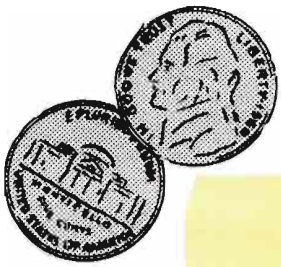

¢

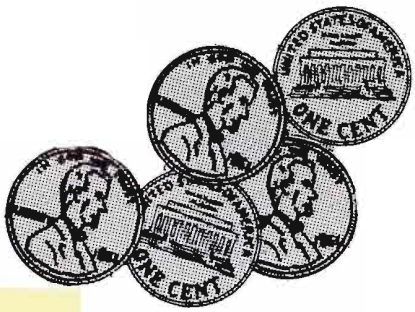

¢

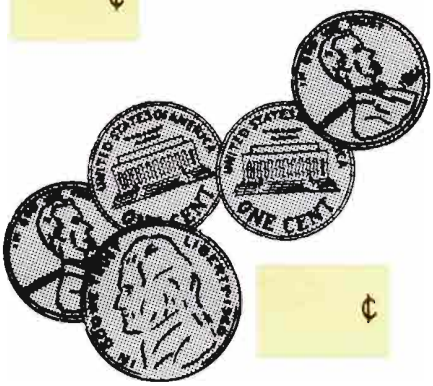

¢

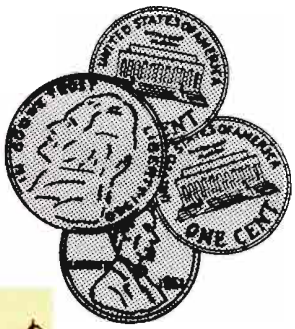

¢

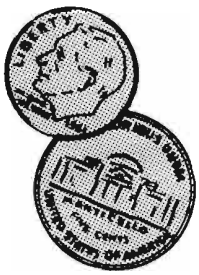

¢

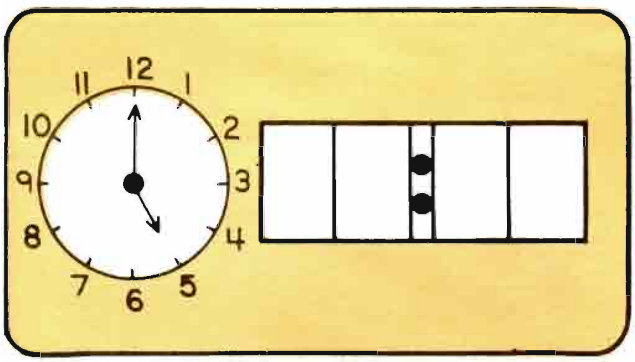
12
1
2
3
4
5
6
7
8
9
10
11

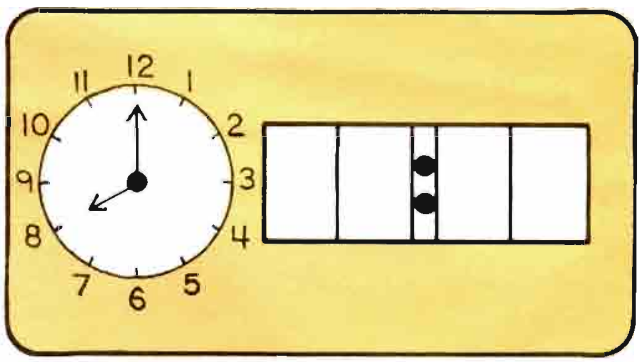
12
1
2
3
4
5
6
7
8
9
10
11

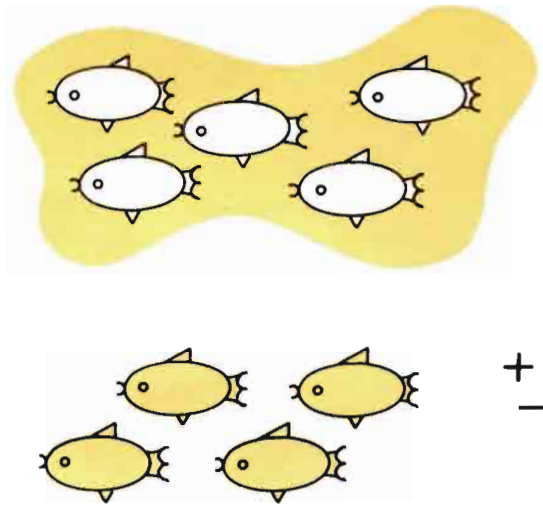

$$\begin{array}{r} 5 \\ +\ 4 \\ \hline \end{array}$$

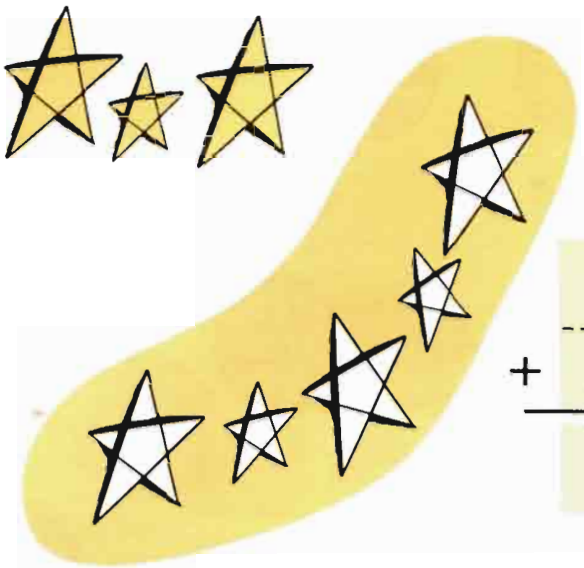

$$\begin{array}{r} 3 \\ +\ 5 \\ \hline \end{array}$$

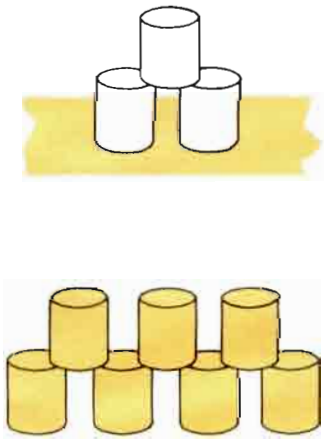

$$\begin{array}{r} 10 \\ -\ 7 \\ \hline \end{array}$$

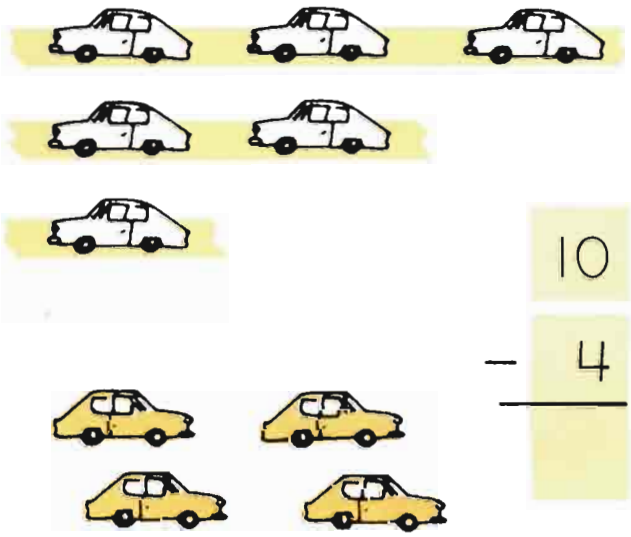

$$\begin{array}{r} 10 \\ -\ 4 \\ \hline \end{array}$$

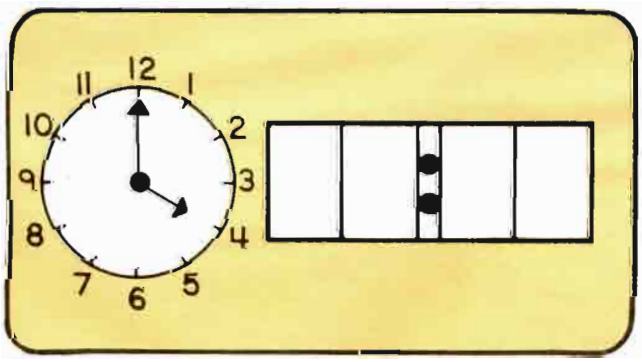

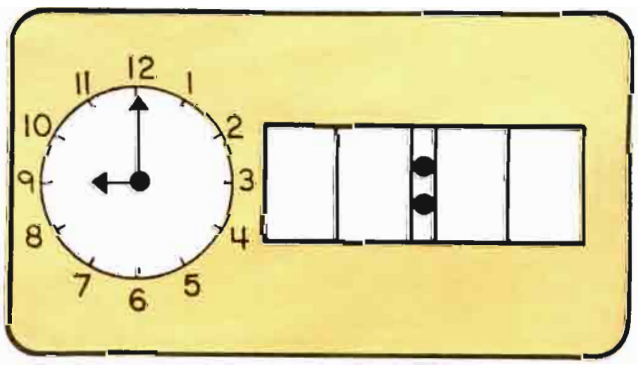

How many ?

¿Cuántos?

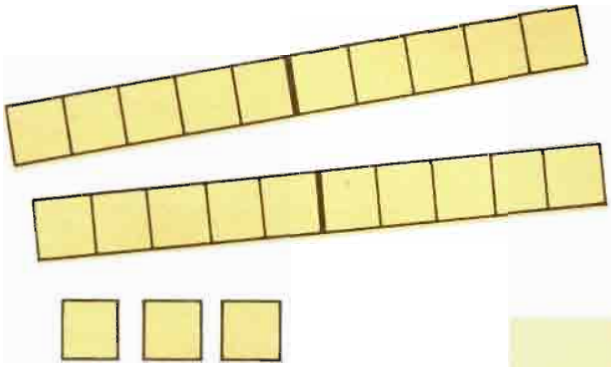

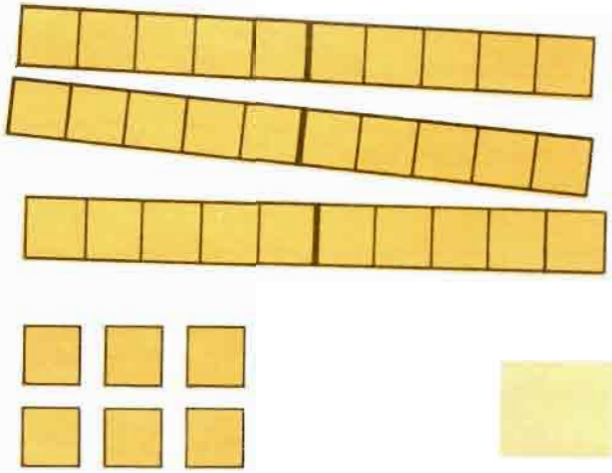

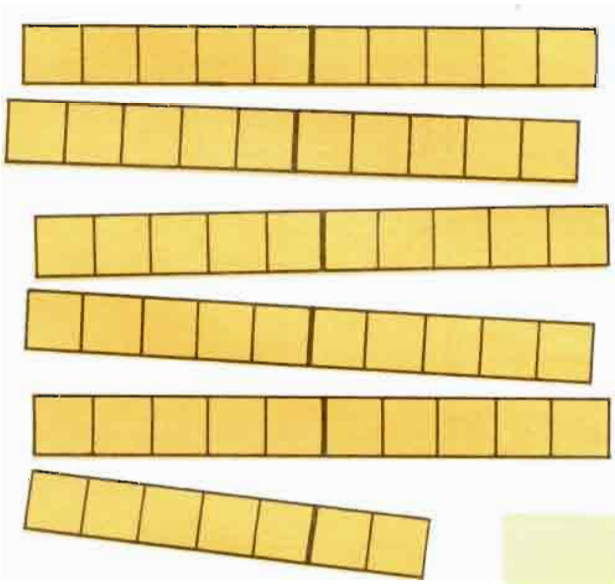

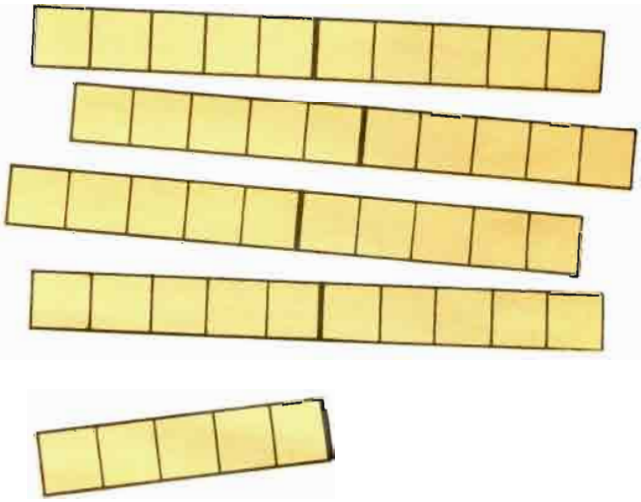

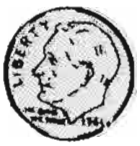

¢

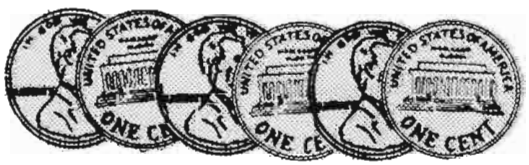

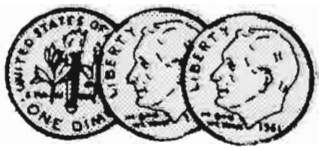

¢

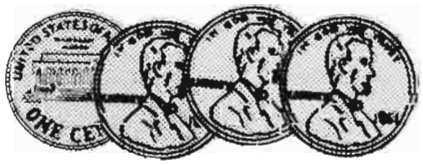

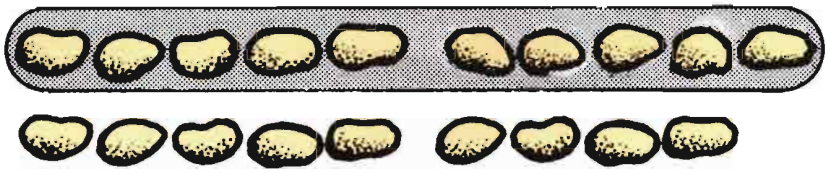

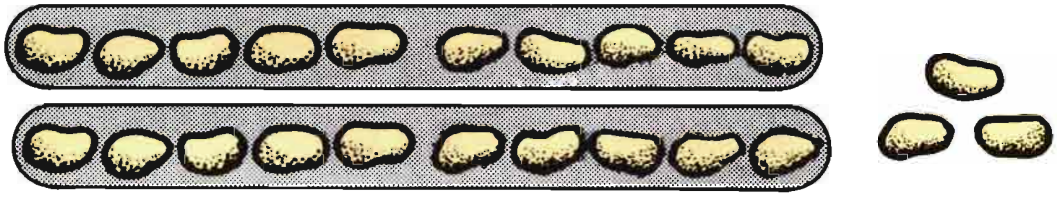

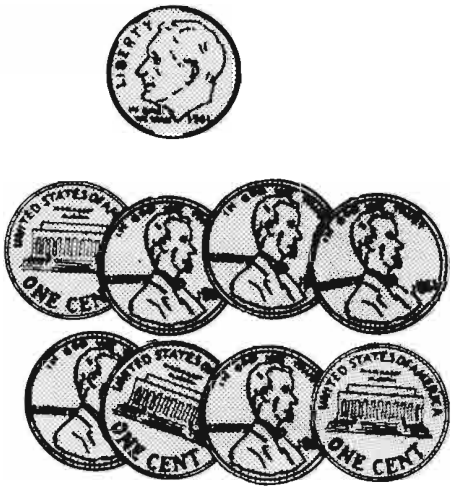

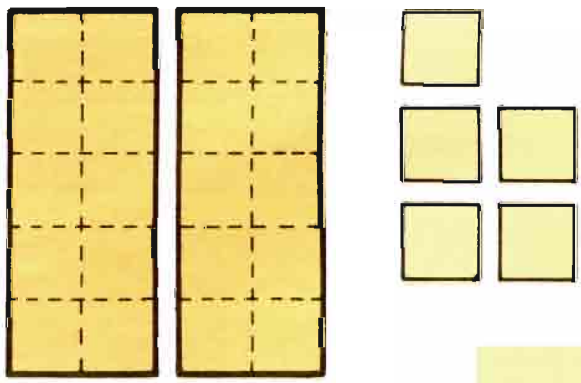

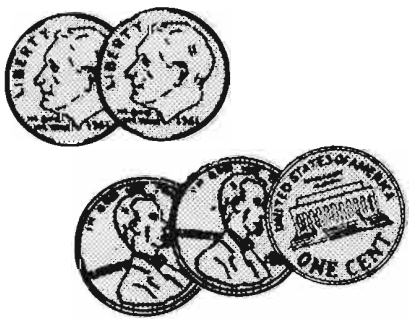

LIBERTY
UNITED STATES OF AMERICA
ONE CENT

¢

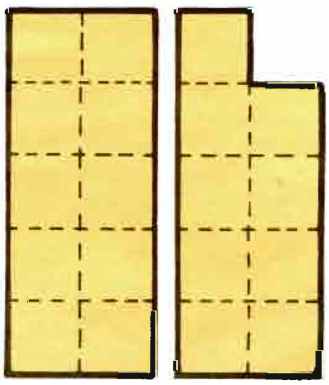

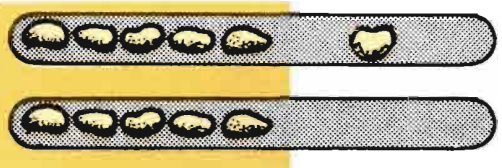

LIBERTY
UNITED STATES OF AMERICA
ONE CENT

¢

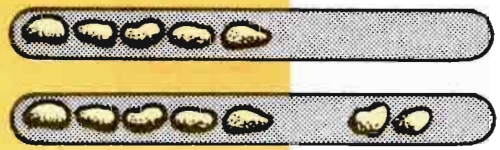

$$\begin{array}{r} 6 \\ +\ 5 \\ \hline \\ \hline \end{array} \qquad \begin{array}{r} 5 \\ +\ 6 \\ \hline \\ \hline \end{array} \qquad \begin{array}{r} 6 \\ +\ 6 \\ \hline \\ \hline \end{array} \qquad \begin{array}{r} 7 \\ +\ 6 \\ \hline \\ \hline \end{array}$$

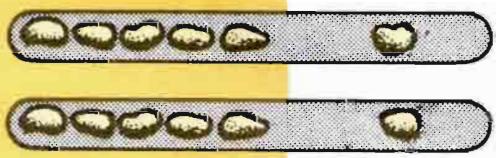

$$\begin{array}{r} \\ +\ \\ \hline \\ \hline \end{array} \qquad \begin{array}{r} 6 \\ +\ 7 \\ \hline \\ \hline \end{array} \qquad \begin{array}{r} 7 \\ +\ 7 \\ \hline \\ \hline \end{array} \qquad \begin{array}{r} 8 \\ +\ 7 \\ \hline \\ \hline \end{array}$$

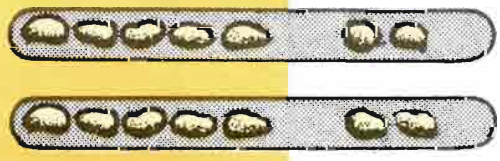

$$\begin{array}{r} \\ +\ \\ \hline \\ \hline \end{array} \qquad \begin{array}{r} 7 \\ +\ 6 \\ \hline \\ \hline \end{array} \qquad \begin{array}{r} 8 \\ +\ 6 \\ \hline \\ \hline \end{array} \qquad \begin{array}{r} 6 \\ +\ 8 \\ \hline \\ \hline \end{array}$$

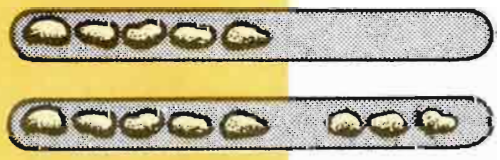

$$\begin{array}{r} \\ +\ \\ \hline \\ \hline \end{array} \qquad \begin{array}{r} 7 \\ +\ 8 \\ \hline \\ \hline \end{array} \qquad \begin{array}{r} 8 \\ +\ 7 \\ \hline \\ \hline \end{array} \qquad \begin{array}{r} 9 \\ +\ 7 \\ \hline \\ \hline \end{array}$$

$$\begin{array}{r} \\ +\ \\ \hline \\ \hline \end{array} \qquad \begin{array}{r} 5 \\ +\ 9 \\ \hline \\ \hline \end{array} \qquad \begin{array}{r} 6 \\ +\ 9 \\ \hline \\ \hline \end{array} \qquad \begin{array}{r} 9 \\ +\ 6 \\ \hline \\ \hline \end{array}$$

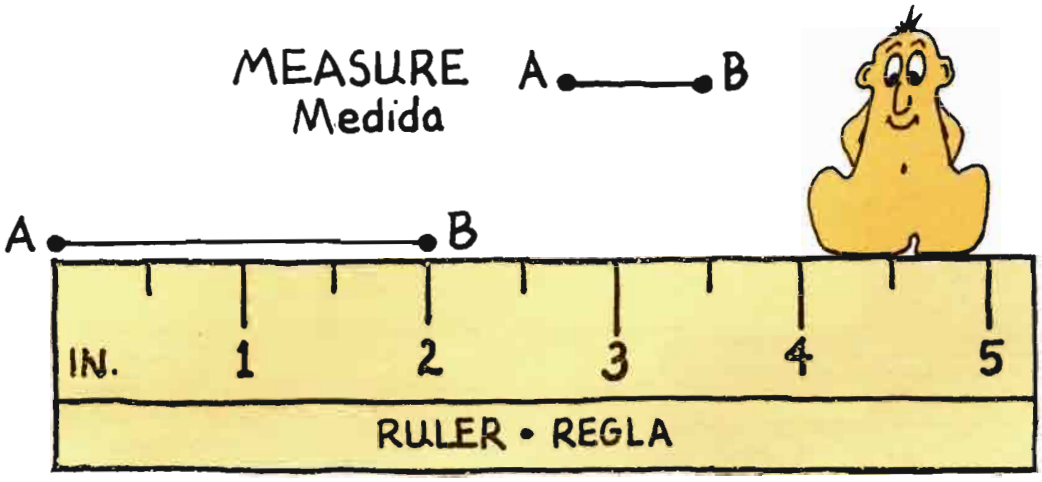

MEASURE A B
Medida

A B - - - - - - - INCHES
pulgadas

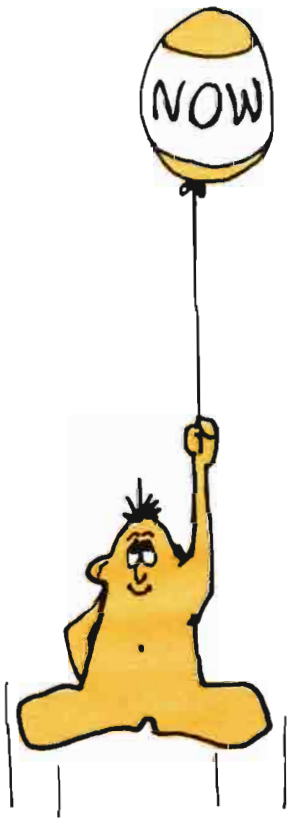

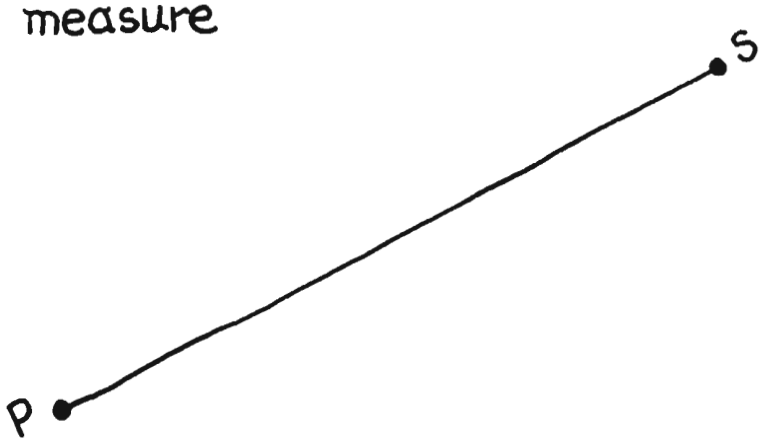

MEDIDA P S
measure

P S - - - - - - PULGADAS
inches

¡ MIDIENDO MAS !

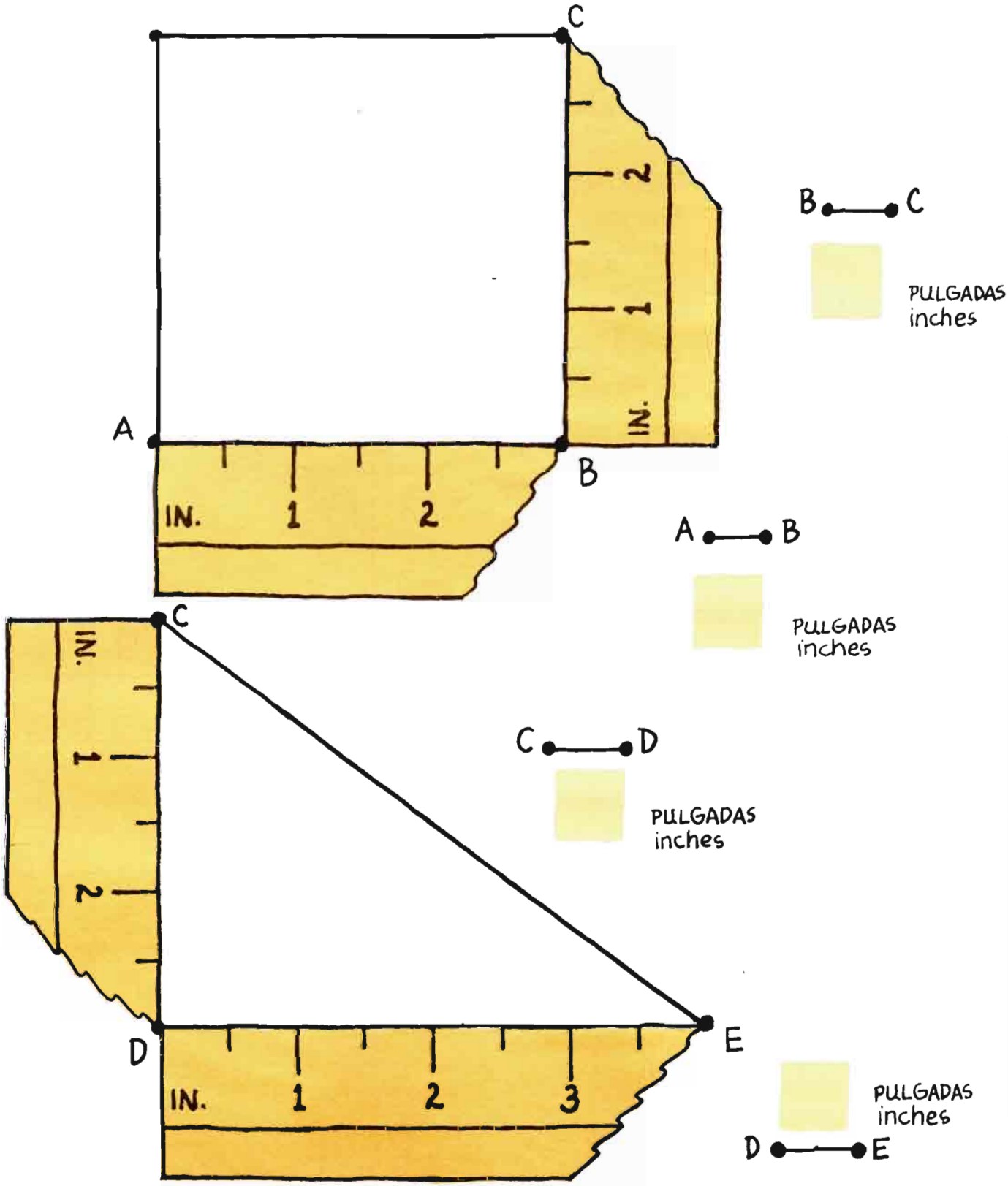

More measuring !

Can you follow the rules?

¿Puede usted seguir las reglas?

−2 →	
5	3
9	
2	

+3 →	
4	
1	
3	

−4 →	
8	
10	
	1

+5 →	
5	
	5
7	

Can you follow the rules?

¿Puede usted seguir las reglas?

+2 →	
5	7
1	
8	
9	

−1 →	
4	3
8	
1	
10	

+4 →	
2	6
5	
	7
8	

−3 →	
7	
10	
4	
	2

Please make up your own rules. — Can you follow them?

Favor de hacer sus propias reglas. — ¿Las puede usted seguir?

→	
5	
8	
13	

→	
6	
10	
	5

→	
7	
	8
9	

→	
	10
	6
	12

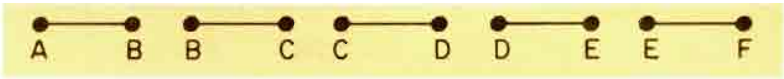

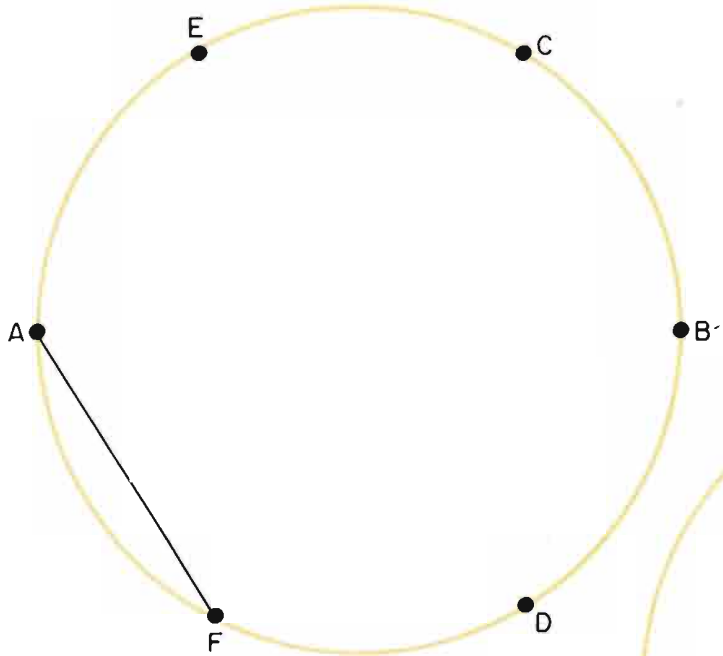

In each circle, please draw these lines: En cada círculo, favor de hacer estas lineas:

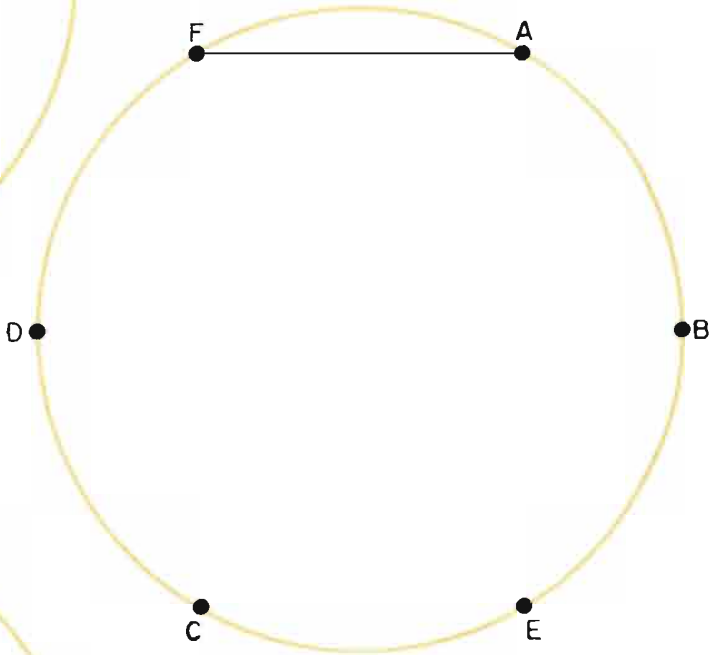

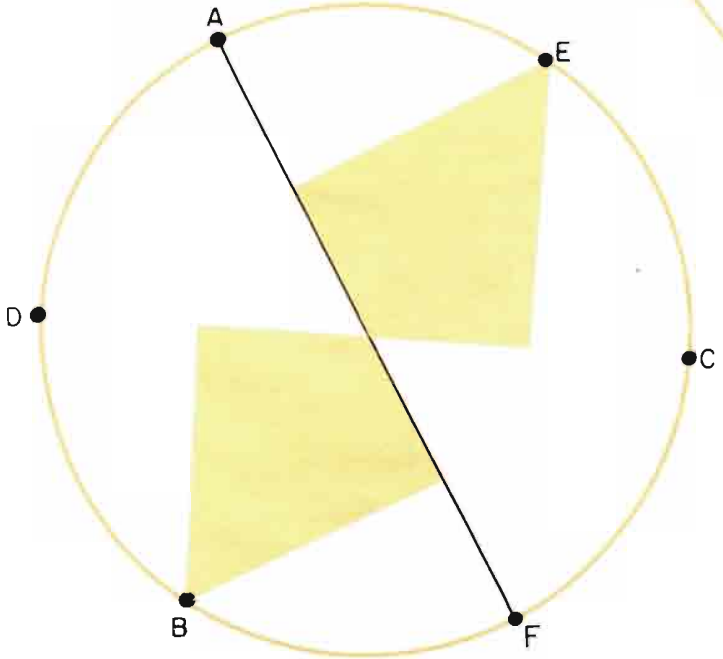

Please color in
all triangles you make.

Favor de pintar de color
los tríangulos que haga.

In the diagram below, please color these boxes:

En el diagrama de abajo, favor de pintar de color estos cuadros.

2 4 6 8 10 12 14 16 18

1	2	3	4	5
6	7	8	9	10
11	12	13	14	15

1	2	3	4	5	6
7	8	9	10	11	12
13	14	15	16	17	18

In the diagram below, please color these boxes:

En el diagrama de abajo, favor de pintar de color estos cuadros.

3 6 9 12 15 18 21 24 27 30

1	2	3	4	5	6	7	8	9	10
11	12	13	14	15	16	17	18	19	20
21	22	23	24	25	26	27	28	29	30

Please fill in the missing numbers. Then color these boxes:

Favor de llenar los numeros que faltan. Después pinte de color estos cuadros.

5 15 25 10 20 30 9 18 27 11 22

1	2		4		6	7		9	
11	12		14		16	17		19	
21	22		24		26	27		29	

ABOVE..... BELOW..... and BETWEEN

3 above
4 between
2 below
+
9 all together

ARRIBA..... ABAJO..... y.... EN MEDIO

4
4
4
+

3 arriba
3 en medio
3 abajo
+
todos juntos

5
5
3
+

2
3
5
+

3
3
4
+

ABOVE ---- BELOW ---- and BETWEEN

ARRIBA ---- ABAJO ---- y --- EN MEDIO

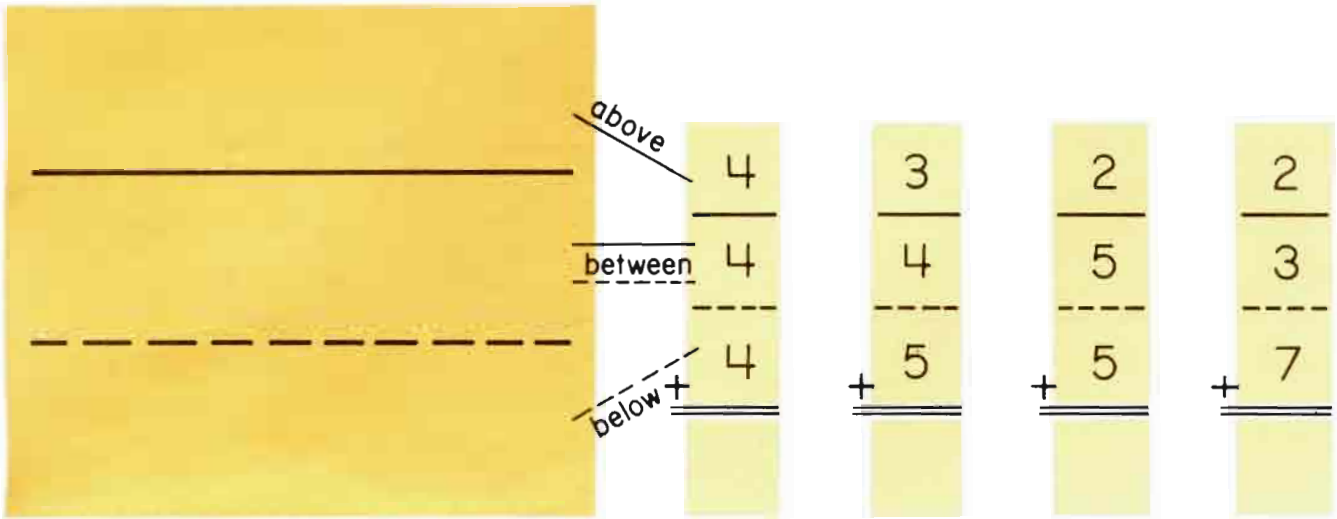

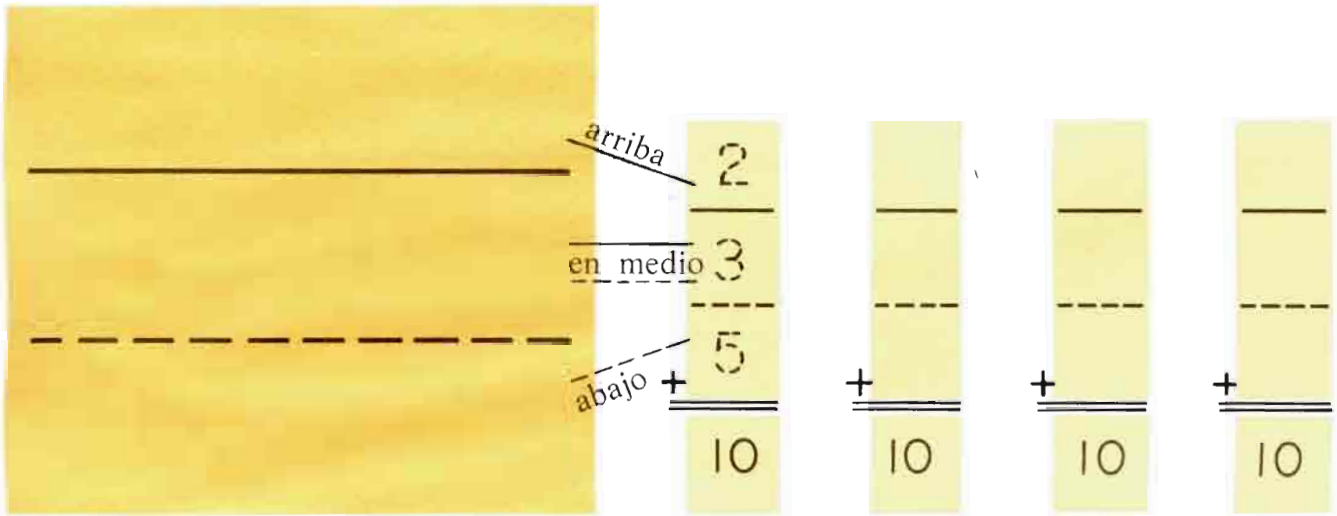

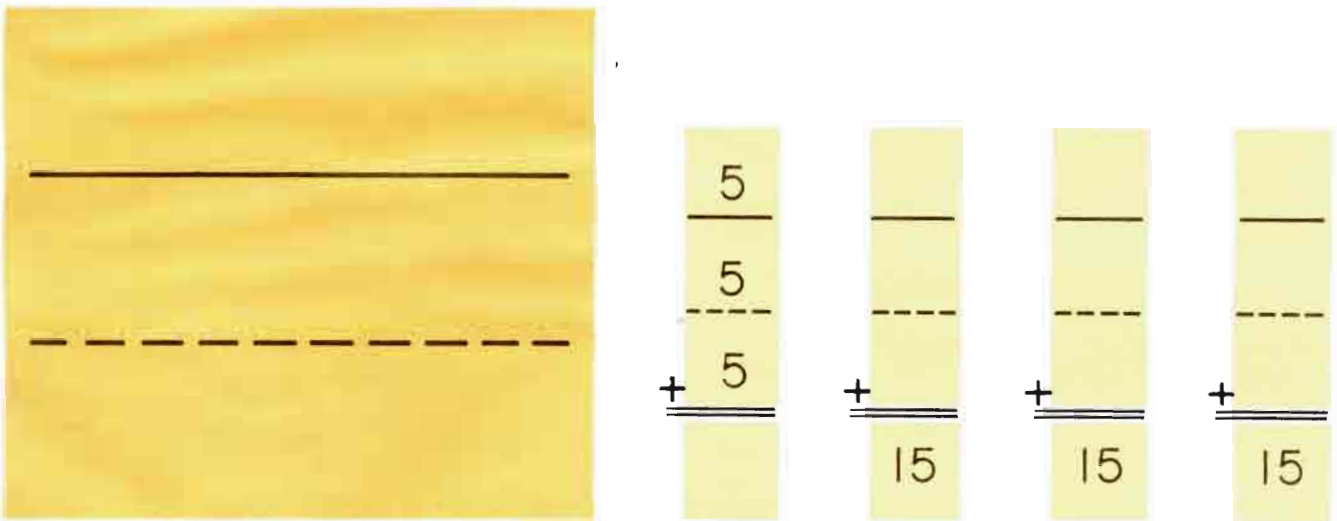

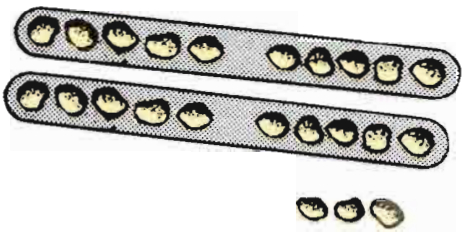

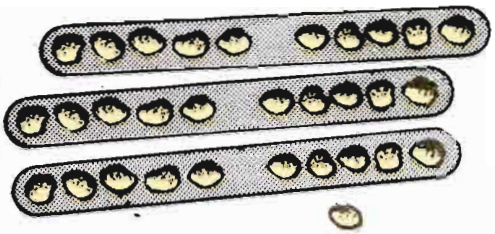

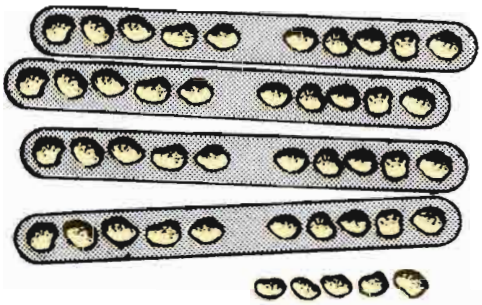

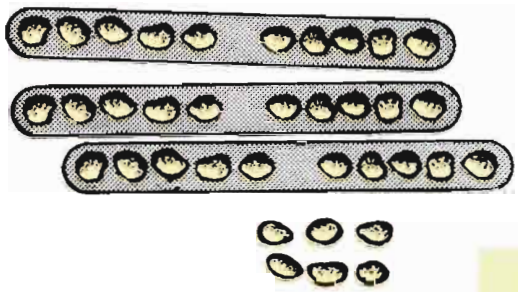

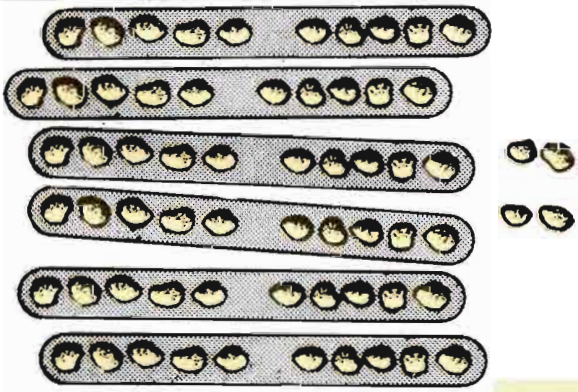

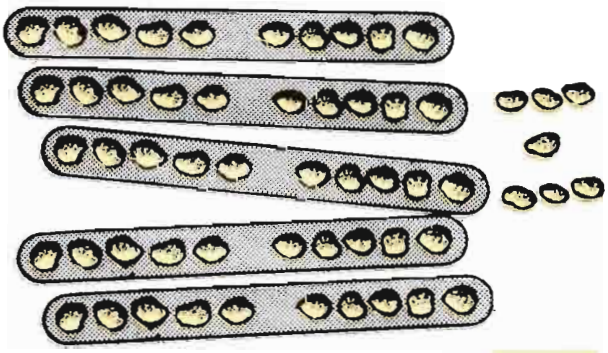

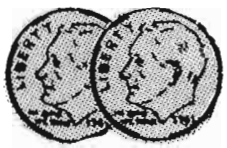

¢

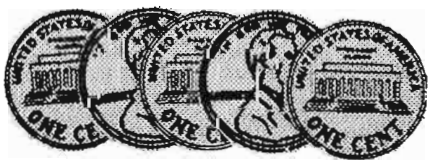

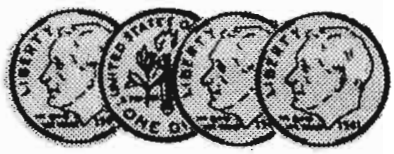

¢

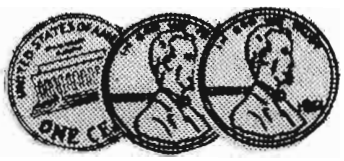

Related examples

Ejemplo relacionados

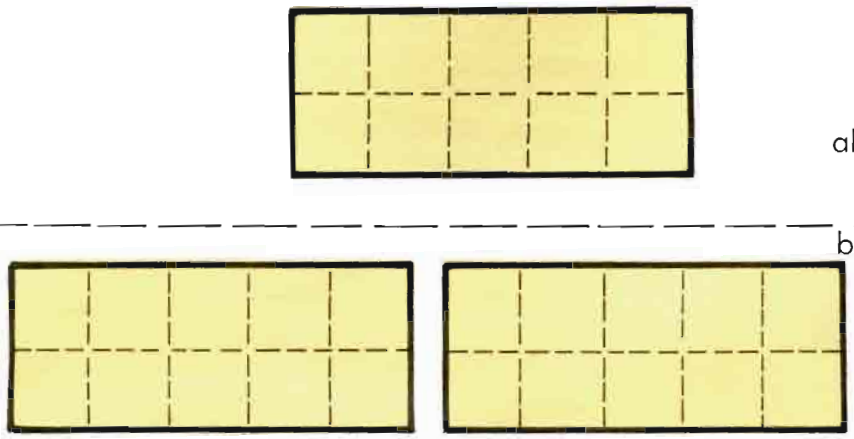

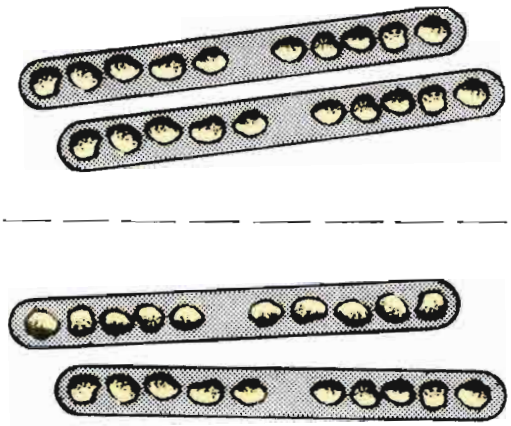

above 10

below + 20

Total

20

+ 10

arriba

abajo +

Total

10

+ 30

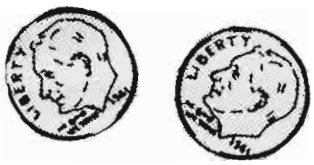

¢

+ ¢

¢

25¢

+ 25¢

¢

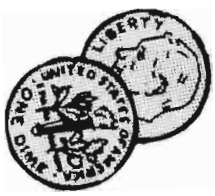

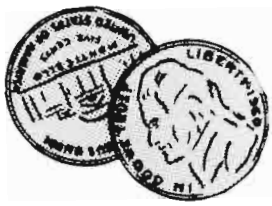

Related examples

Ejemplo relacionados

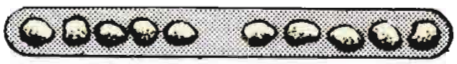

above

below

+

Total

11	
+ 15	

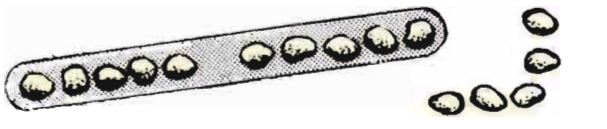

arriba

abajo

+

Total

11	
+ 16	

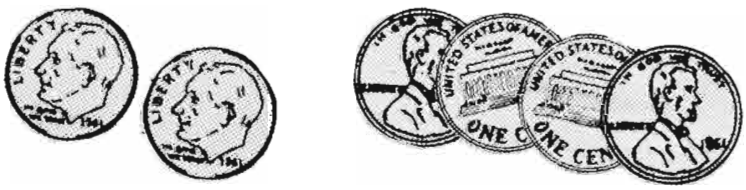

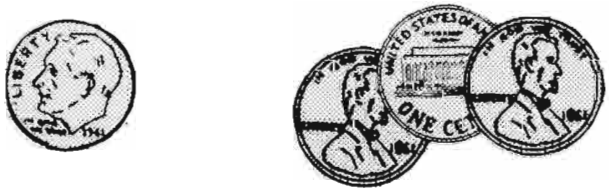

¢	25 ¢
+ ¢	+ 12 ¢
¢	¢

Related examples

Ejemplo relacionados

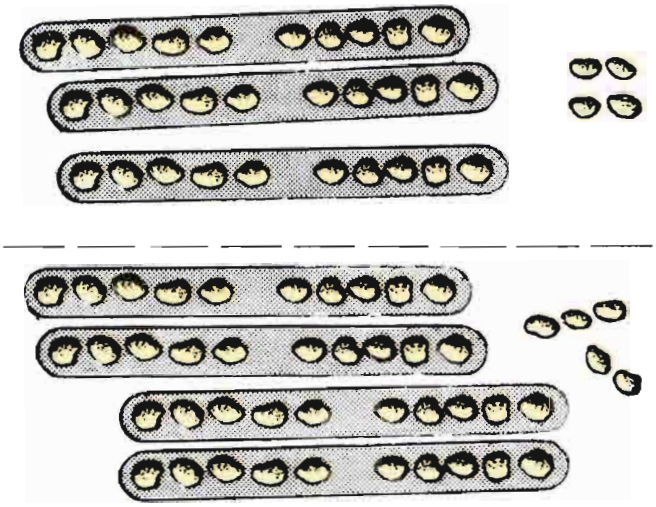

above

below

+

Total

35

45

+

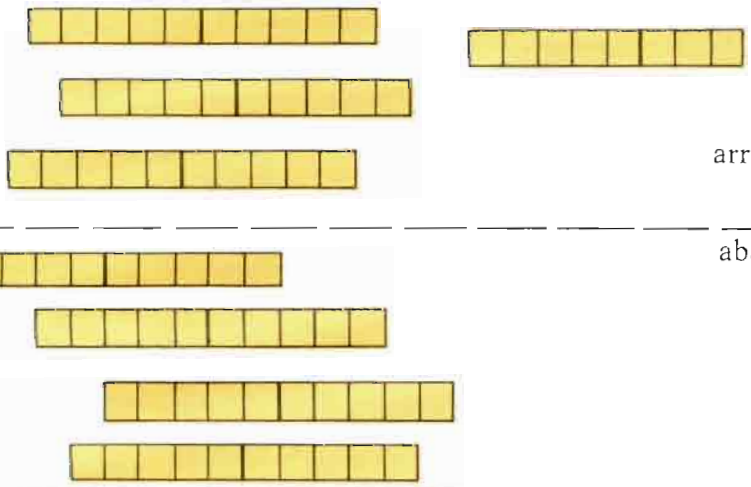

arriba

abajo

+

Total

38

42

+

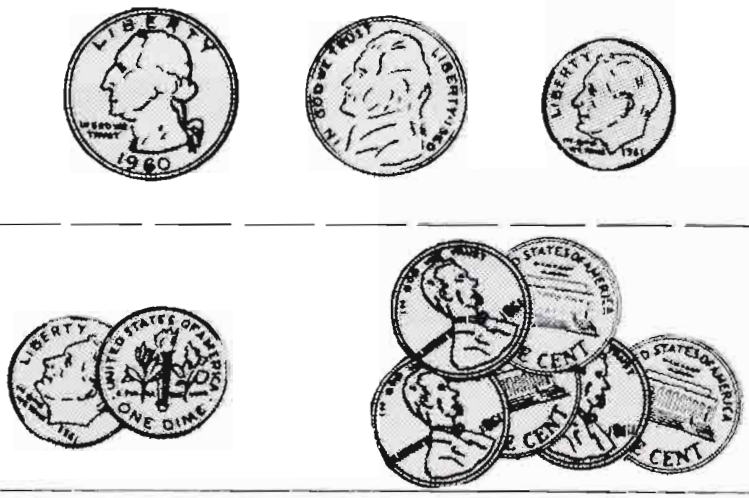

¢

¢

+

¢

44¢

26¢

+

¢

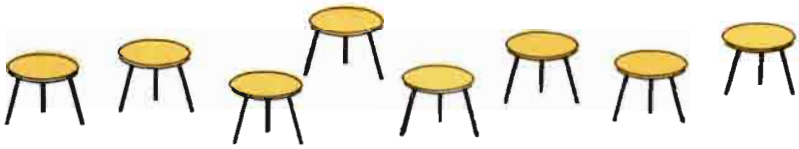

stools banquillos	1	2	3	4	5	6	7	8
legs patas	3							

2-

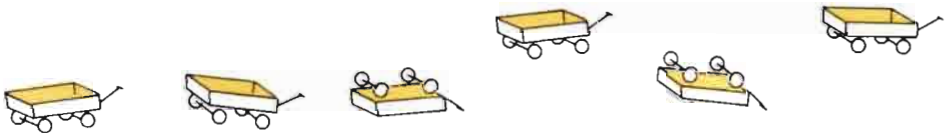

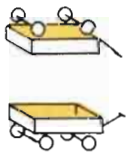

letter words:
palabras de dos letras:

"If it is to be on, it is OK."

words palabras	1	2	3	4	5	6	7	8	9
letters letras									

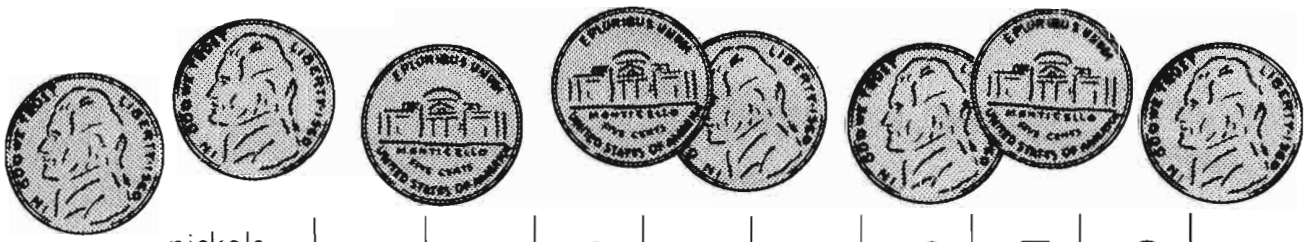

wagons carros	1	2	3	4	5	6	7	8
wheels ruedas								

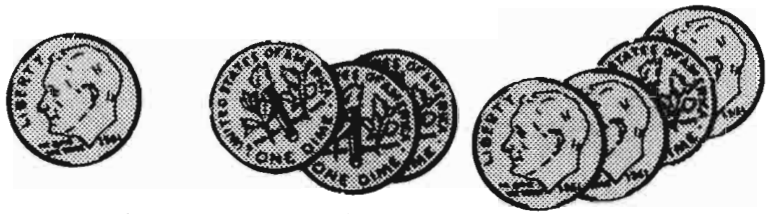

nickels cincos	1	2	3	4	5	6	7	8
cents centavos	5 ¢	¢	¢	¢	¢	¢	¢	¢

dimes dieces	1	2	3	4	5	6	7	8
cents centavos	¢	¢	¢	¢	¢	¢	¢	¢

Venta ! !

Tabletas de papel 9¢ cada una.

Sale!!

Pads of paper 9¢ each.

pads tabletas	1	2	3	4	5	6	7	8	9
cost costo	¢	¢	¢	¢	¢	¢	¢	¢	¢

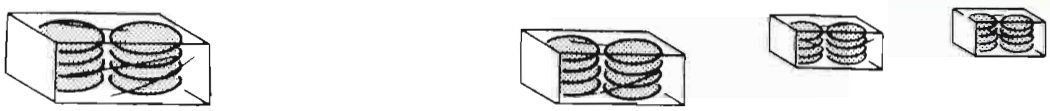

There are 8 cookies in each of these packages.
Hay 8 galletas en cada uno de estos paquetes.

packages paquetes	1	2	3	4	5	6	7	8
cookies galletas								

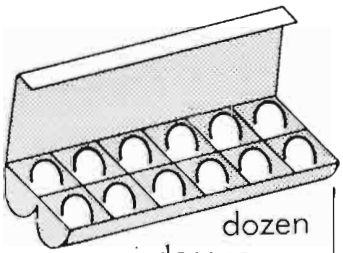

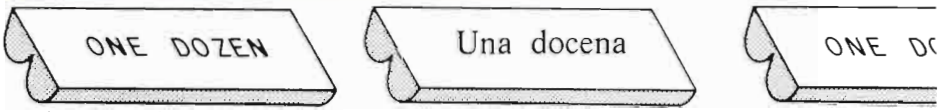

There are 12 eggs in 1 dozen.
Hay 12 huevos en una docena.

dozen docena	1	2	3	4	5	6	7	8
eggs huevos								

Related examples

Ejemplo relacionados

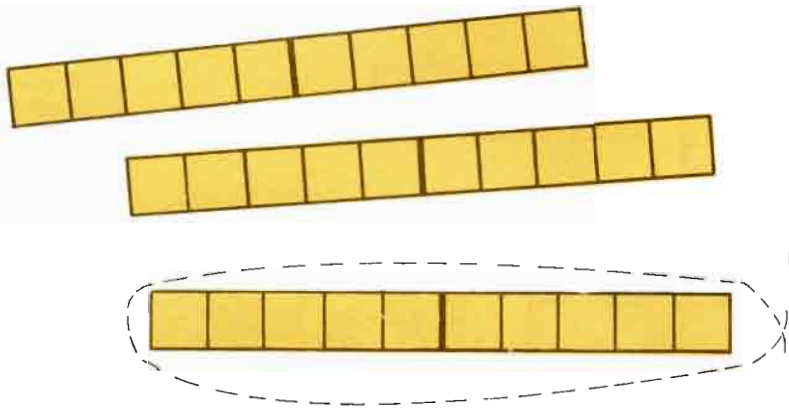

Total

30

−

Left

− 20

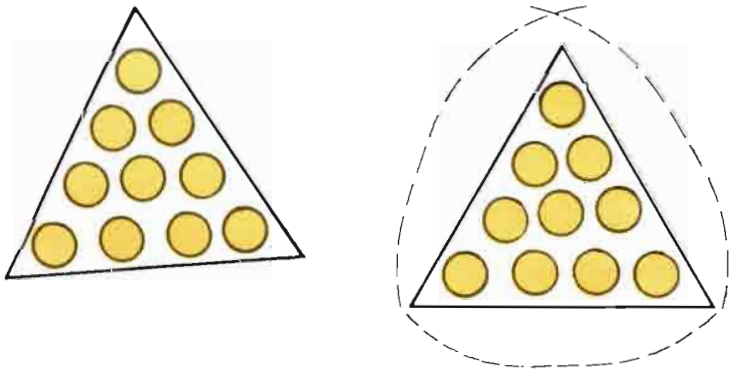

Total

10

−

quedan

− 10

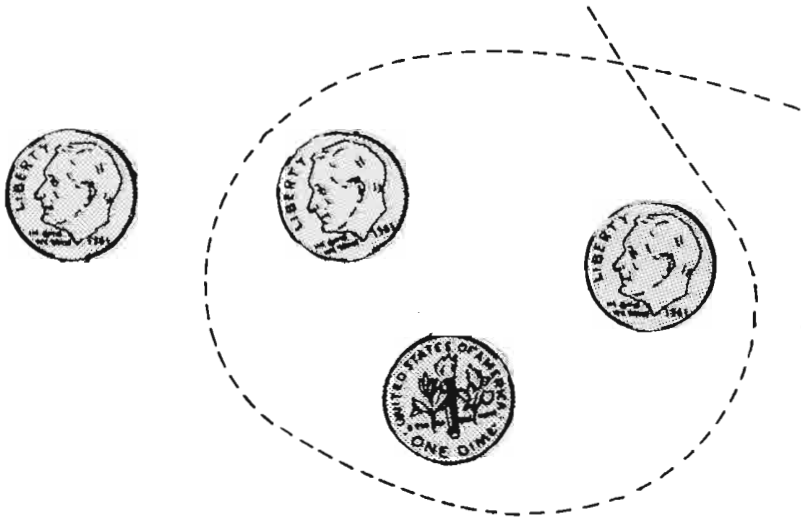

¢

40¢

− ¢

− 10 ¢

¢

¢

Related examples

Ejemplo relacionados

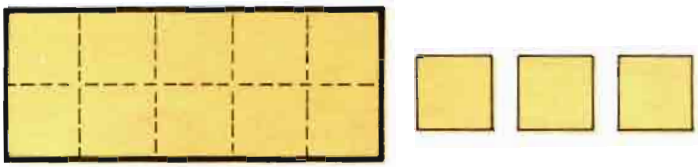

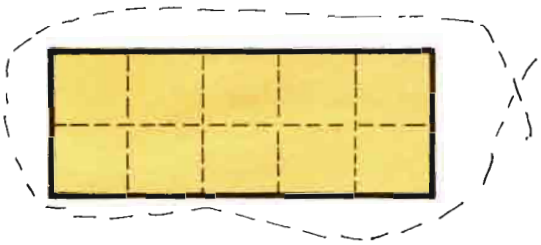

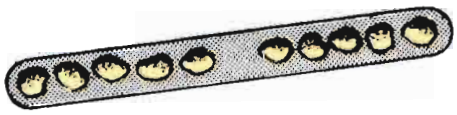

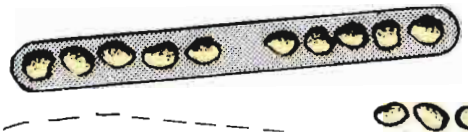

Total

Left

	23
−	− 11

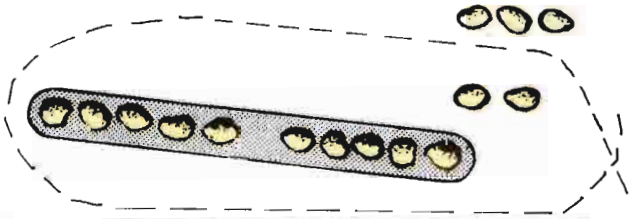

Total

quedan

	35
−	− 15

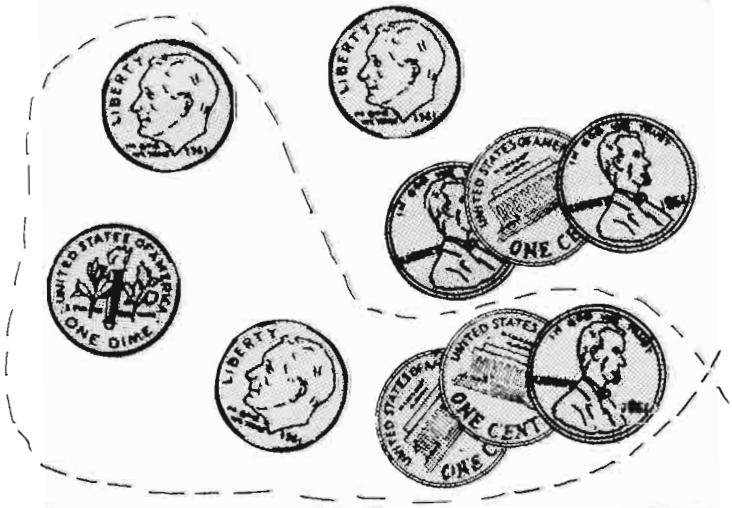

¢	46¢
− ¢	− 23¢
¢	¢

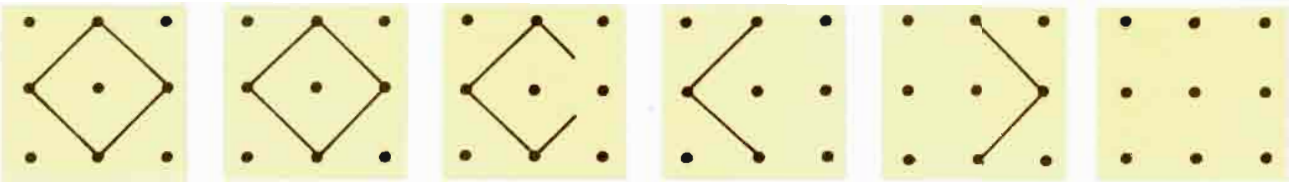

Please follow the patterns.

Favor de seguir la muestra.

1	2	3	4	5	6	7	8	9	10
11	12	13	14	15	16	17	18	19	20

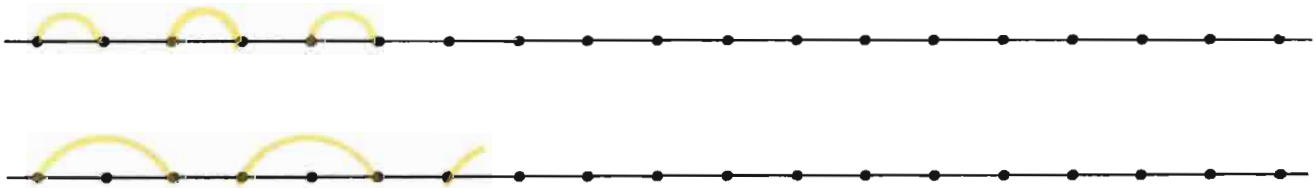

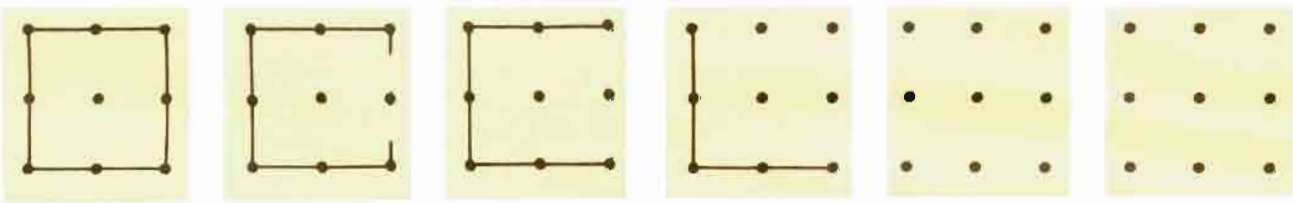

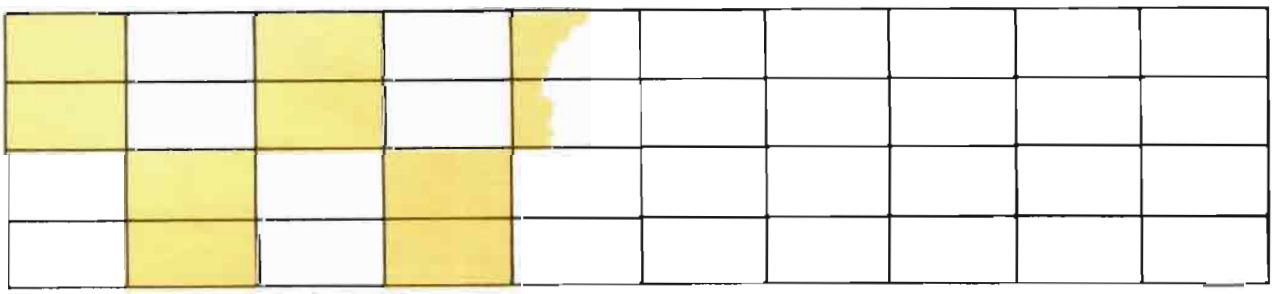

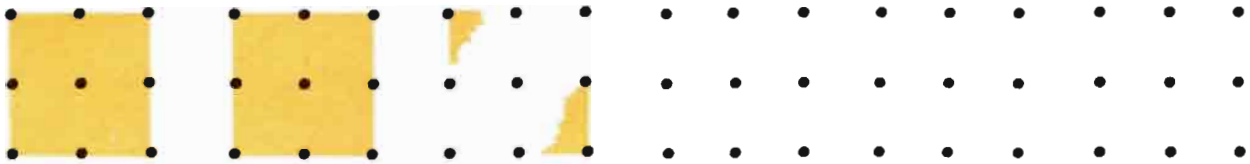

Please follow the patterns.

Favor de seguir la muestra.

1	2	3	4	5	6	7	8	9	10
11	12	13	14	15	16	17	18	19	20

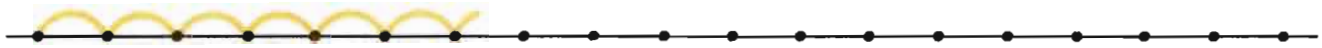

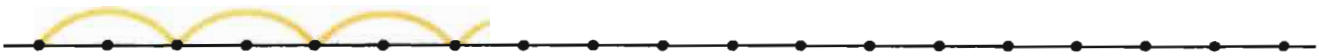

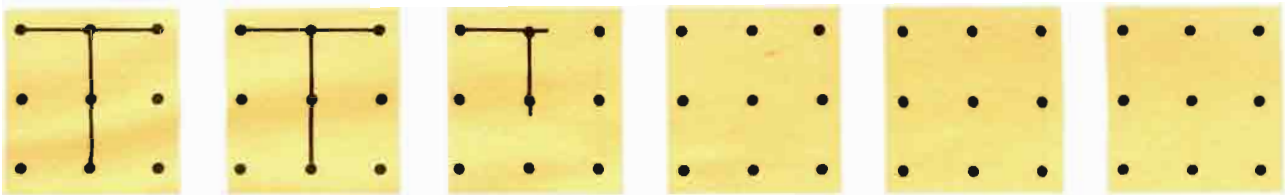

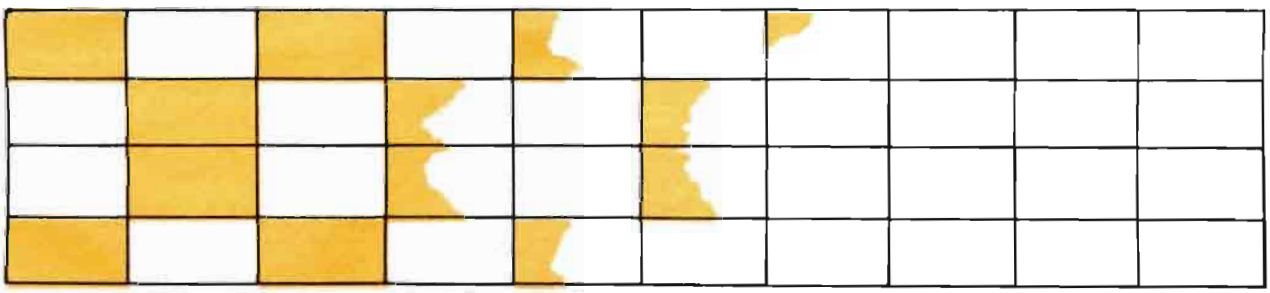

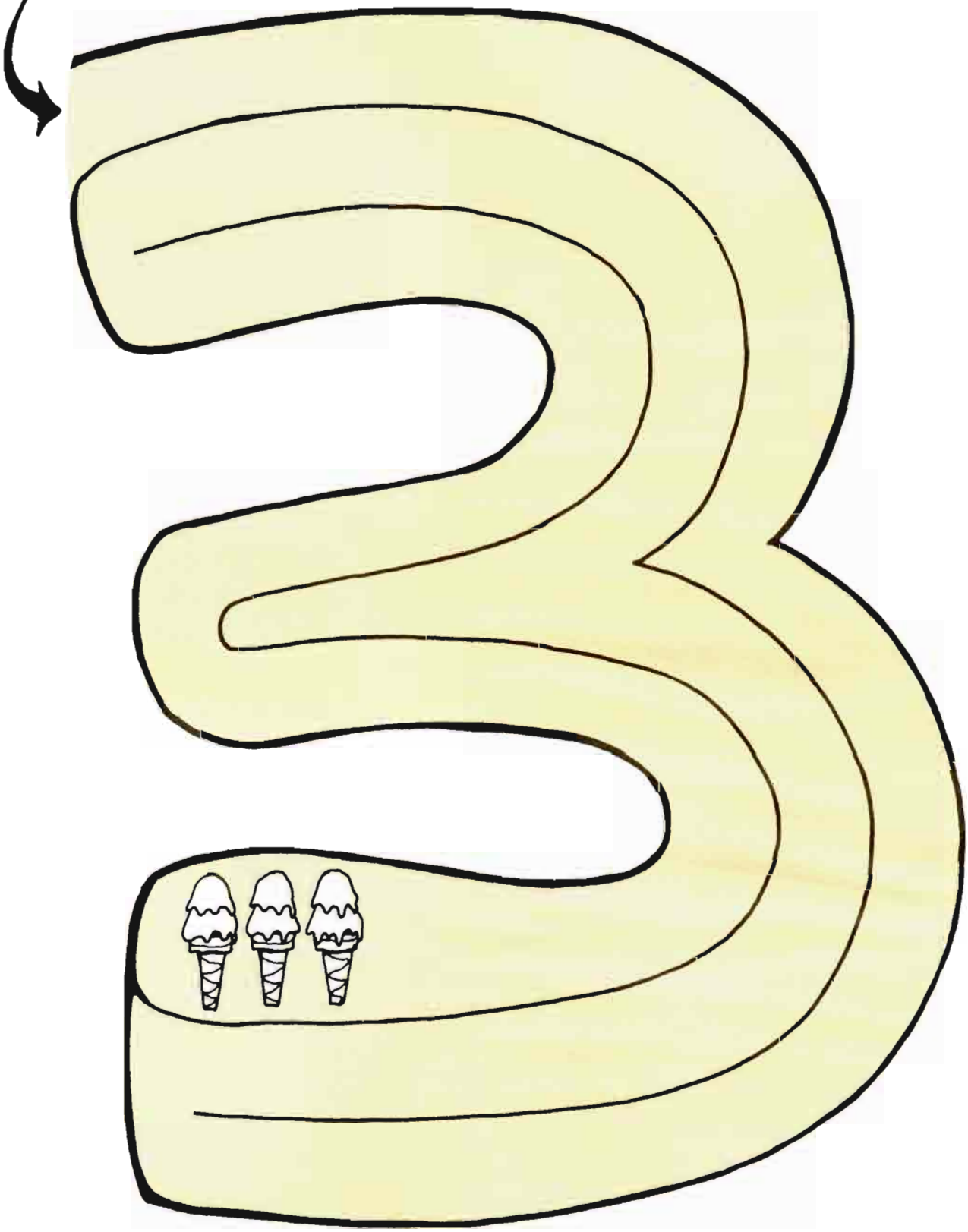

FIND THE 3 ICE CREAM CONES
encuentre los 3 helados

1 2 3 4 5 6 7 8 9 10 11 12 13 14

How many beans on each stick?

¿Cuántos frijoles hay en cada palo?

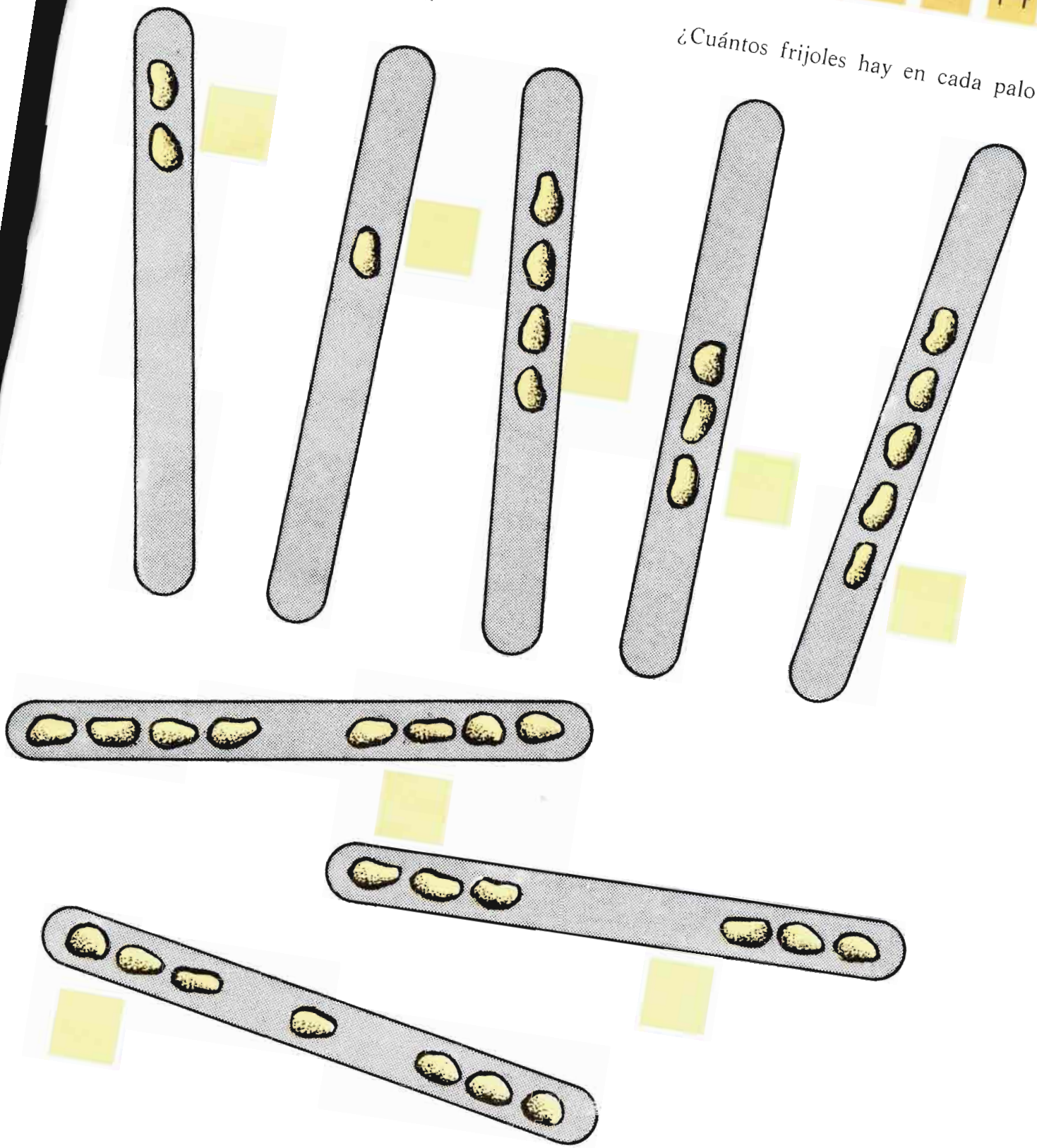

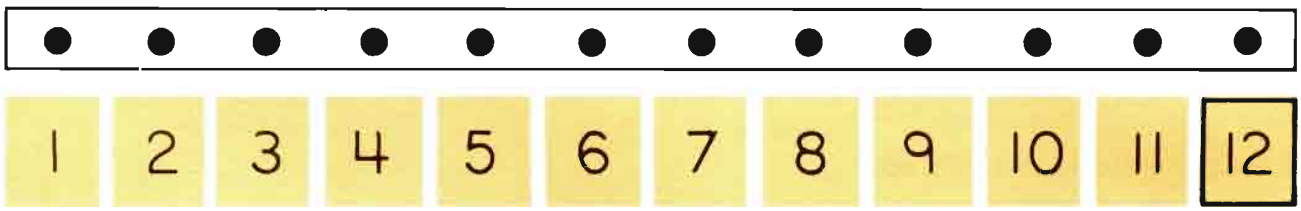

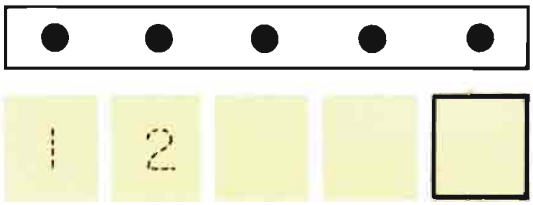

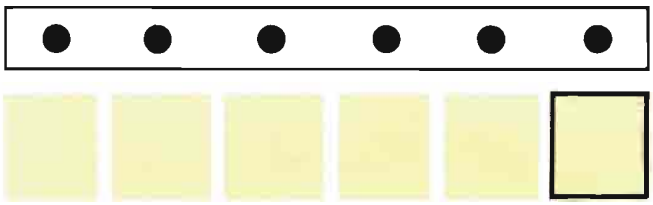

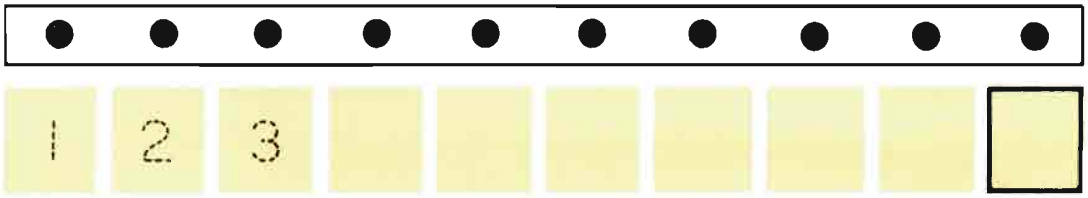

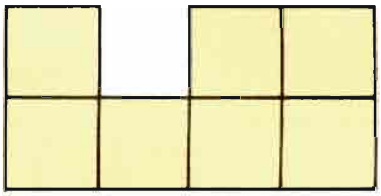

5 6 7 8

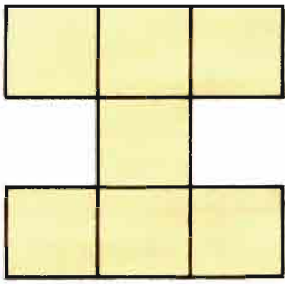

5 6 7 8

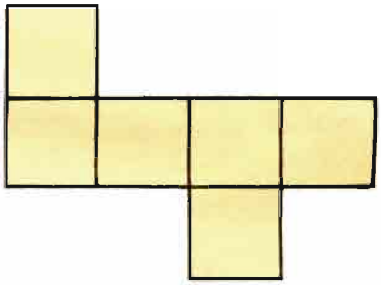

5 6 7 8

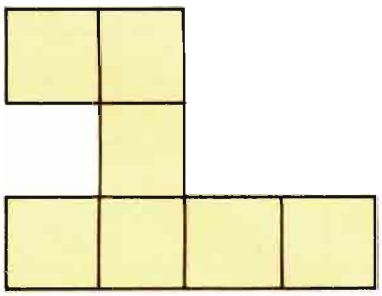

5 6 7 8

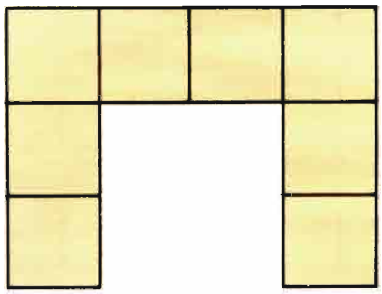

5 6 7 8

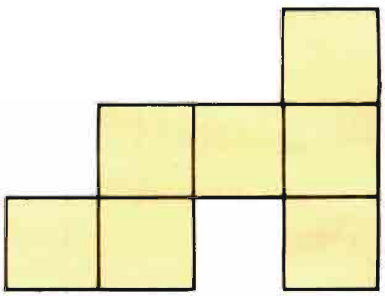

5 6 7 8

3 4 5 6 7 8 9 10 11 12 13 14 15 16

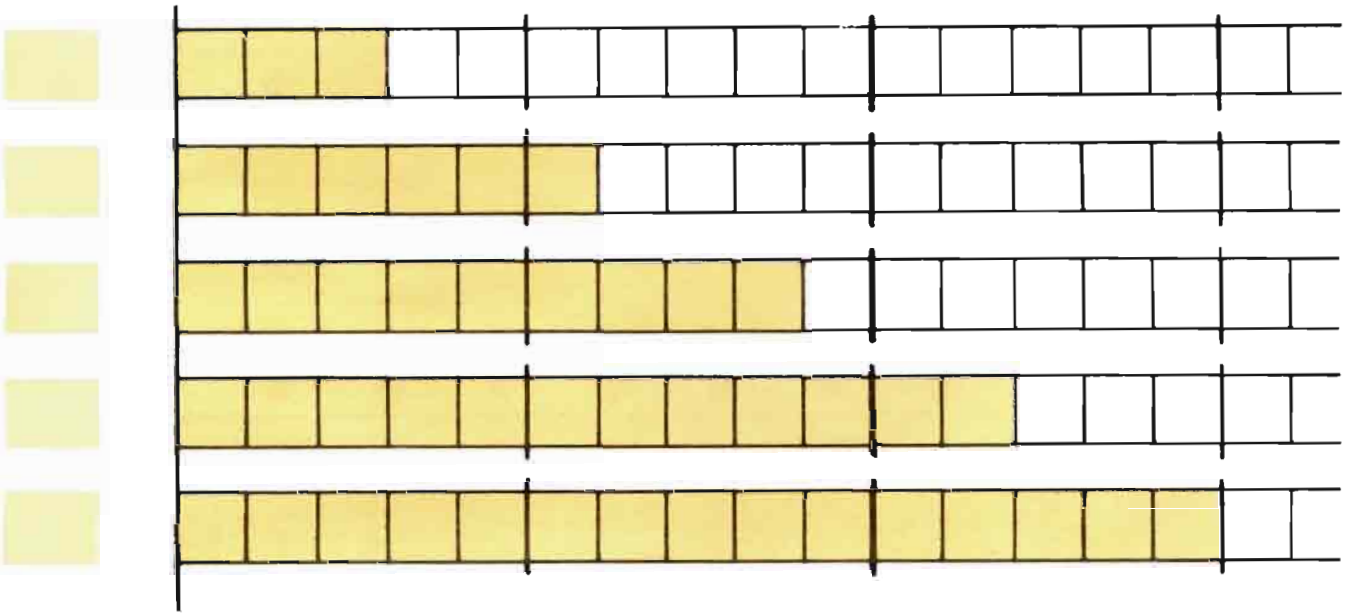

How many blocks are colored?

¿Cuántos bloques están pintados de color?

Please color the number of blocks given.

Favor de pintar de color el número de bloques dados.

6

8

10

12

14

16

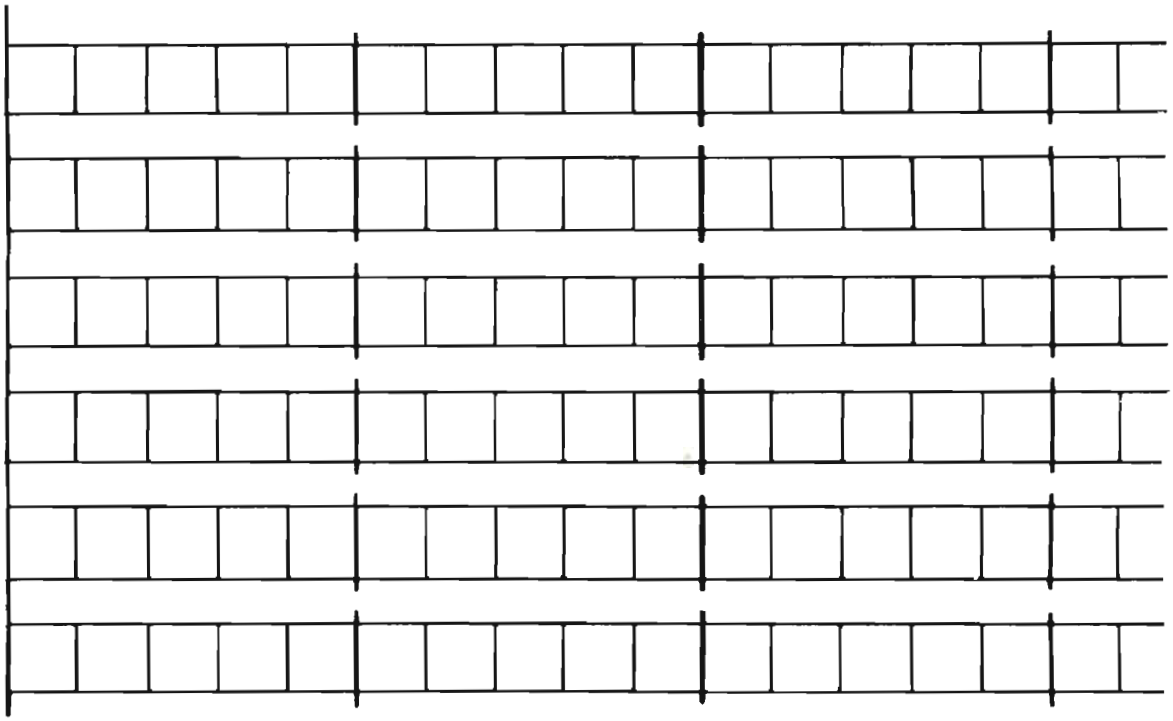

Find the Numbers

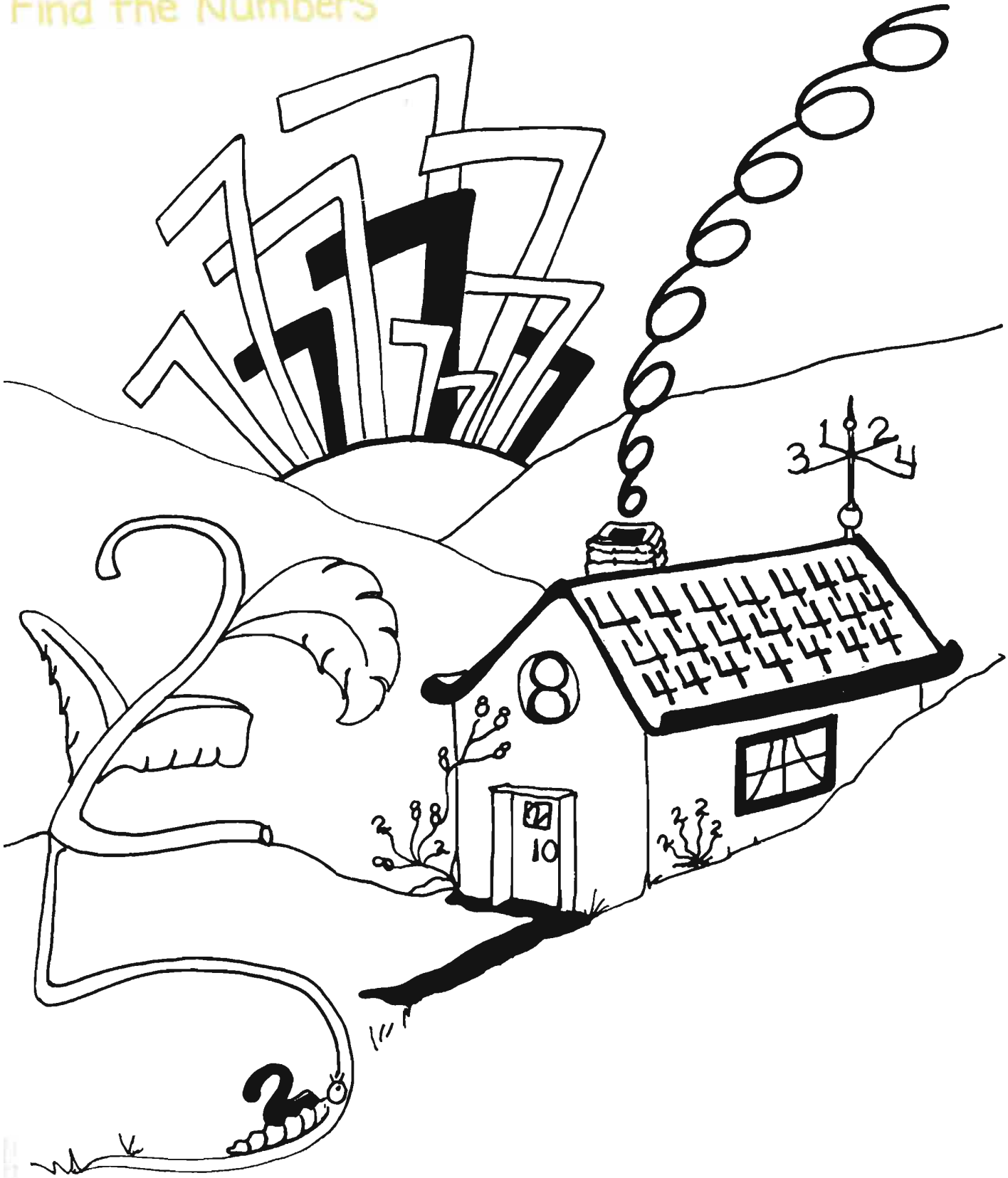

CONTANDO EN MI CLASE

counting in my classroom

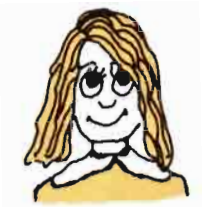

GIRLS
niñas

_____

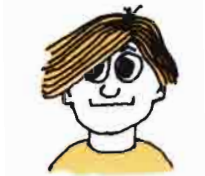

BOYS
niños

_____

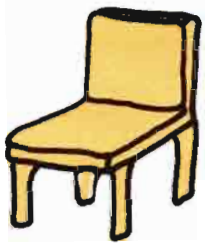

CHAIRS
sillas

_____

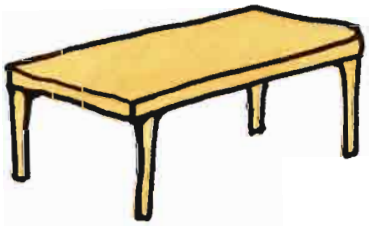

TABLES
mesas

_____

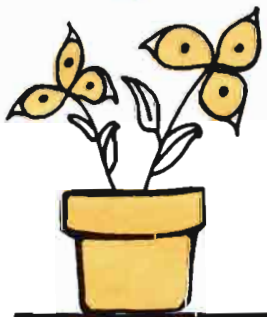

PLANTS
plantas

_____

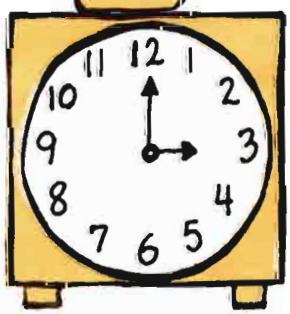

CLOCKS
relojes

_____

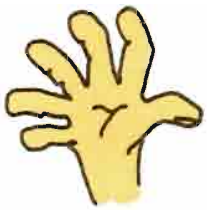

ABOUT ME

Acerca de mí

¿CUÁNTOS DEDOS TENGO?
How many fingers do I have? _____

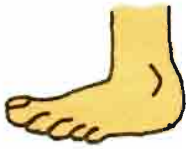

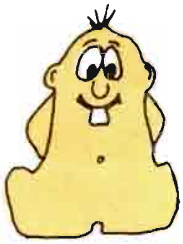

HOW MANY TOES?
¿Cuántos dedos del pie? _____

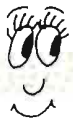

¿CUÁNTOS DIENTES?
How many teeth? _____

HOW MANY FRECKLES?
¿Cuántas pecas? _____

¿CUÁNTOS NOMBRES?
How many names? _____

DRAW HOW BIG YOUR SMILE IS!
¡Dibuje que tan grande es su sonrisa!

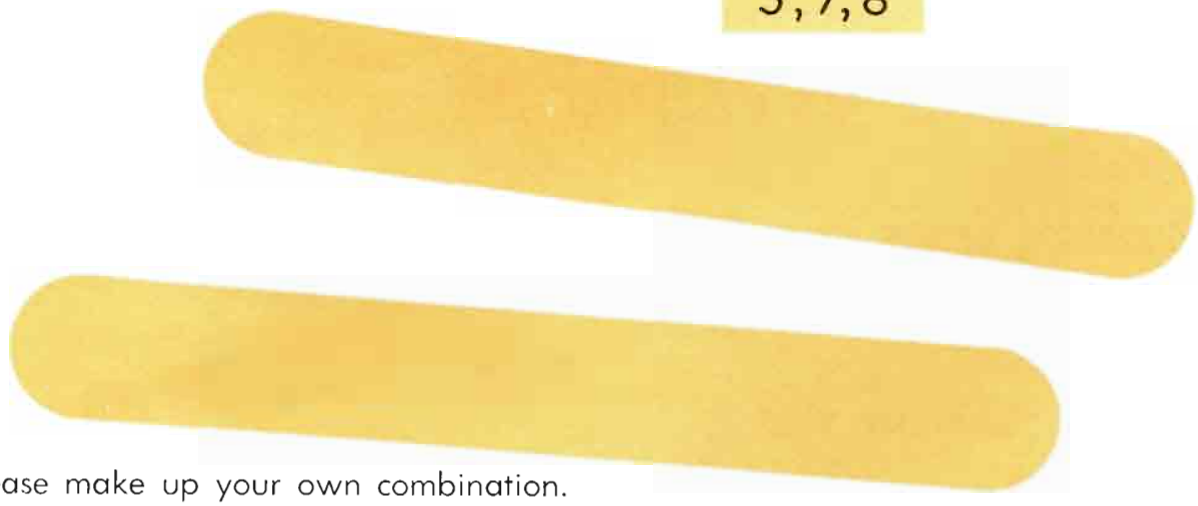

5, 7, 8

Please make up your own combination.

Favor de hacer sus propias combinaciones.

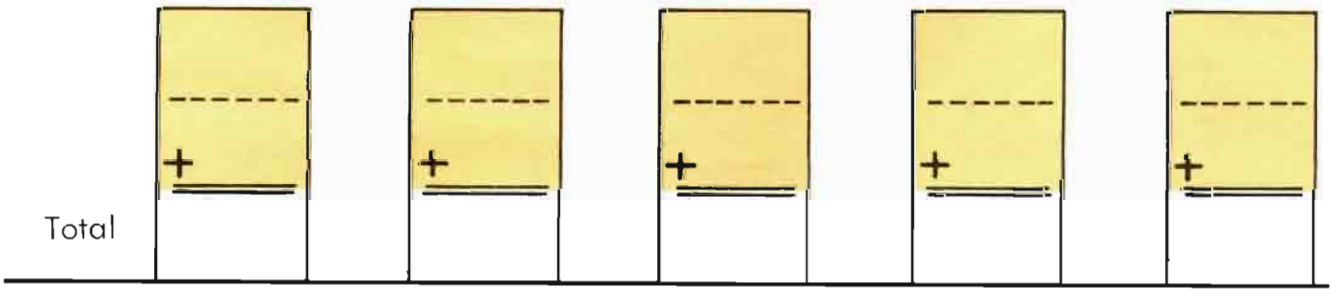

4, 6, 9

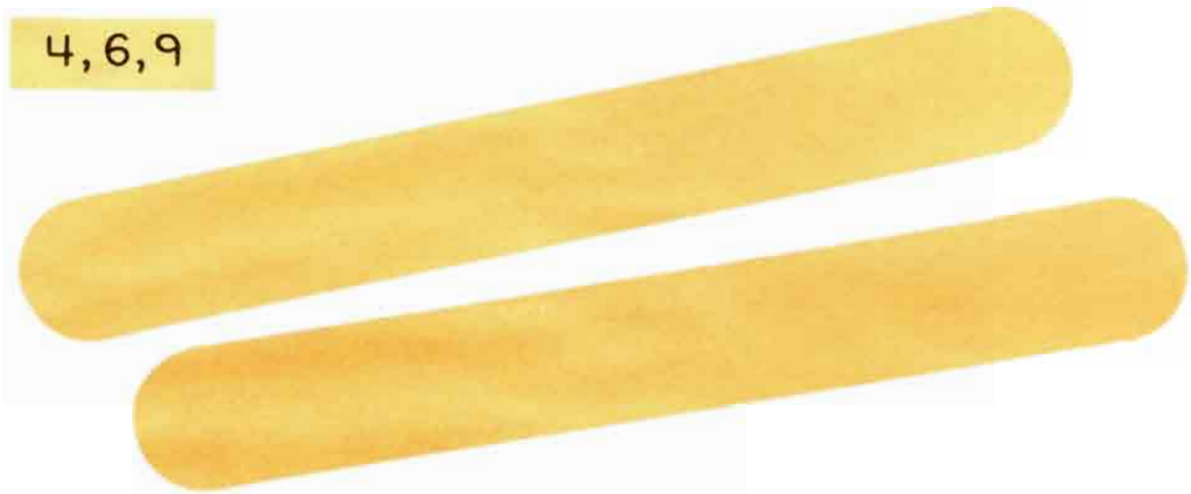

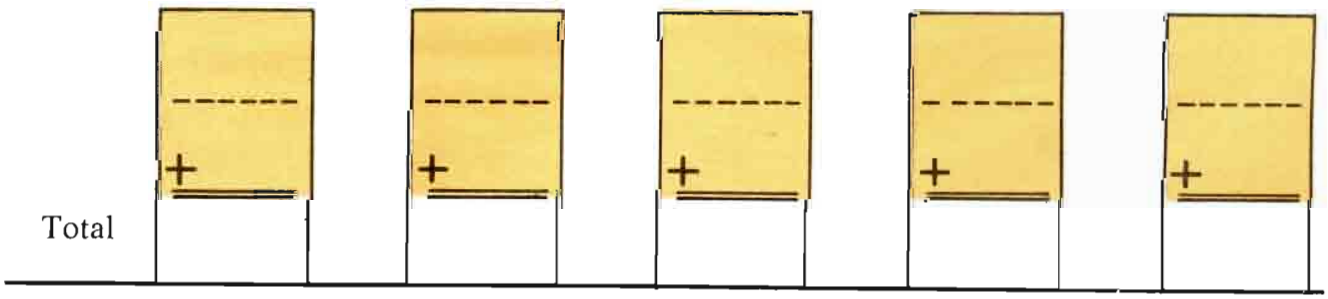

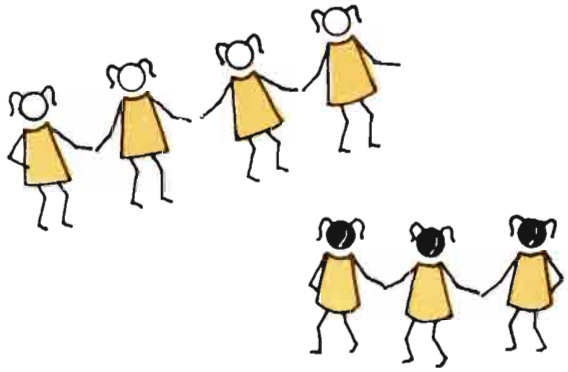

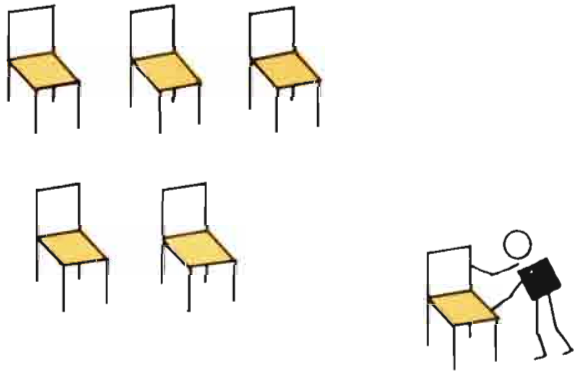

$4 + 3 = \square$

plus equals

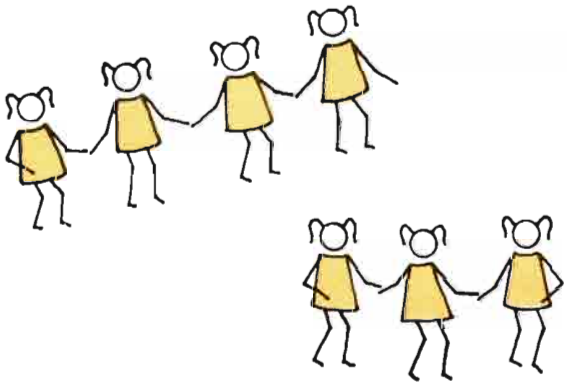

$5 + 1 = \square$

más son

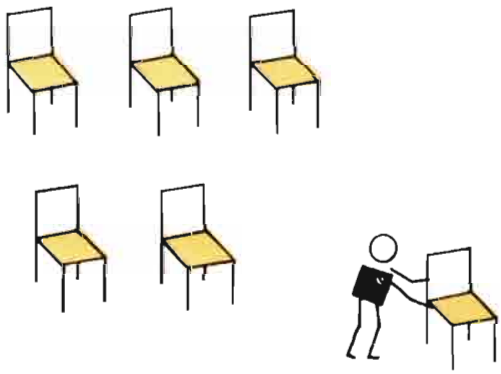

$7 - 3 = \square$

minus equals

$6 - 1 = \square$

menos son

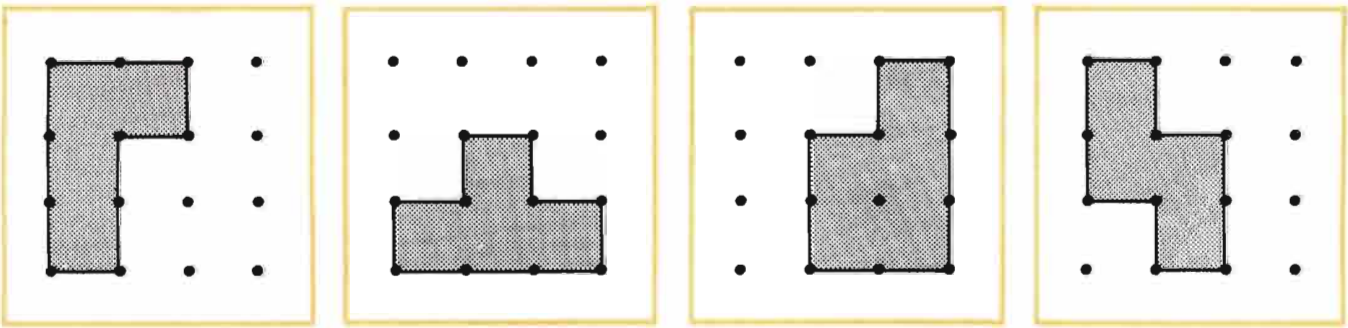

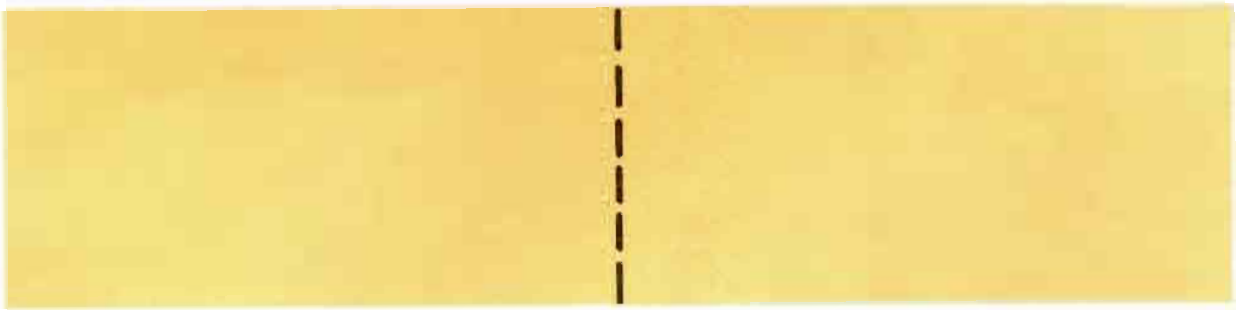

Which one is bigger than the others?

¿Cuál es más grande que los otros?

+	=	10	+	=	10
+	=	10	+	=	10

Please make up two examples of your own.

Favor de hacer dos ejemplos suyos.

+	=		+	=	

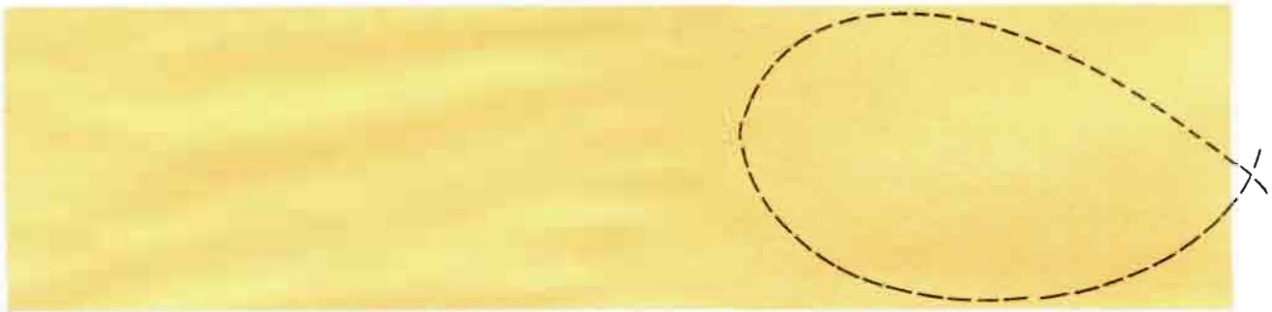

10	−	=	10	−	=
10	−	=	10	−	=

Please make up two examples of your own.

Favor de hacer dos ejemplos suyos.

	−	=		−	=

You may use counters to act out the examples.

Puede usar objetos para contar, como en los ejemplos.

3	3	5	5
+ 3	+ 4	+ 5	+ 6

Please make up examples of your own.

Favor de hacer ejemplos suyos.

+	+	+	+

9	9	9	9
− 1	− 3	− 5	− 7

Please make up examples of your own.

Favor de hacer ejemplos suyos.

−	−	−	−

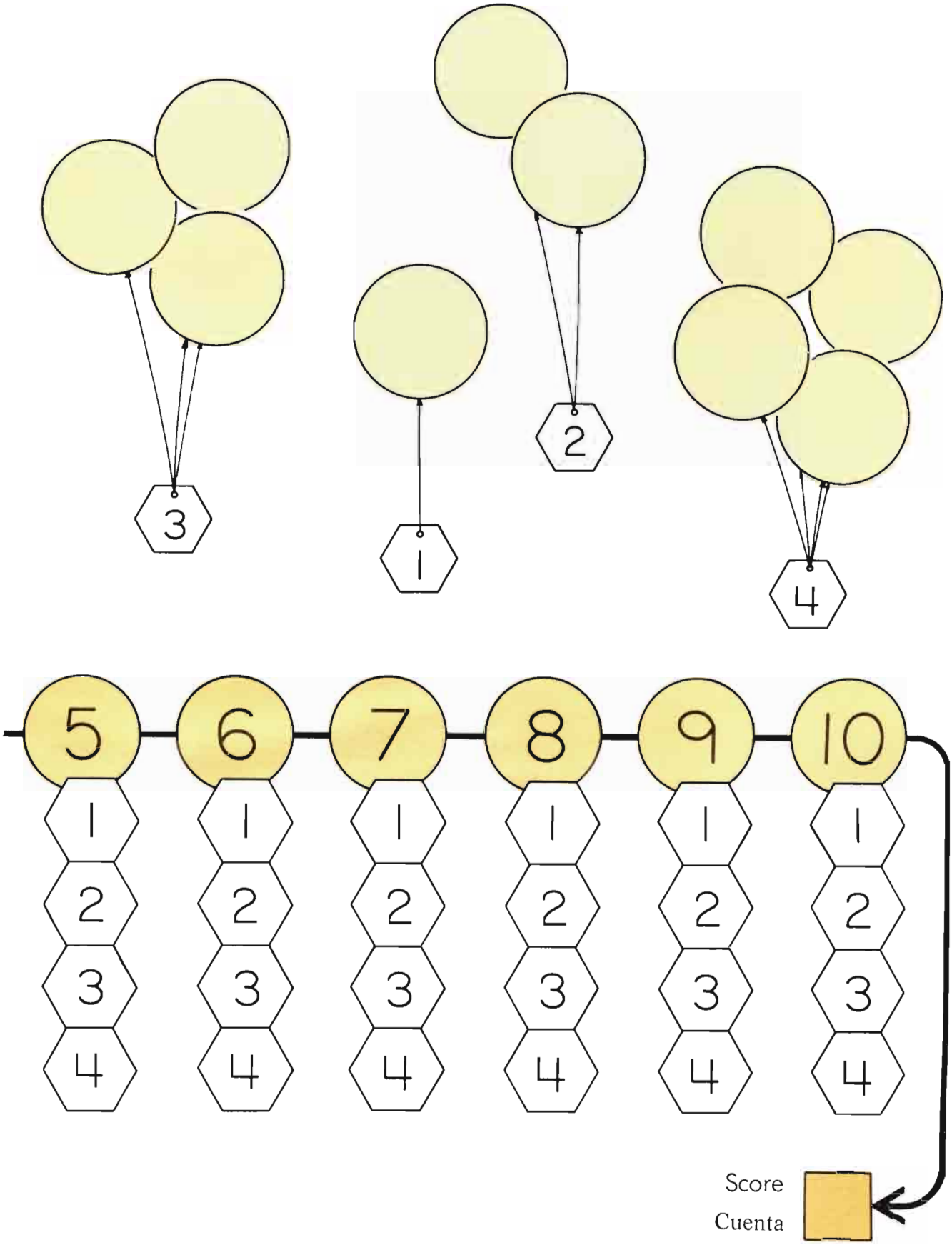
3
1
2
4
5
6
7
8
9
10
1
2
3
4

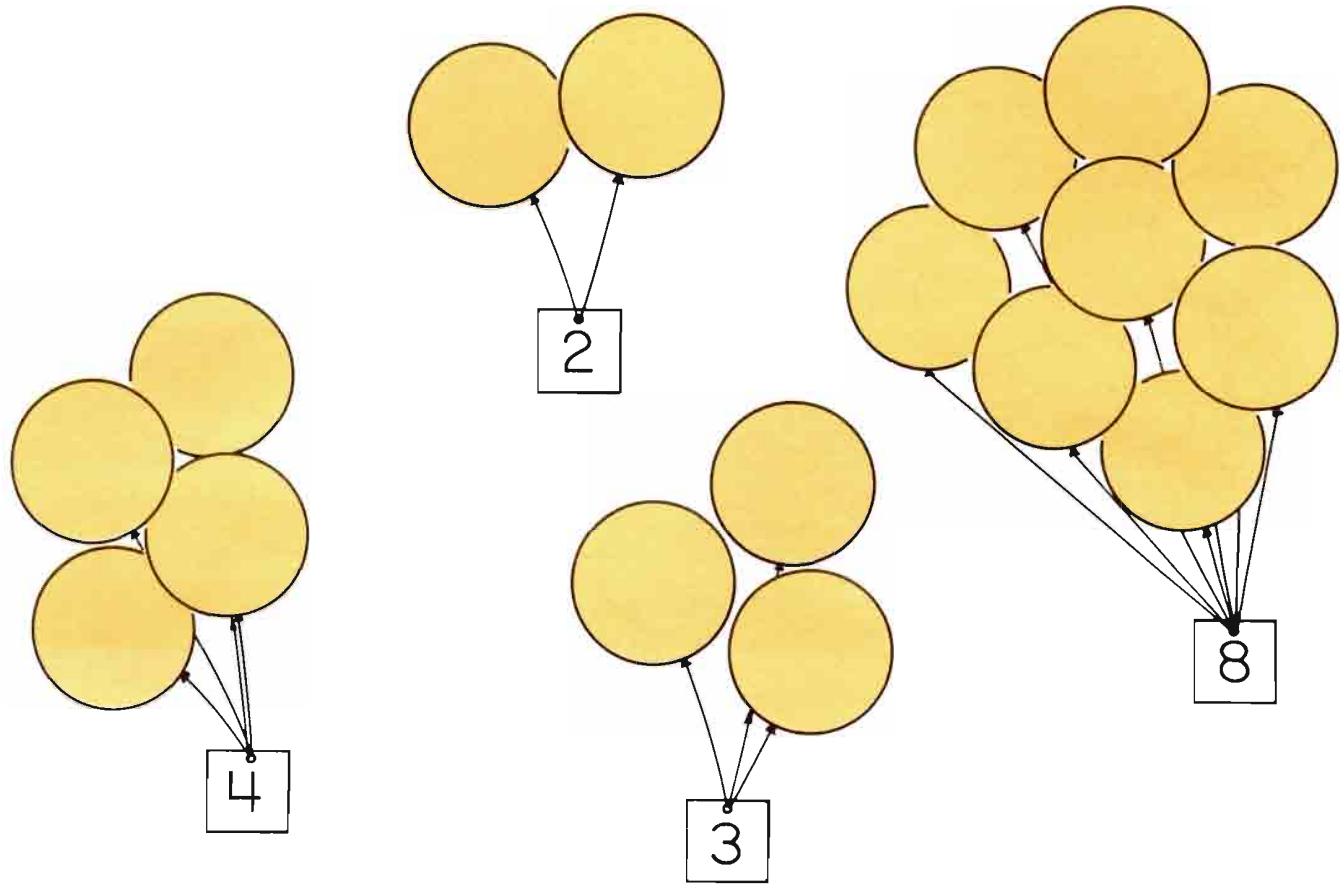

Score
Cuenta

10	
2	3
4	8

11	
2	3
4	8

12	
2	3
4	8

13	
2	3
4	8

14	
2	3
4	8

15	
2	3
4	8

16	
2	3
4	8

17	
2	3
4	8

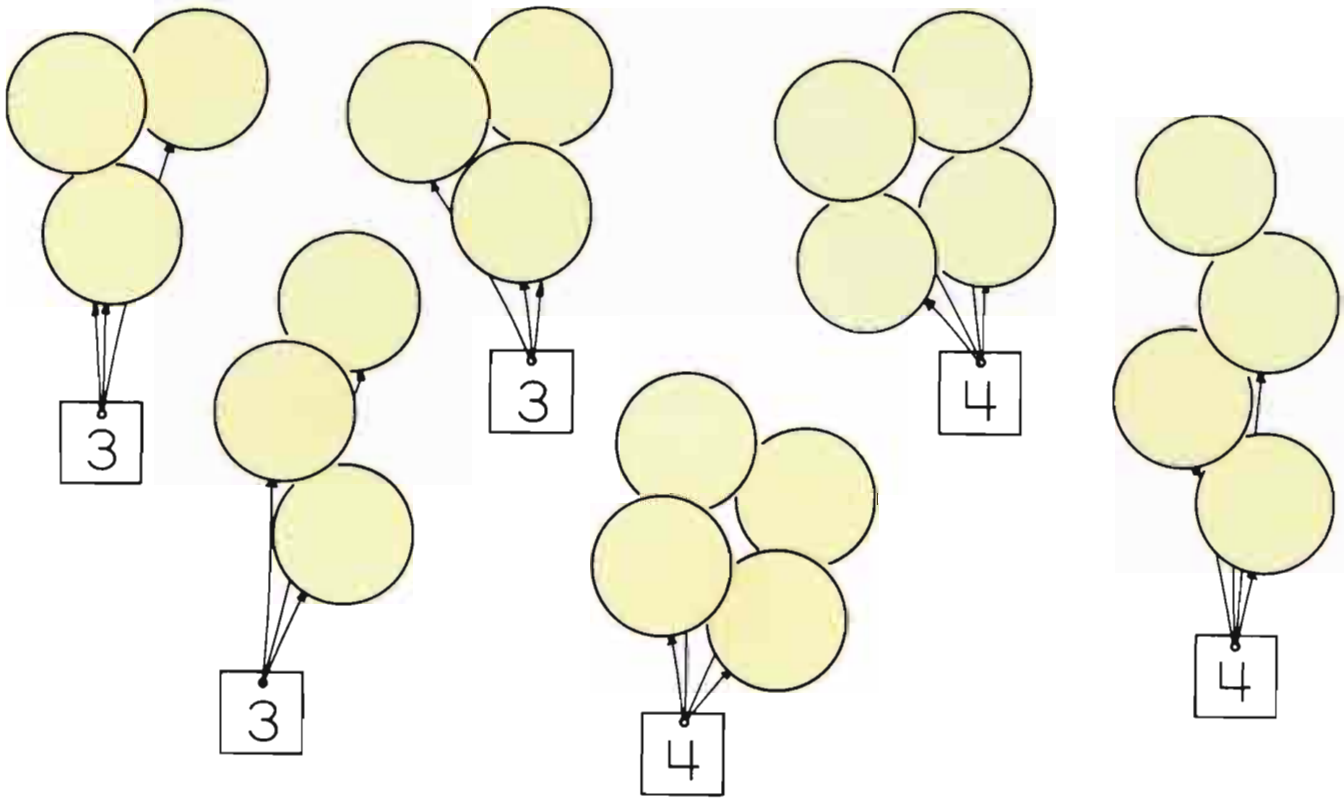

6	
3	4
3	4
3	4

7	
3	4
3	4
3	4

8	
3	4
3	4
3	4

9	
3	4
3	4
3	4

10	
3	4
3	4
3	4

11	
3	4
3	4
3	4

12	
3	4
3	4
3	4

13	
3	4
3	4
3	4

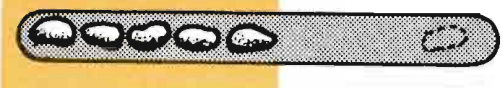

Please add the missing beans.

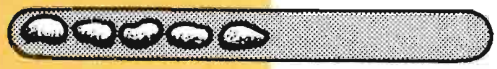

6
+7

Total ____

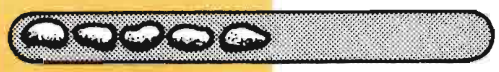

7
+9

____

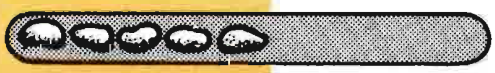

8
+5

____

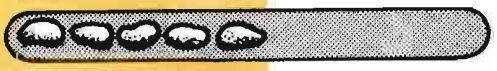

9
+9

____

9
+6

____

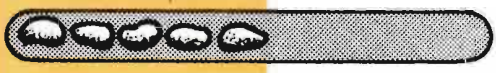

Favor de agregar los frijoles que faltan.

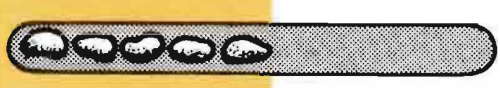

8
+8

Total ____

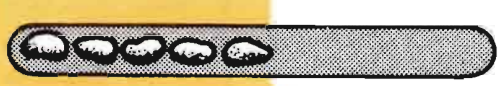

7
+7

____

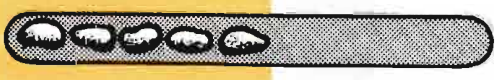

9
+8

____

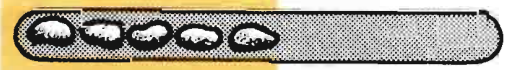

6
+8

____

8
+7

____

COLORES DE CABELLOS EN MI CLASE

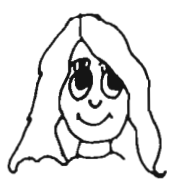

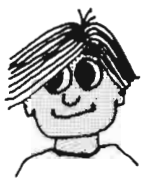

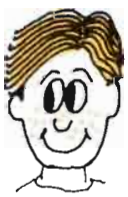

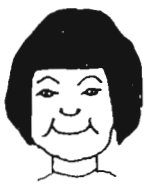

Hair colors in my class

	BLONDE rubio	BROWN moreno	RED rojo	BLACK negro
12				
11				
10				
9				
8				
7				
6				
5				
4				
3				
2				
1				

All together and "IN and OUT."

Todos juntos y "DENTRO y AFUERA"

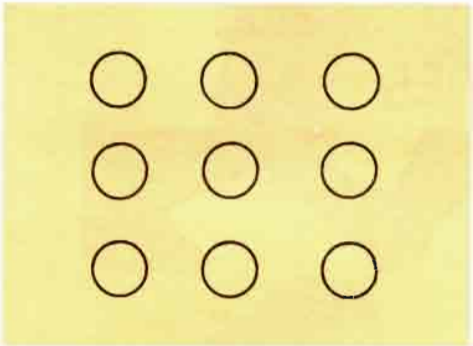

All

In

Out

1

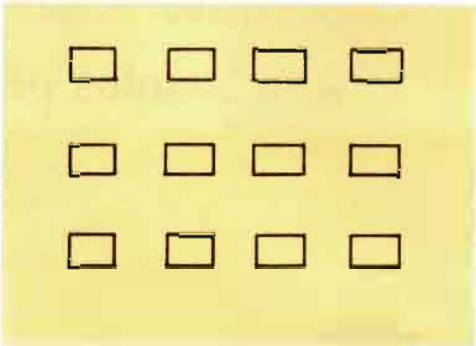

All

2

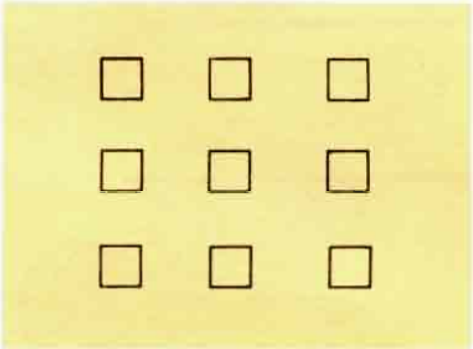

Todos

Dentro

Afuera

3

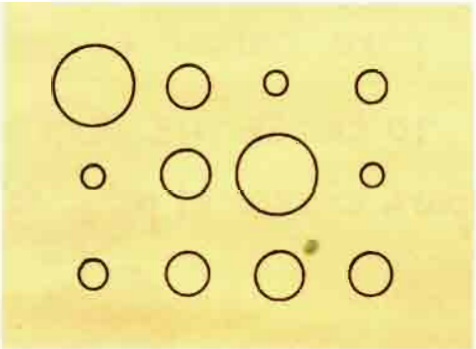

Todos

10

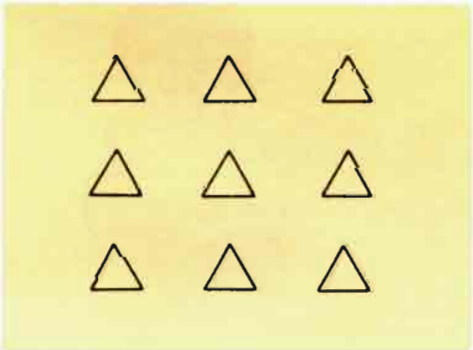

2

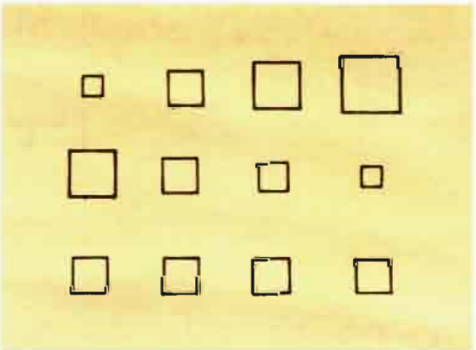

4

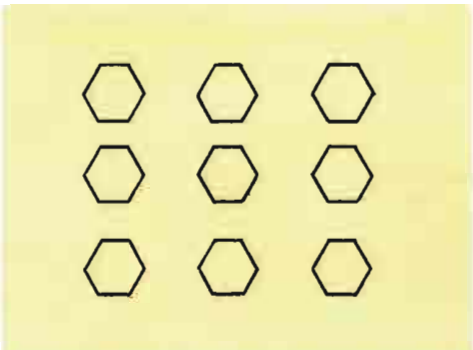

4

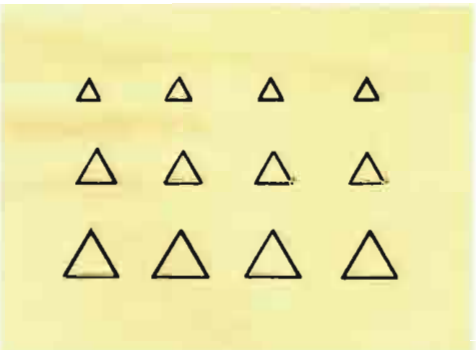

8

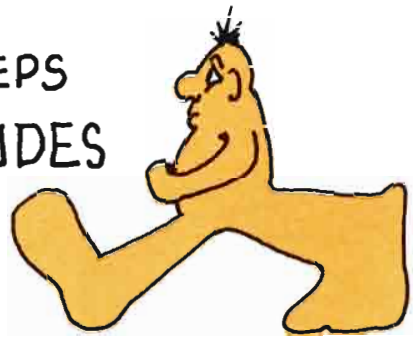

HOW MANY BIG STEPS
¿Cuántos pasos GRANDES

TO CROSS THE ROOM ?
para cruzar el salón? _____

TO CROSS THE PLAYGROUND ?
para cruzar el patio de recreo? _____

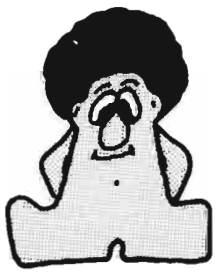

HOW MANY small STEPS
¿Cuántos pasos pequeños

TO CROSS THE ROOM ?
para cruzar el cuarto ? _____

TO CROSS THE PLAYGROUND ?
para cruzar el patio de recreo ? _____

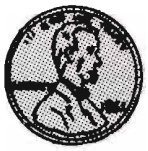

¢

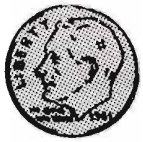

¢

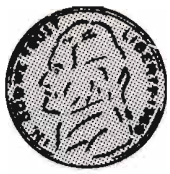

¢

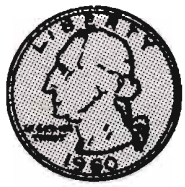

¢

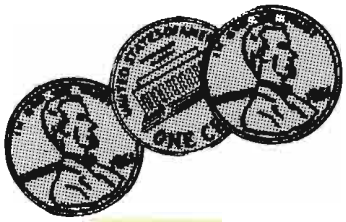

¢

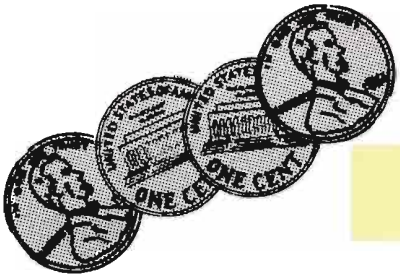

¢

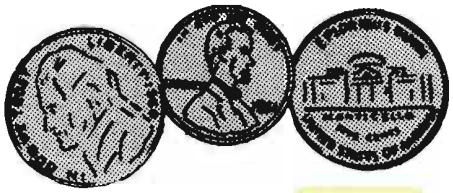

¢

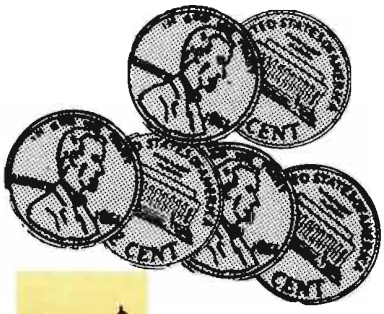

¢

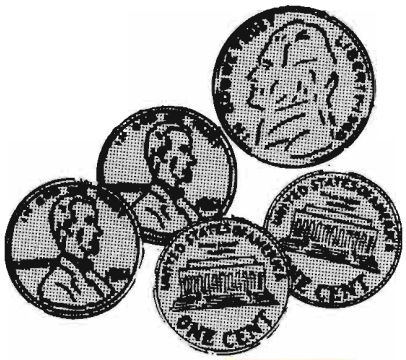

¢

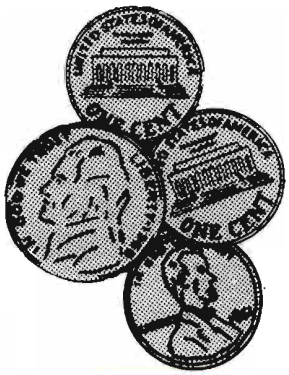

¢

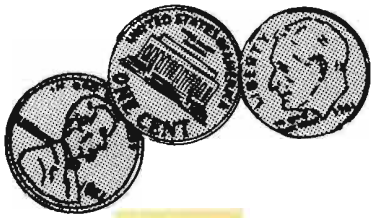

¢

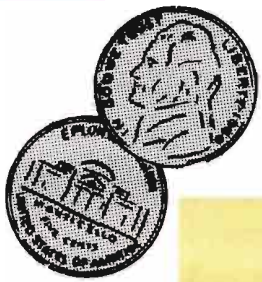

¢

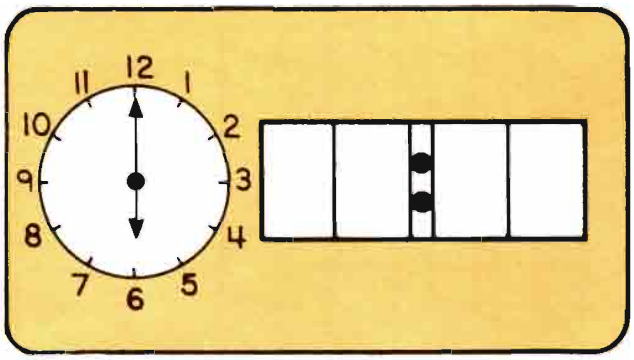
12
1
2
3
4
5
6
7
8
9
10
11

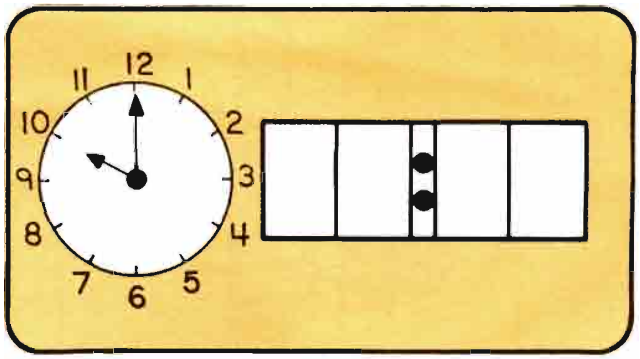
12
1
2
3
4
5
6
7
8
9
10
11

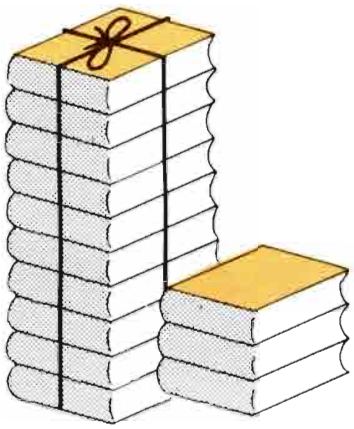

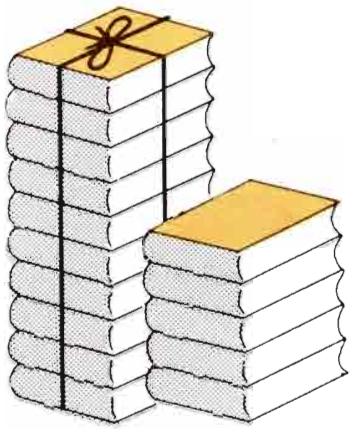

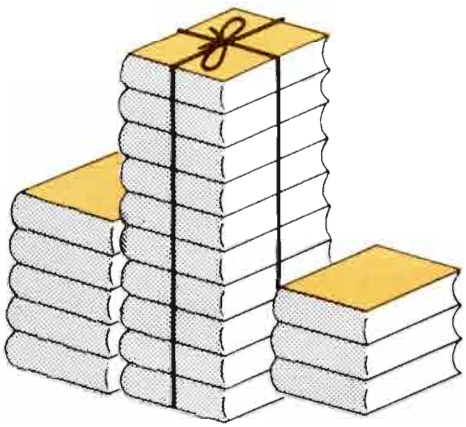

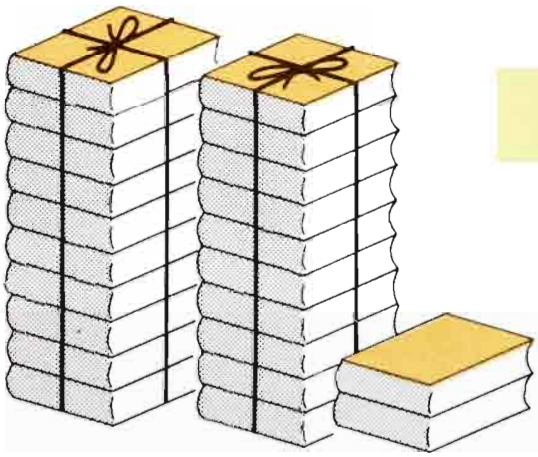

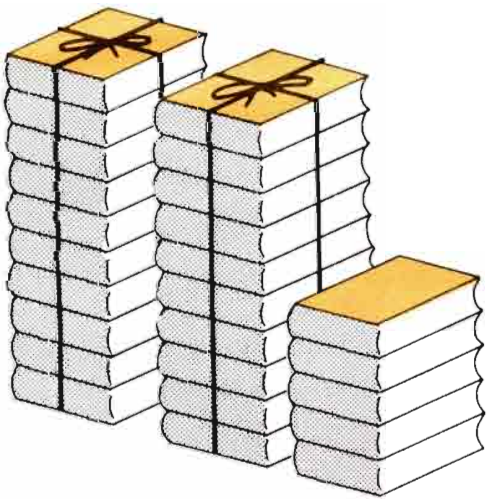

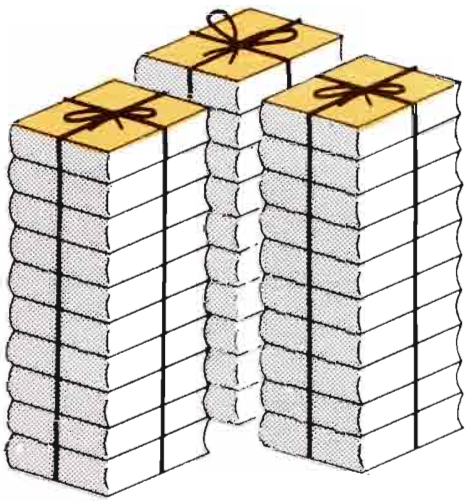

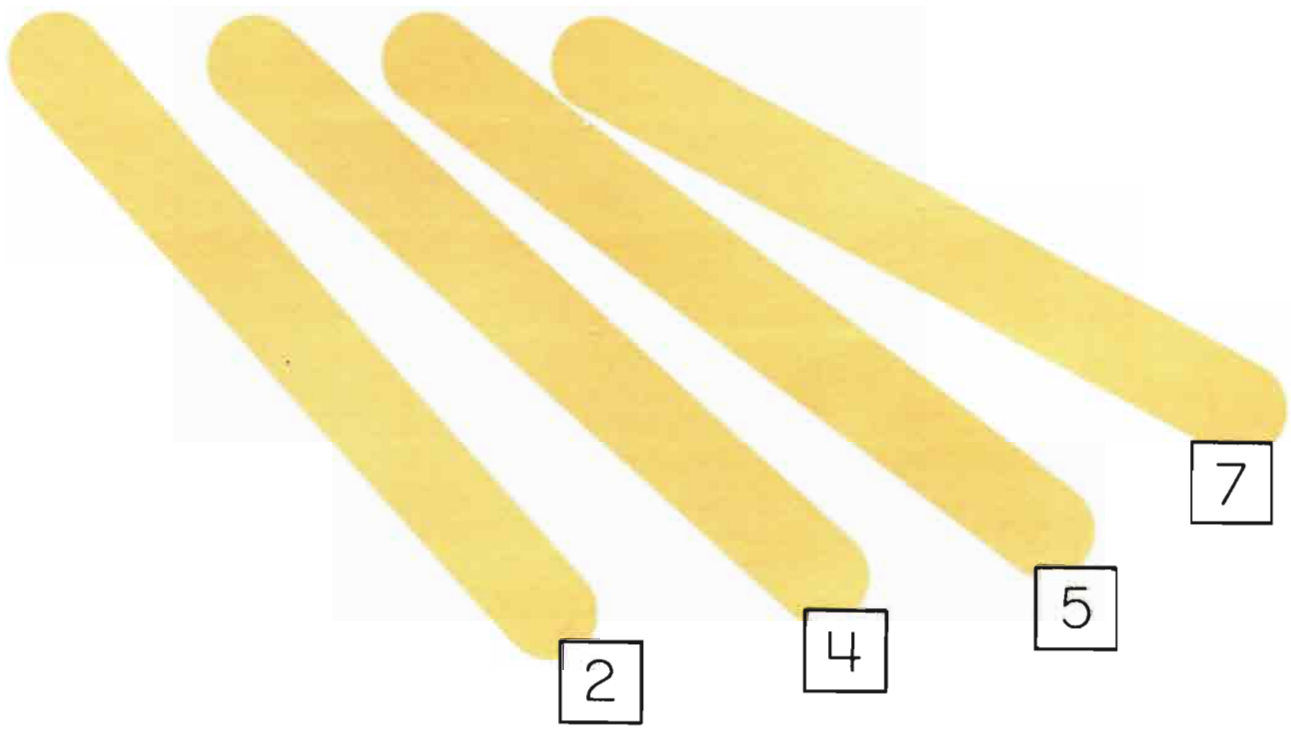

How many books?

¿Cuántos libros hay?

4	
2	4
5	7

5	
2	4
5	7

6	
2	4
5	7

7	
2	4
5	7

8	
2	4
5	7

9	
2	4
5	7

10	
2	4
5	7

11	
2	4
5	7

12	
2	4
5	7

13	
2	4
5	7

14	
2	4
5	7

15	
2	4
5	7

16	
2	4
5	7

17	
2	4
5	7

18	
2	4
5	7

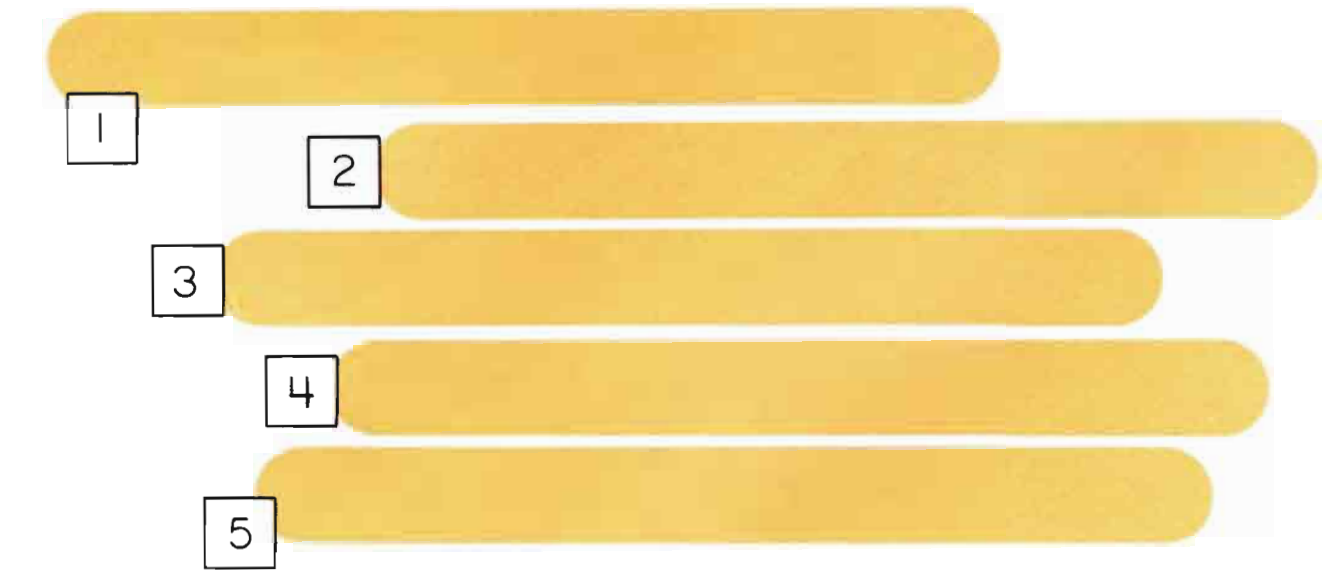

3

1	1	1
2	2	2
3	3	3
4	4	4
5	5	5

4

1	1	1
2	2	2
3	3	3
4	4	4
5	5	5

5

1	1	1
2	2	2
3	3	3
4	4	4
5	5	5

6

1	1	1
2	2	2
3	3	3
4	4	4
5	5	5

7

1	1	1
2	2	2
3	3	3
4	4	4
5	5	5

8

1	1	1
2	2	2
3	3	3
4	4	4
5	5	5

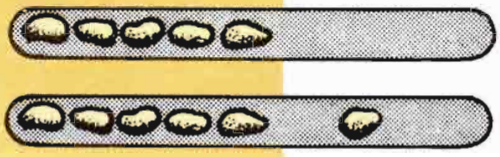

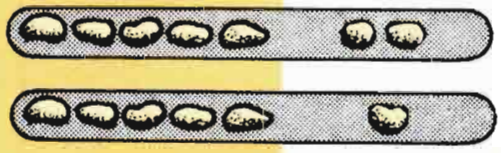

$$\begin{array}{r} 5 \\ +\ 6 \\ \hline \\ \hline \end{array} \qquad \begin{array}{r} 6 \\ +\ 6 \\ \hline \\ \hline \end{array} \qquad \begin{array}{r} 6 \\ +\ 5 \\ \hline \\ \hline \end{array} \qquad \begin{array}{r} 7 \\ +\ 5 \\ \hline \\ \hline \end{array}$$

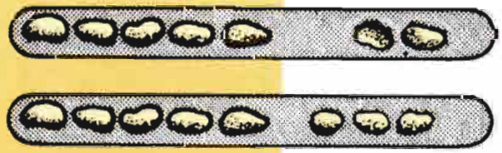

$$\begin{array}{r} \\ \\ \hline \\ \hline \end{array} \qquad \begin{array}{r} 7 \\ +\ 7 \\ \hline \\ \hline \end{array} \qquad \begin{array}{r} 8 \\ +\ 7 \\ \hline \\ \hline \end{array} \qquad \begin{array}{r} 8 \\ +\ 8 \\ \hline \\ \hline \end{array}$$

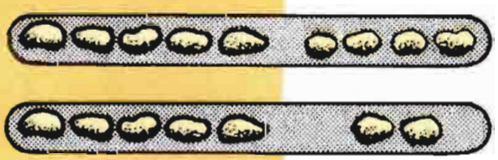

$$\begin{array}{r} \\ + \\ \hline \\ \hline \end{array} \qquad \begin{array}{r} 6 \\ +\ 8 \\ \hline \\ \hline \end{array} \qquad \begin{array}{r} 6 \\ +\ 7 \\ \hline \\ \hline \end{array} \qquad \begin{array}{r} 7 \\ +\ 7 \\ \hline \\ \hline \end{array}$$

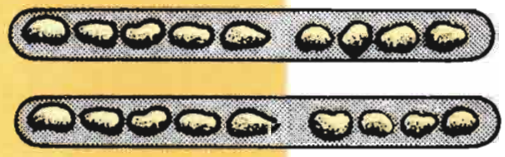

$$\begin{array}{r} \\ + \\ \hline \\ \hline \end{array} \qquad \begin{array}{r} 9 \\ +\ 8 \\ \hline \\ \hline \end{array} \qquad \begin{array}{r} 9 \\ +\ 9 \\ \hline \\ \hline \end{array} \qquad \begin{array}{r} 8 \\ +\ 9 \\ \hline \\ \hline \end{array}$$

$$\begin{array}{r} \\ + \\ \hline \\ \hline \end{array} \qquad \begin{array}{r} 9 \\ +\ 8 \\ \hline \\ \hline \end{array} \qquad \begin{array}{r} 8 \\ +\ 8 \\ \hline \\ \hline \end{array} \qquad \begin{array}{r} 7 \\ +\ 8 \\ \hline \\ \hline \end{array}$$

MIDA SU MANO
Measure your hand

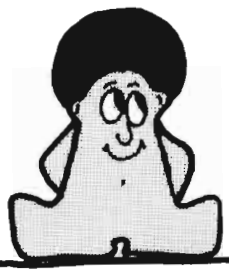

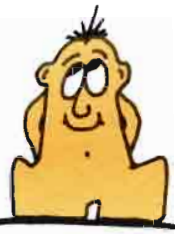

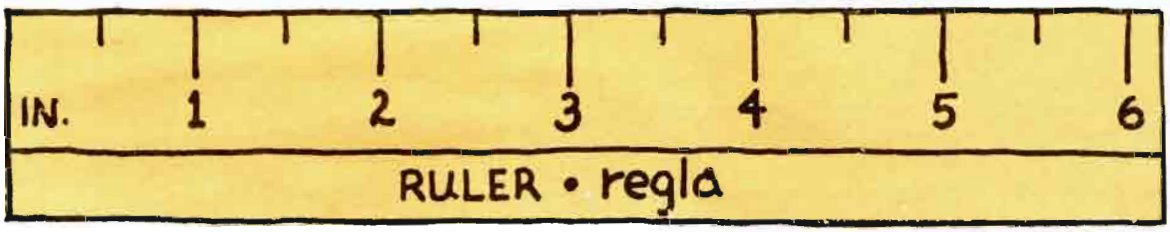

TRACE SU MANO AQUI Trace your hand here

¿ PUEDE USTED TRAZAR SU PIE ?
Can you trace your foot ?

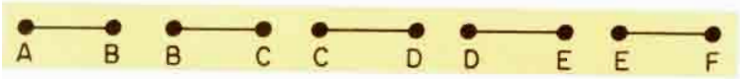

In each circle, please draw these lines:

En cada círculo, favor de hacer estas lineas:

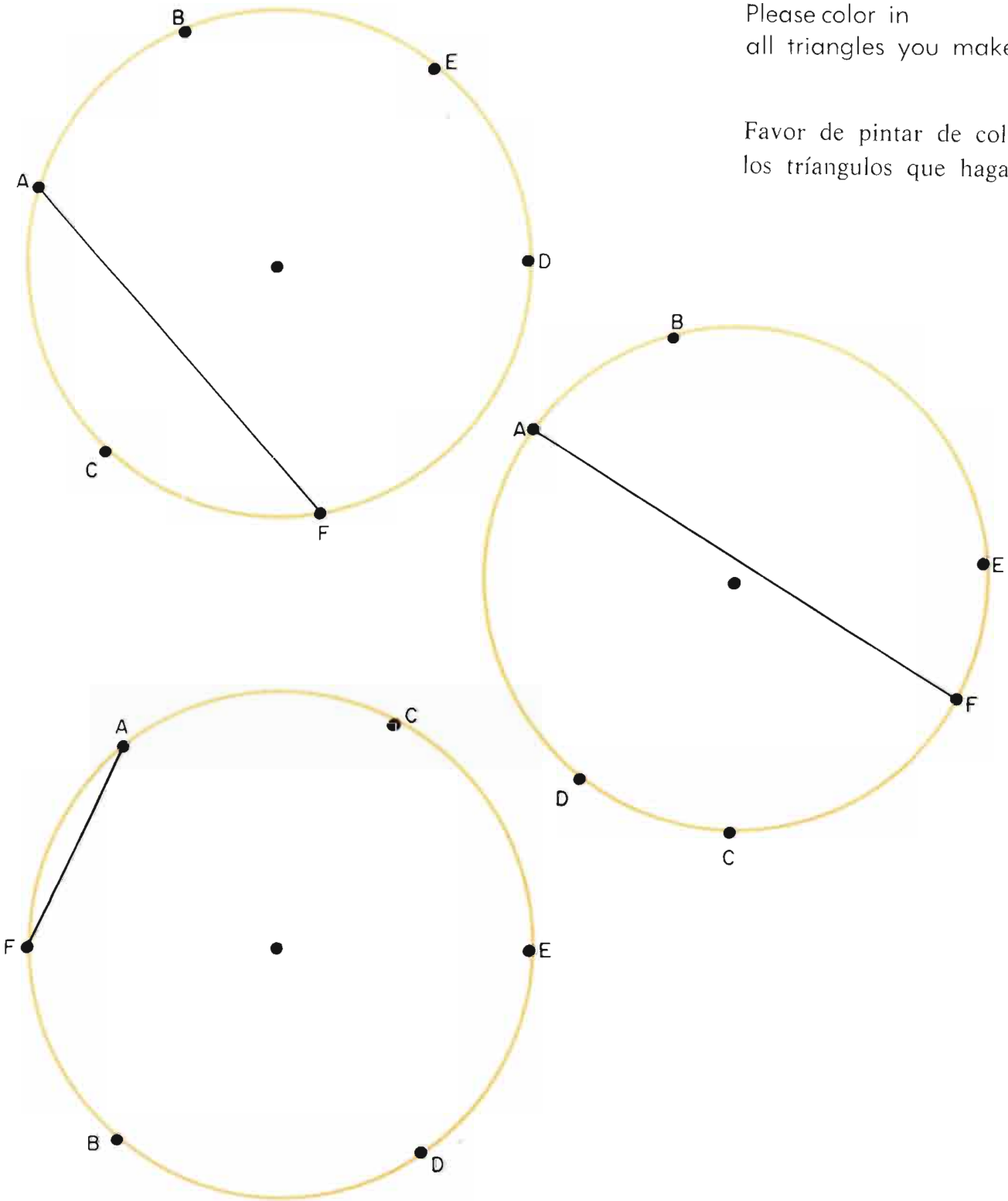

Please color in
all triangles you make.

Favor de pintar de color
los tríangulos que haga.

COLORS COLORES

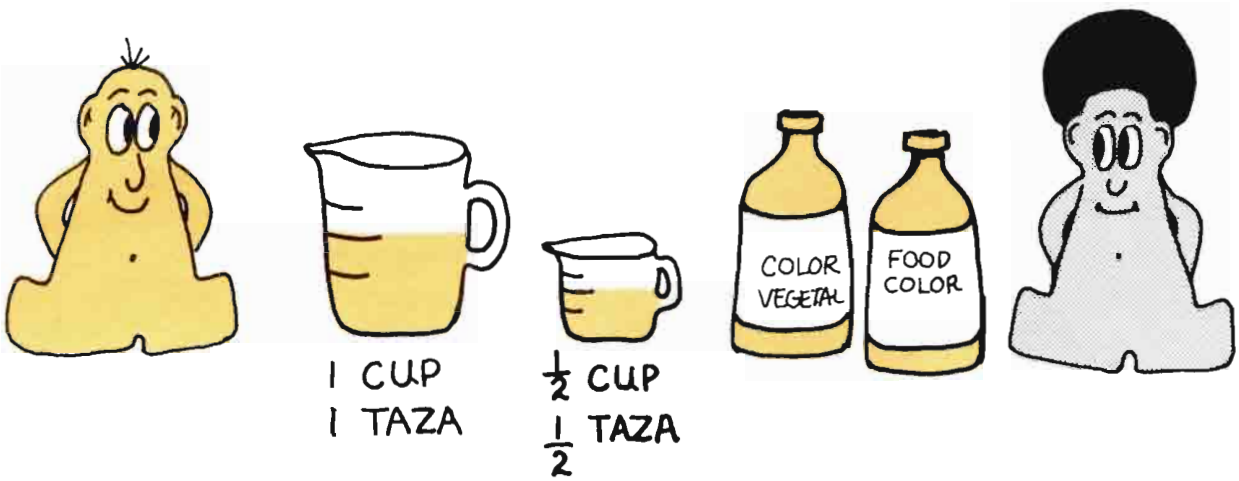

MEASURE 1 CUP OF WATER.
ADD 2 DROPS OF BLUE FOOD COLOR.
MEASURE ½ CUP OF WATER.
ADD 2 DROPS OF RED.
ADD THE 2 COLORS.
NOW WHAT COLOR DO YOU HAVE ?

Mida 1 taza de agua.
Añada 2 gotas de color vegetal azul.
Mida ½ taza de agua.
Añada 2 gotas de rojo.
Añada los 2 colores.
¿ Ahora qué color tiene usted ?

TRY RED AND YELLOW — AND OTHERS!
¡Pruebe rojo y amarillo — y otros!

In the diagram below, please color these boxes.

En el diagrama de abajo, favor de pintar de color estos cuadros.

2 4 6 8 10 12 14 16 18 20 22 24 26 28 30

1	2	3	4	5	6	7	8	9	10
11	12	13	14	15	16	17	18	19	20
21	22	23	24	25	26	27	28	29	30

Please fill in the missing numbers. Then color these boxes:

Favor de llenar los números que faltan. Después pinte de color estos cuadros.

1 3 5 7 9 11 13 15 17

1	2			
	7		9	
11	12	13	14	

	2		4		6
	8				12
	14		16		18

Please fill in the missing numbers. Then color these boxes:

Favor de llenar los números que faltan. Después pinte de color estos cuadros.

5 10 15 20 25 30

1	2	3	4			7	8	9	
11					16		18	19	
21	22	23	24		26	27		29	

ABOVE..... BELOW..... and BETWEEN
Arriba..... Abajo..... y... En medio

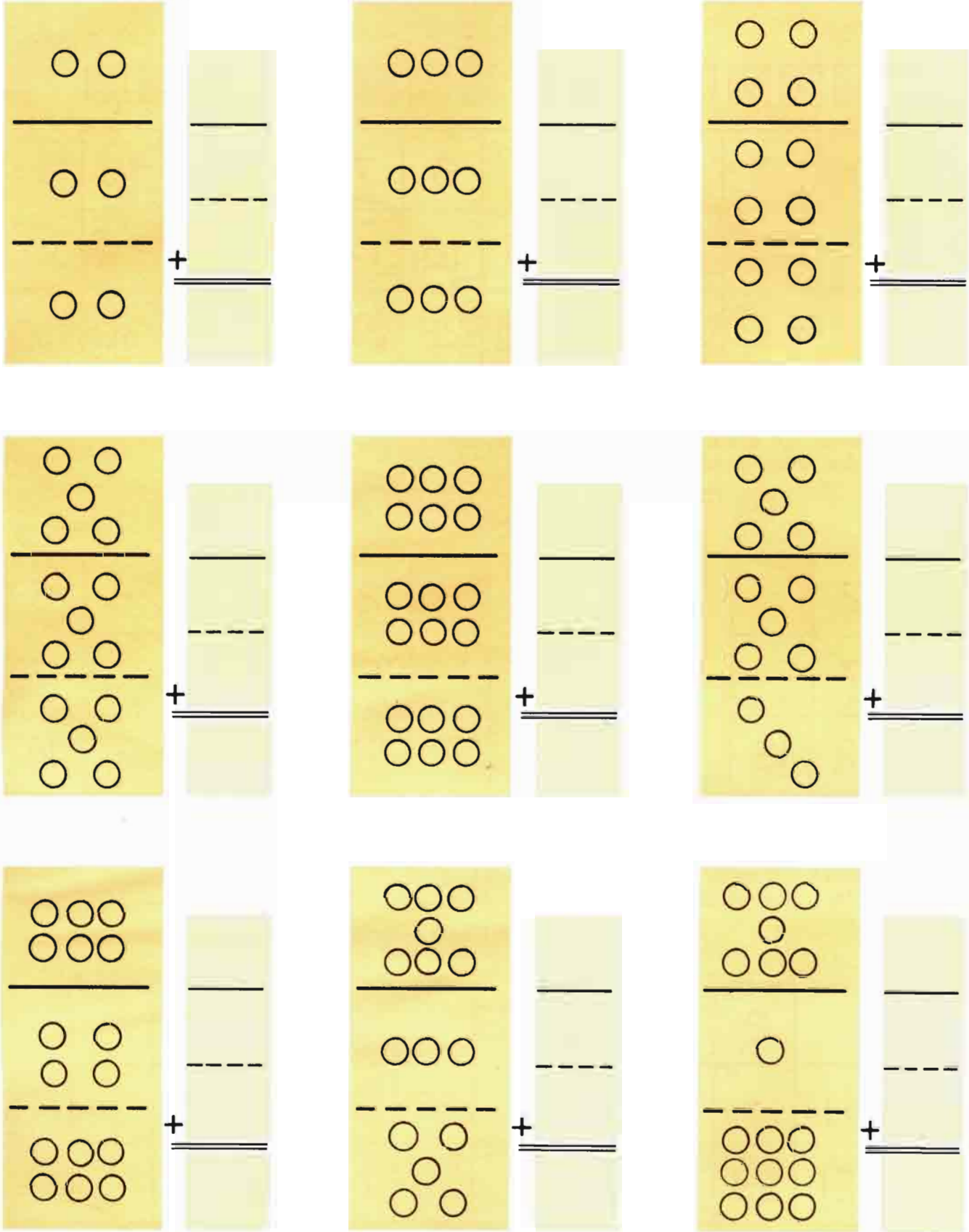

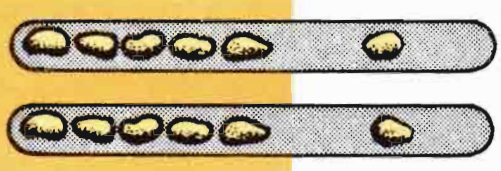

7	8	9
+ 7	+ 8	+ 9
____	____	____

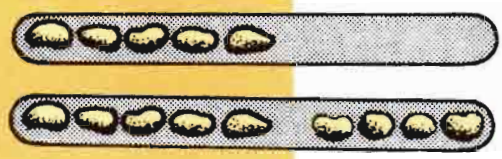

6	7	9
+ 9	+ 9	+ 7
____	____	____

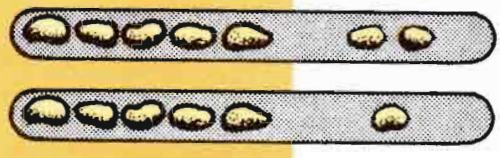

8	9	10
+ 5	+ 4	+ 3
____	____	____

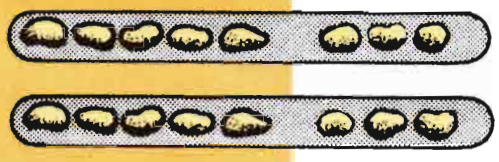

9	10	11
+ 7	+ 6	+ 5
____	____	____

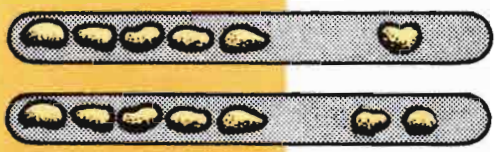

7	8	9
+ 8	+ 7	+ 8
____	____	____

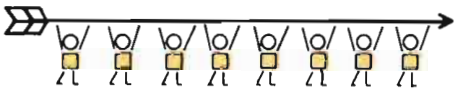

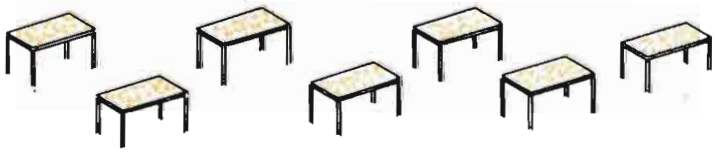

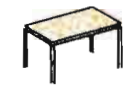

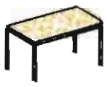

people gente	1	2	3	4	5	6	7	8
arms brazos	2		6					

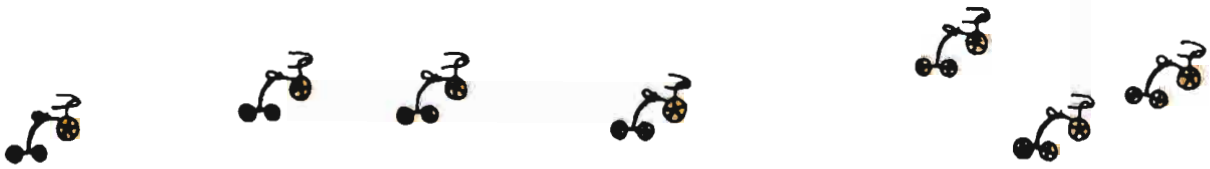

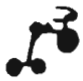

tables mesas	1	2	3	4	5	6	7	8	9
legs patas									

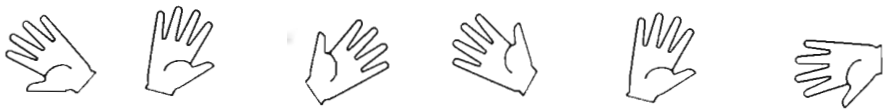

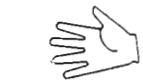

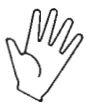

tricycles triciclos	1	2	3	4	5	6	7	8
wheels ruedas								

hands manos	1	2	3	4	5	6	7	8
fingers dedos	5							

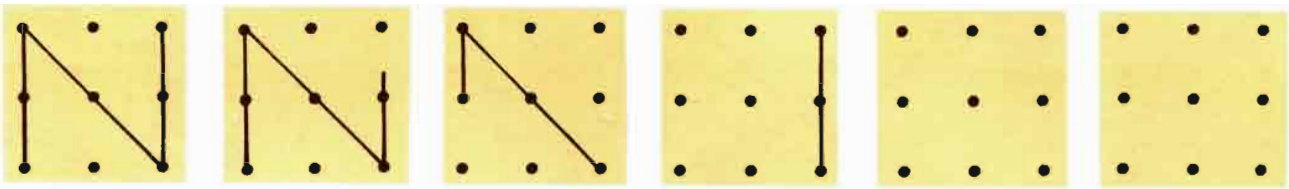

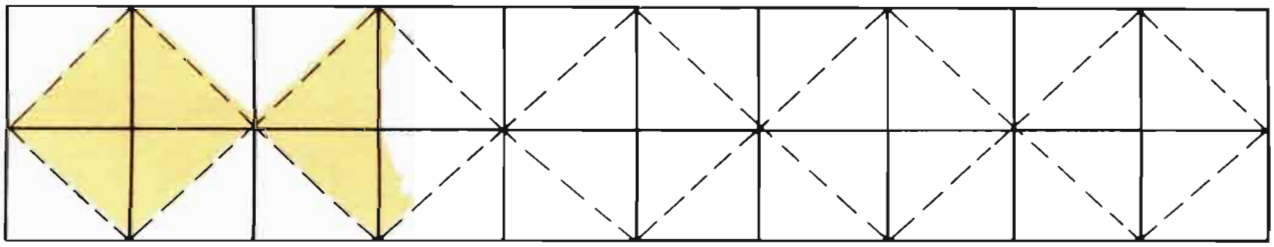

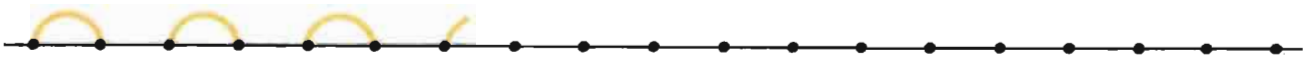

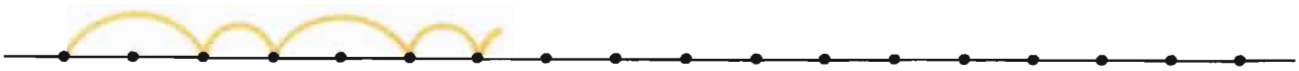

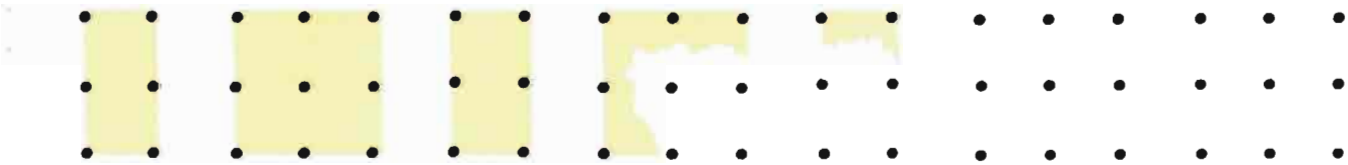

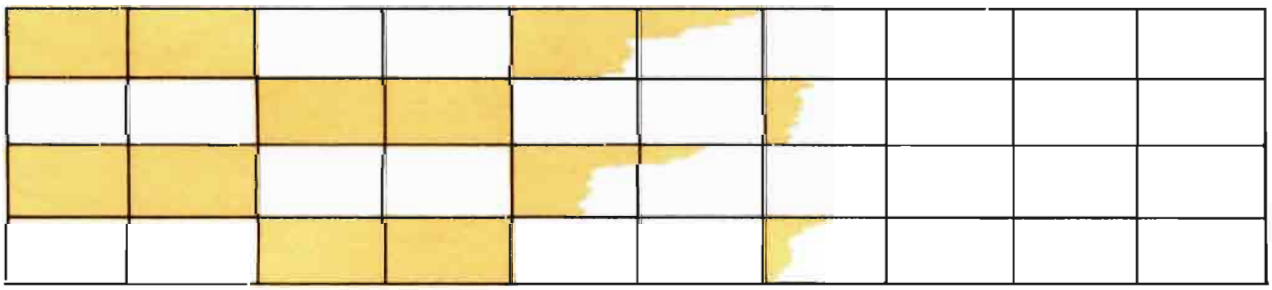

Please follow the patterns.

Favor de seguir las muestras.

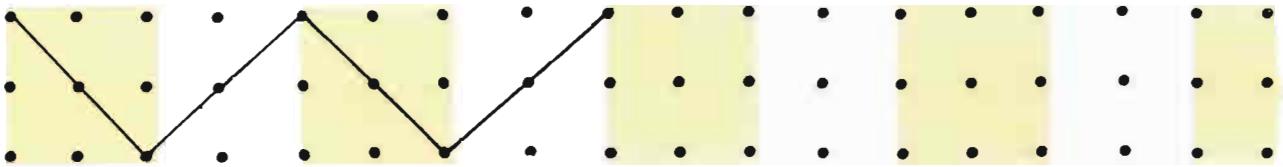

Please follow the patterns.

Favor de seguir las muestras.

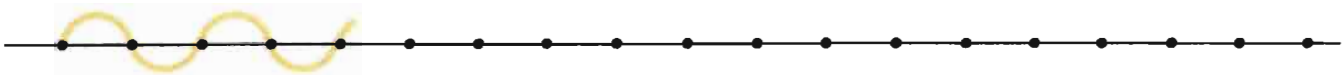

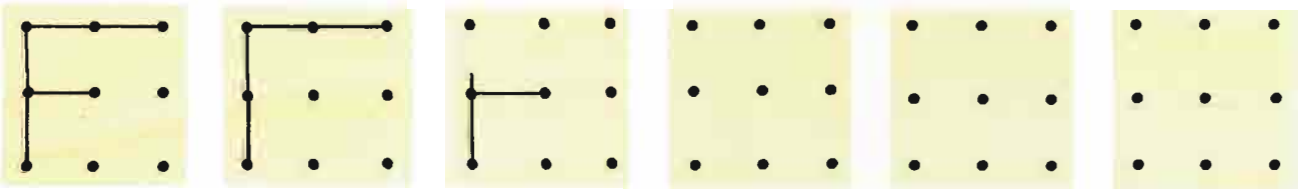

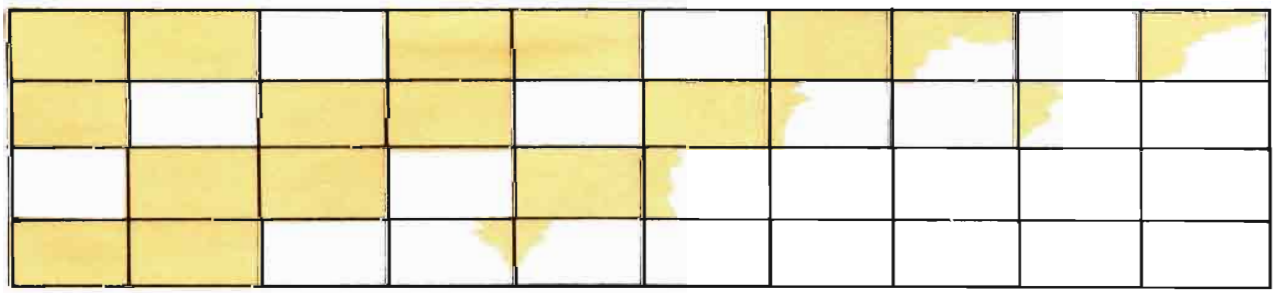

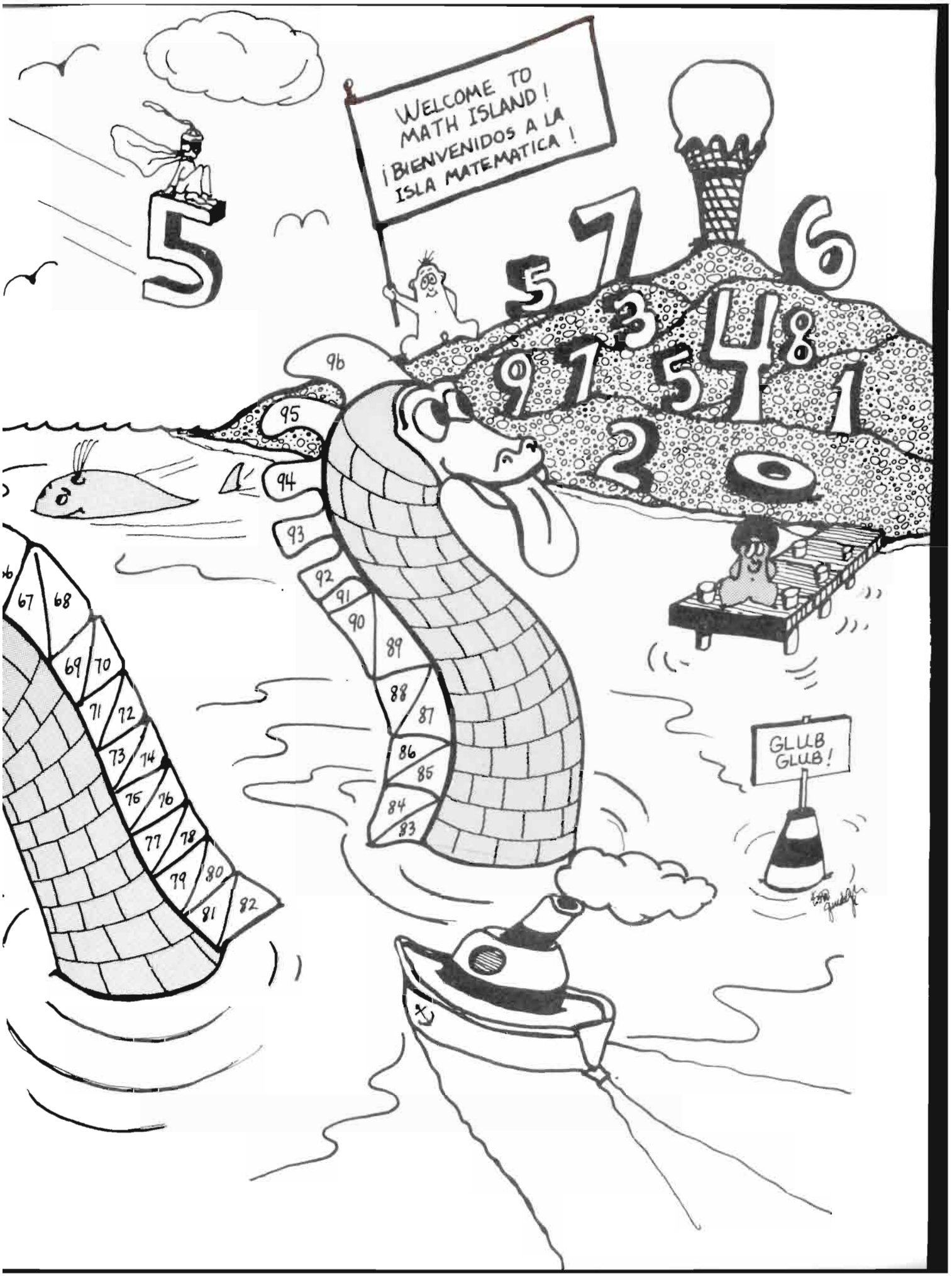

1	2	3	4	5	6	7	8	9	10
11	12	13	14	15	16	17	18	19	20

WELCOME TO
MATH ISLAND!
¡BIENVENIDOS A LA
ISLA MATEMATICA!
GLUB
GLUB!

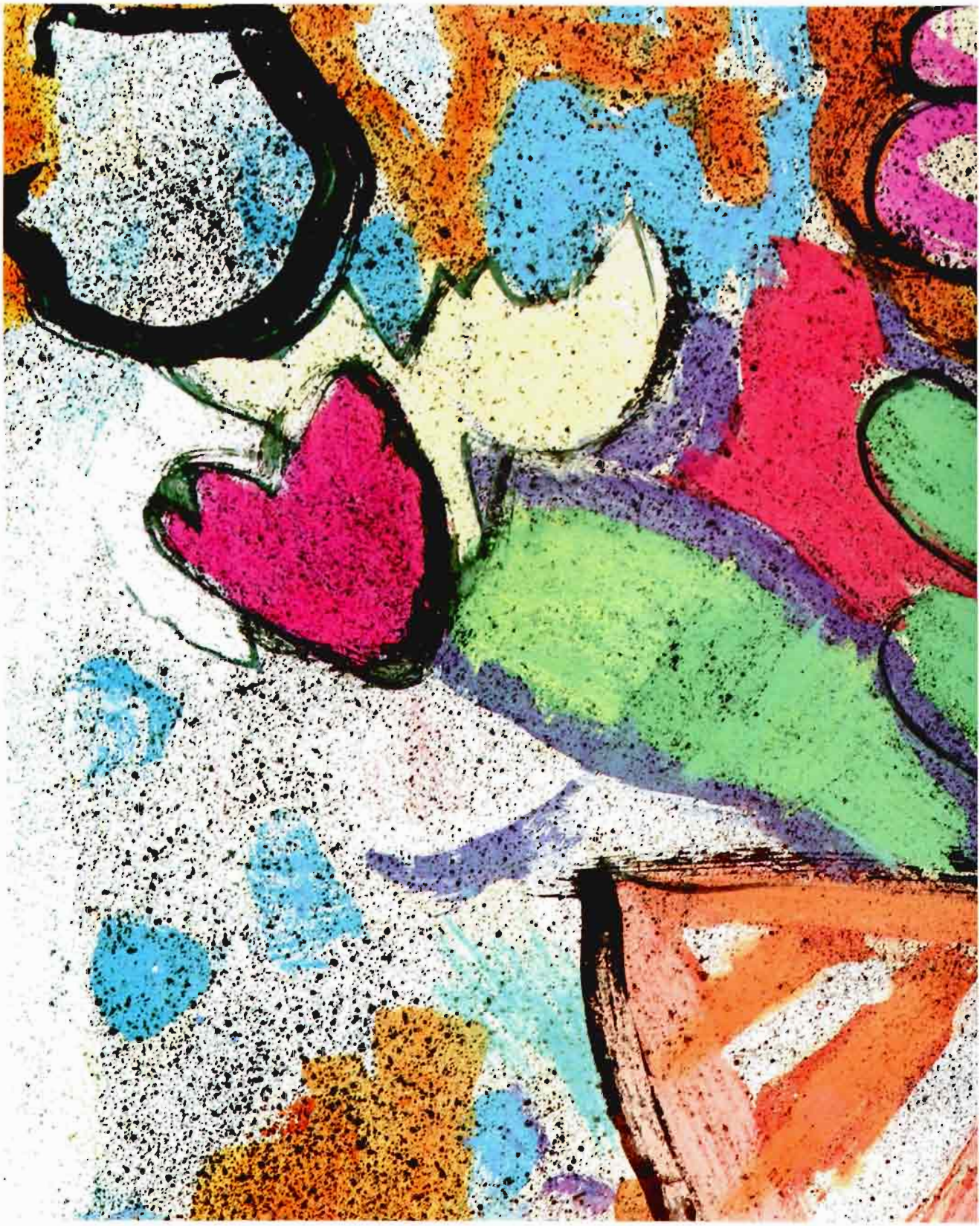

this
book
belongs
to _____